Place d'Aiguiles sur Une Horloge Analogique (J)

Nom: _____ Date: _____

Placer les aiguilles de l'horloge pour qu'elles montrent le temps indiqué.

1.
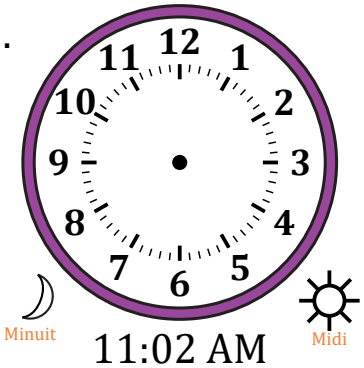

11:02 AM

2.
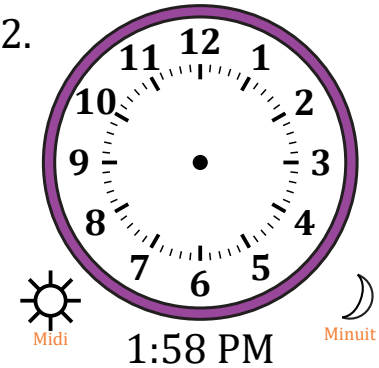

1:58 PM

3.
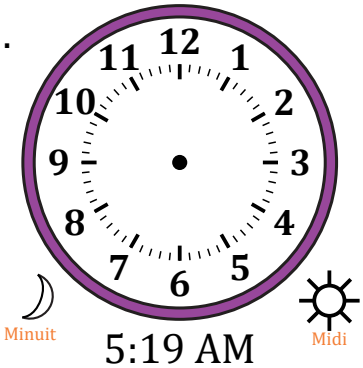

5:19 AM

4.
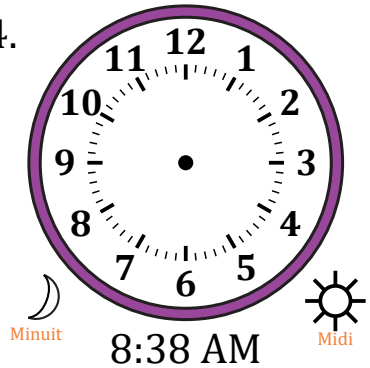

8:38 AM

5.
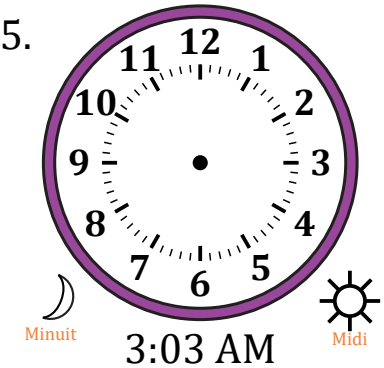

3:03 AM

6.
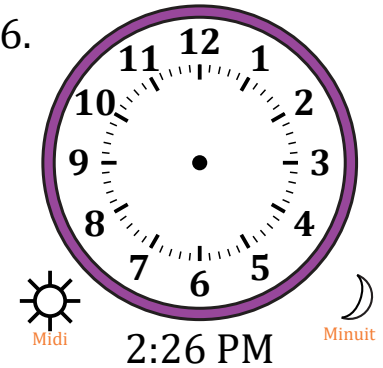

2:26 PM

7.
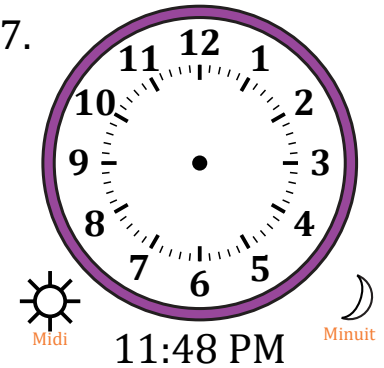

11:48 PM

8.
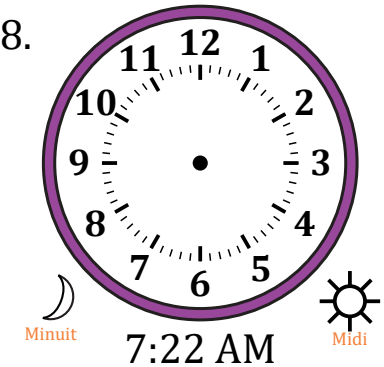

7:22 AM

9.
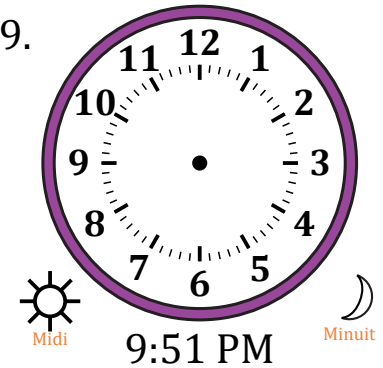

9:51 PM

10.
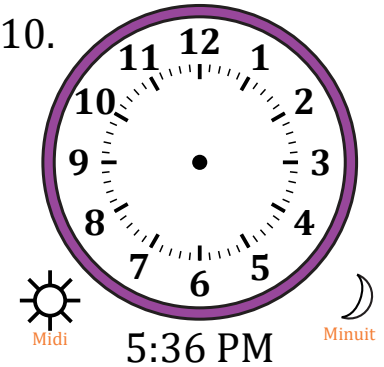

5:36 PM

11.
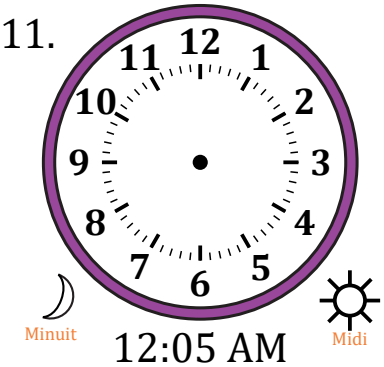

12:05 AM

12.
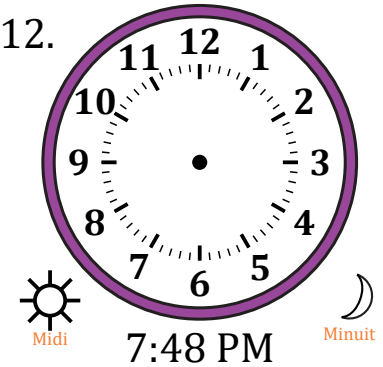

7:48 PM

Place d'Aiguiles sur Une Horloge Analogique (J) Solutions

Nom: _____ Date: _____

Placer les aiguilles de l'horloge pour qu'elles montrent le temps indiqué.

1. 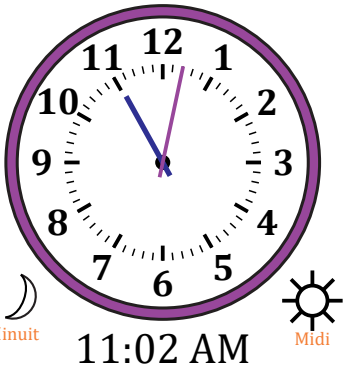

11:02 AM

2. 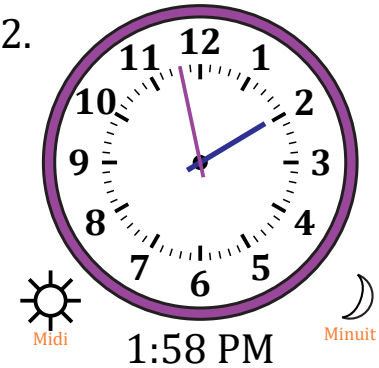

1:58 PM

3. 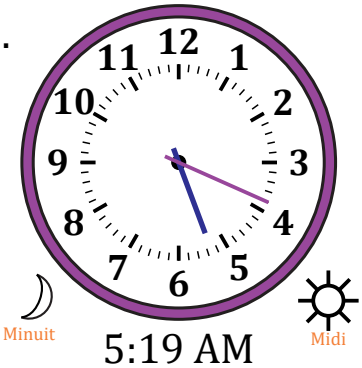

5:19 AM

4. 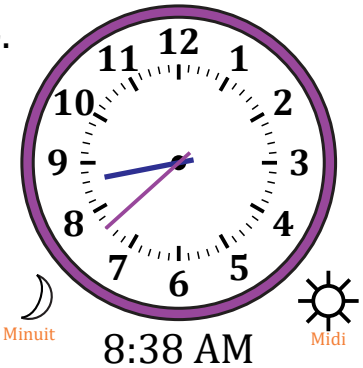

8:38 AM

5. 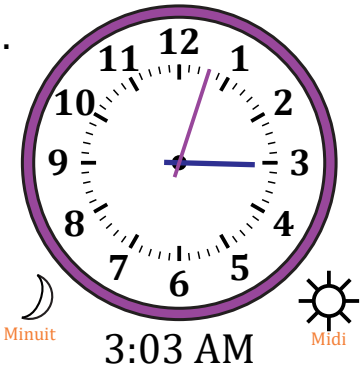

3:03 AM

6. 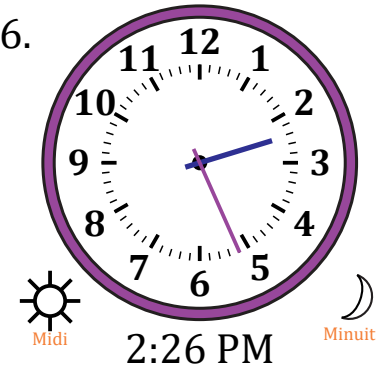

2:26 PM

7. 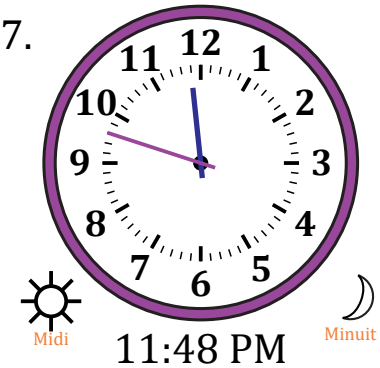

11:48 PM

8. 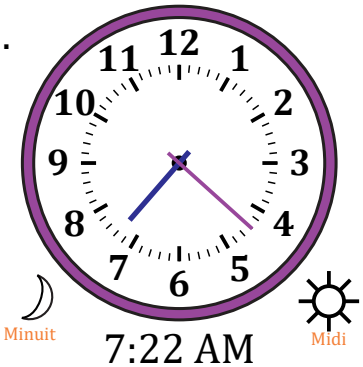

7:22 AM

9. 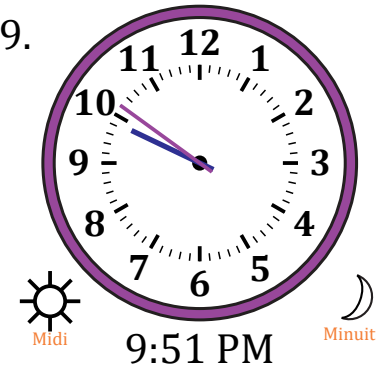

9:51 PM

10. 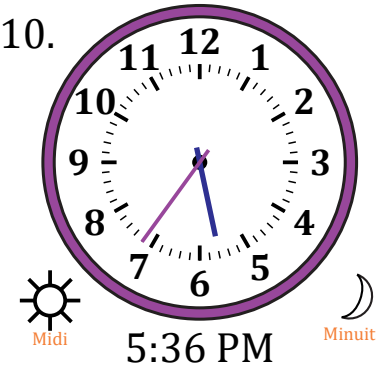

5:36 PM

11. 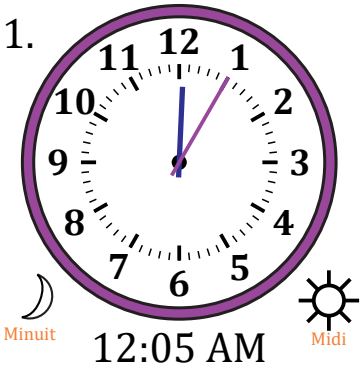

12:05 AM

12. 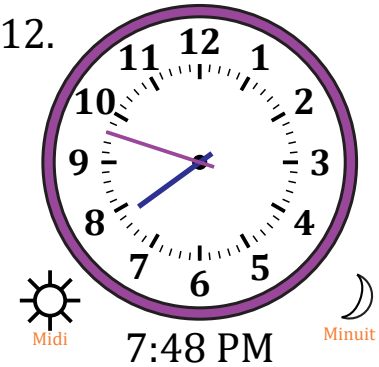

7:48 PM