Place d'Aiguiles sur Une Horloge Analogique (I)

Nom: _____ Date: _____

Placer les aiguilles de l'horloge pour qu'elles montrent le temps indiqué.

1. 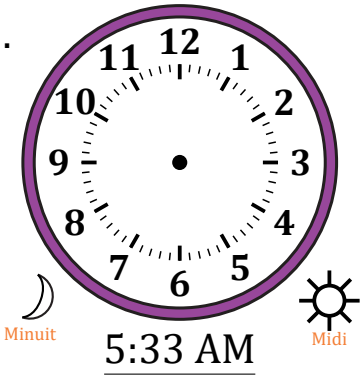

5:33 AM

2. 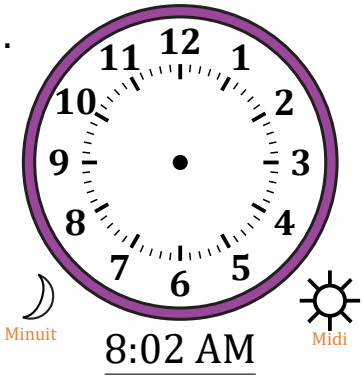

8:02 AM

3. 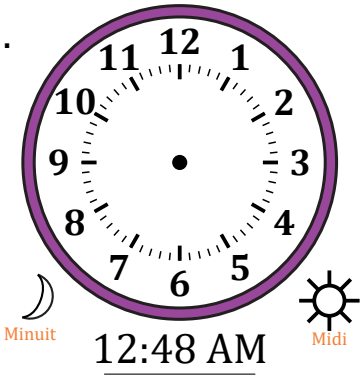

12:48 AM

4. 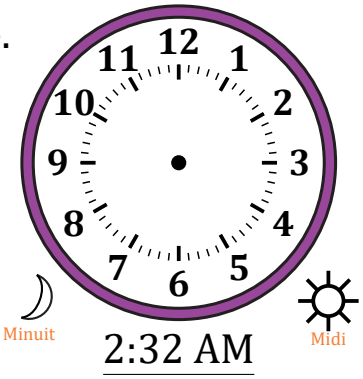

2:32 AM

5. 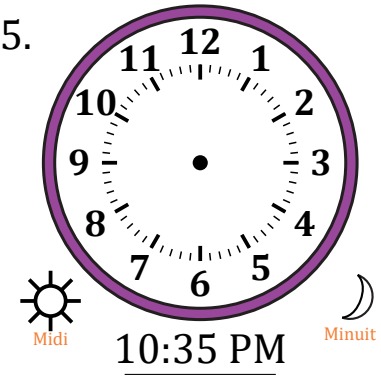

10:35 PM

6. 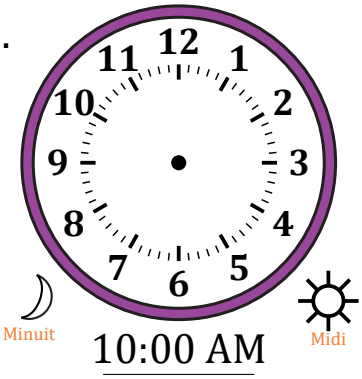

10:00 AM

7. 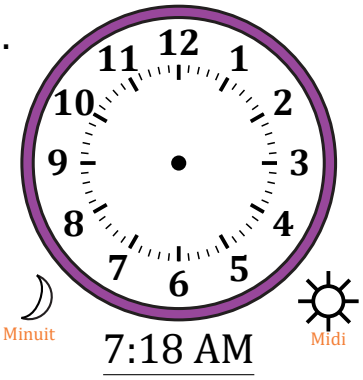

7:18 AM

8. 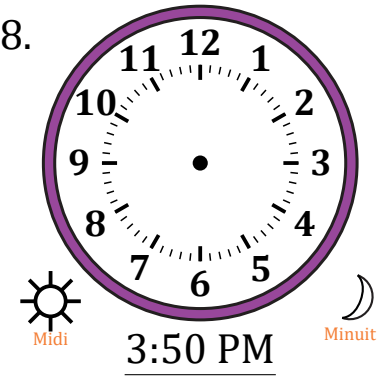

3:50 PM

9. 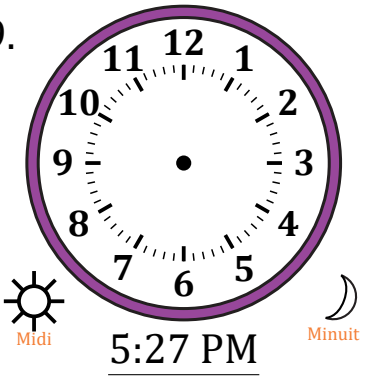

5:27 PM

10. 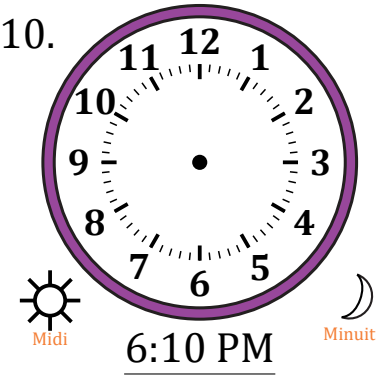

6:10 PM

11. 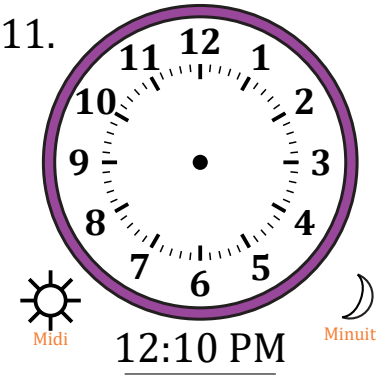

12:10 PM

12. 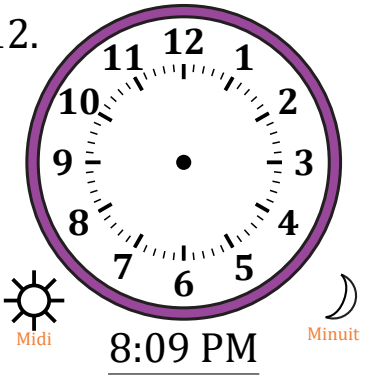

8:09 PM