Place d'Aiguiles sur Une Horloge Analogique (I)

Nom: _____ Date: _____

Placer les aiguilles de l'horloge pour qu'elles montrent le temps indiqué.

1. 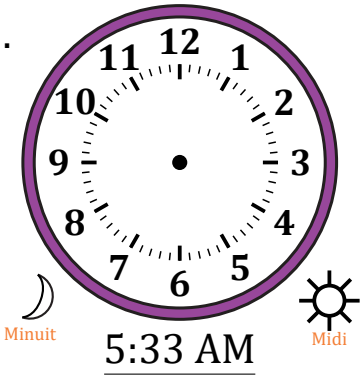

5:33 AM

2. 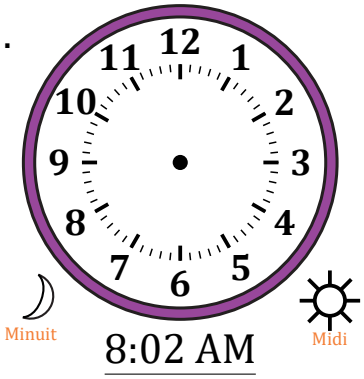

8:02 AM

3. 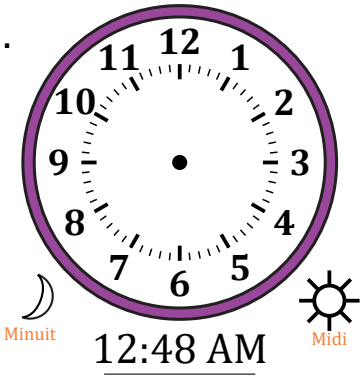

12:48 AM

4. 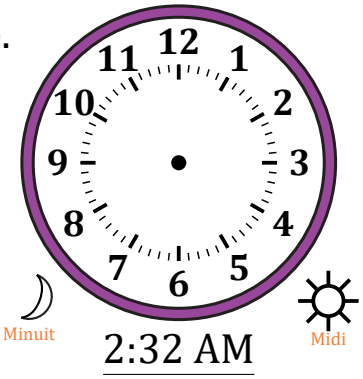

2:32 AM

5. 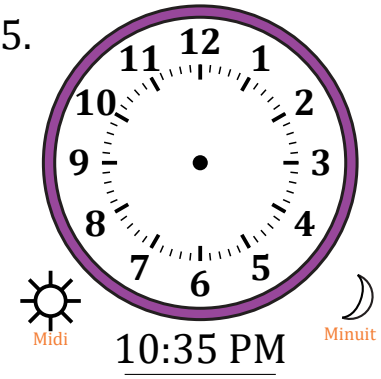

10:35 PM

6. 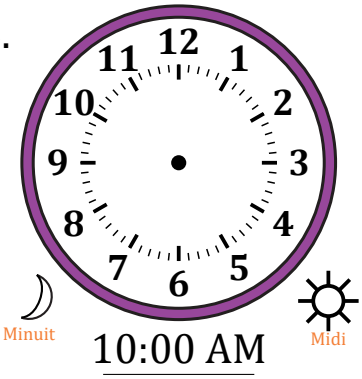

10:00 AM

7. 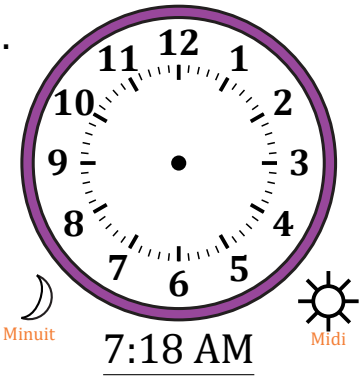

7:18 AM

8. 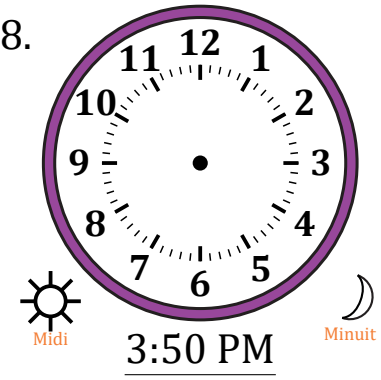

3:50 PM

9. 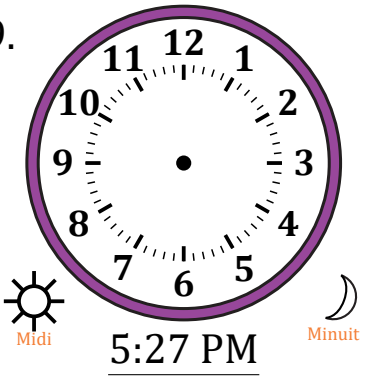

5:27 PM

10. 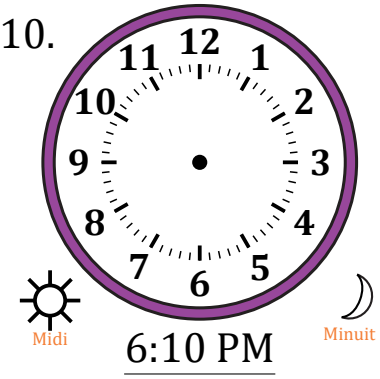

6:10 PM

11. 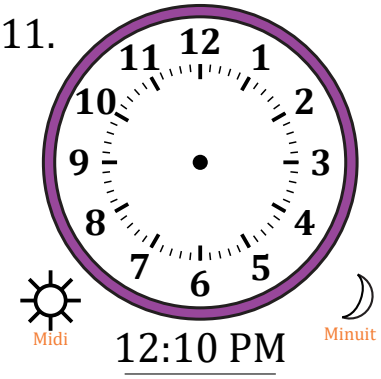

12:10 PM

12. 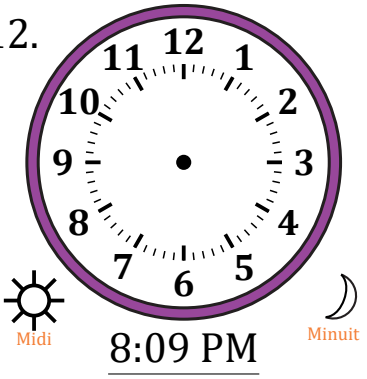

8:09 PM

Place d'Aiguiles sur Une Horloge Analogique (I) Solutions

Nom: _____ Date: _____

Placer les aiguilles de l'horloge pour qu'elles montrent le temps indiqué.

1.
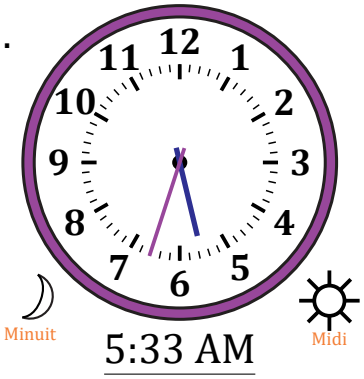

5:33 AM

2.
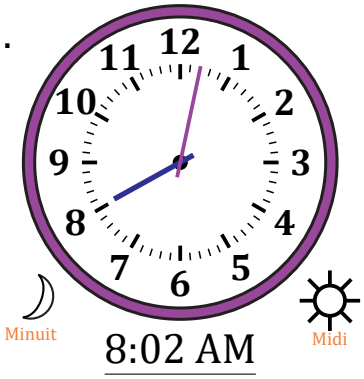

8:02 AM

3.
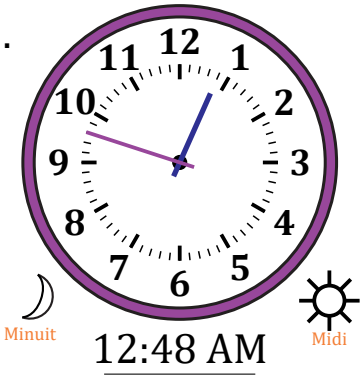

12:48 AM

4.
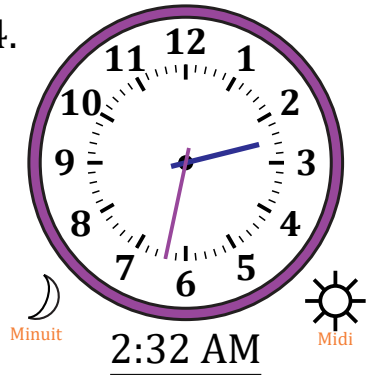

2:32 AM

5.
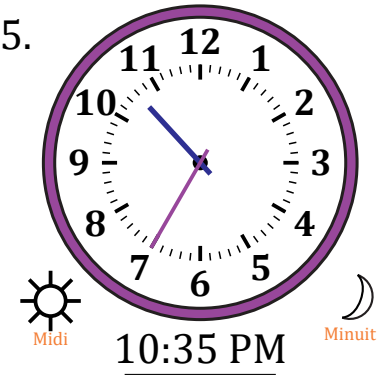

10:35 PM

6.
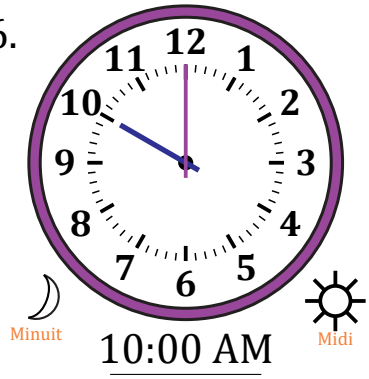

10:00 AM

7.
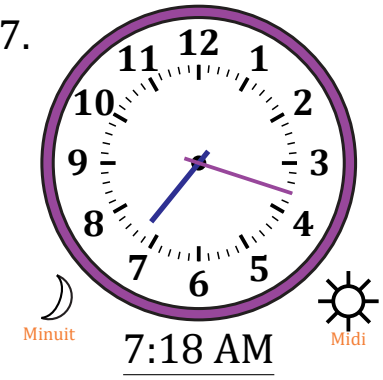

7:18 AM

8.
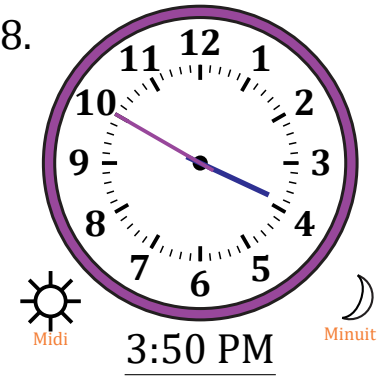

3:50 PM

9.
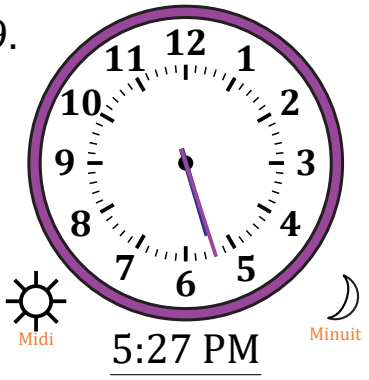

5:27 PM

10.
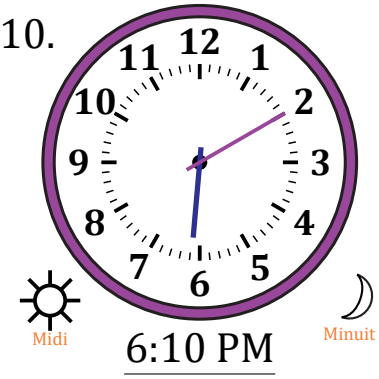

6:10 PM

11.
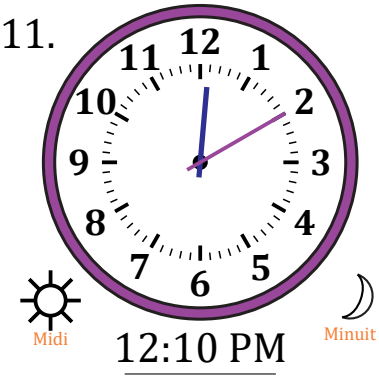

12:10 PM

12.
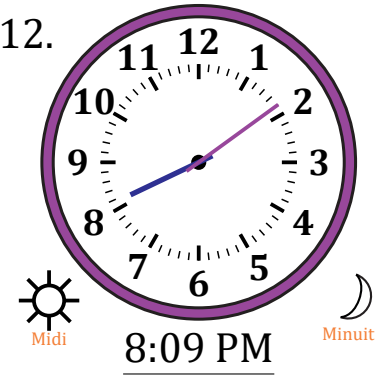

8:09 PM