Place d'Aiguiles sur Une Horloge Analogique (E)

Nom: _____ Date: _____

Placer les aiguilles de l'horloge pour qu'elles montrent le temps indiqué.

1. 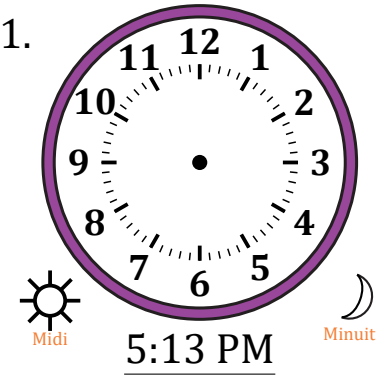

5:13 PM

2. 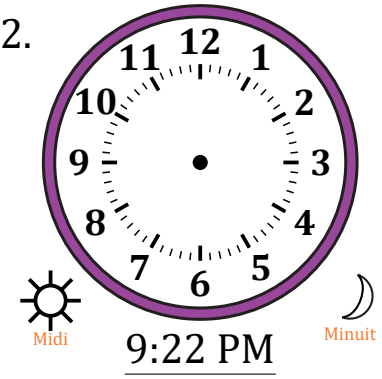

9:22 PM

3. 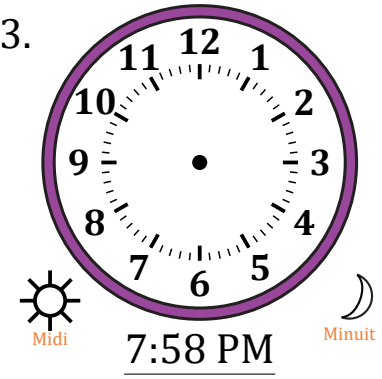

7:58 PM

4. 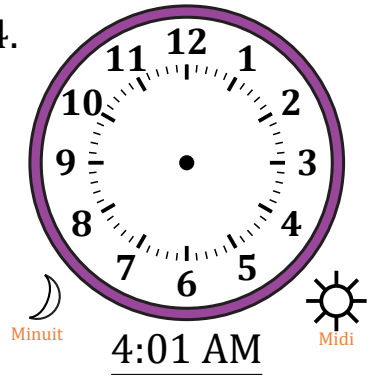

4:01 AM

5. 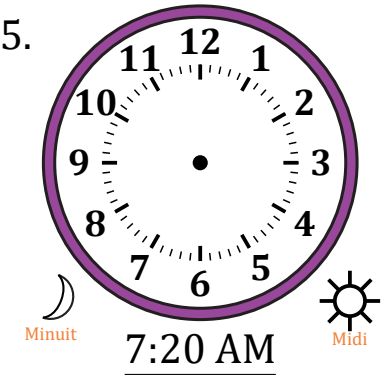

7:20 AM

6. 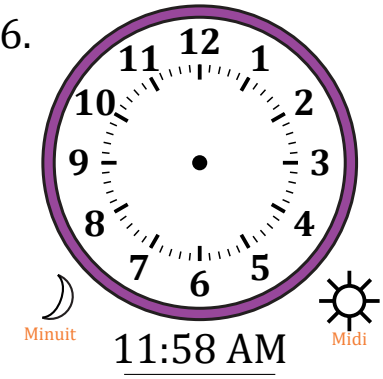

11:58 AM

7. 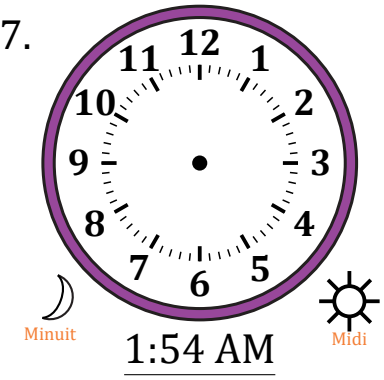

1:54 AM

8. 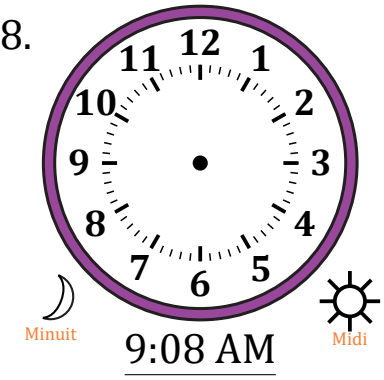

9:08 AM

9. 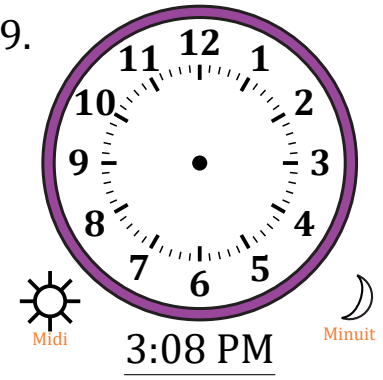

3:08 PM

10. 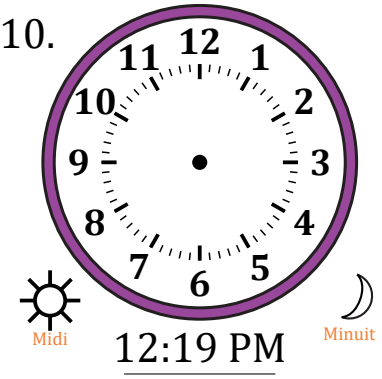

12:19 PM

11. 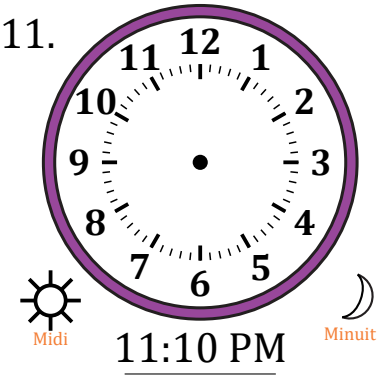

11:10 PM

12. 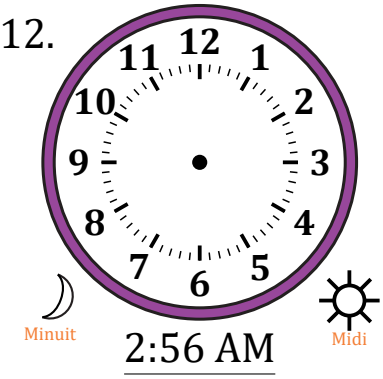

2:56 AM

Place d'Aiguiles sur Une Horloge Analogique (E) Solutions

Nom: _____ Date: _____

Placer les aiguilles de l'horloge pour qu'elles montrent le temps indiqué.

1. 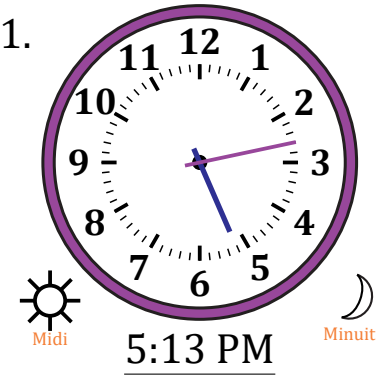

5:13 PM

2. 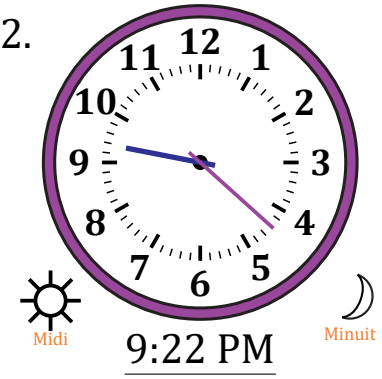

9:22 PM

3. 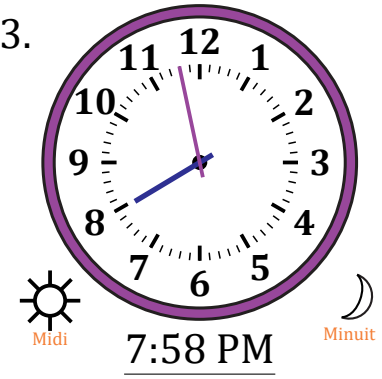

7:58 PM

4. 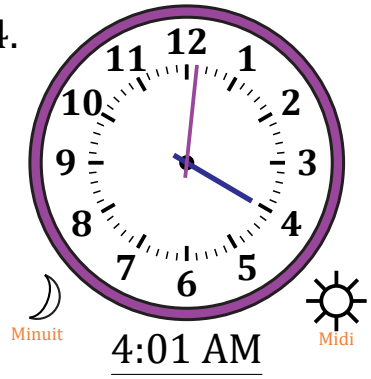

4:01 AM

5. 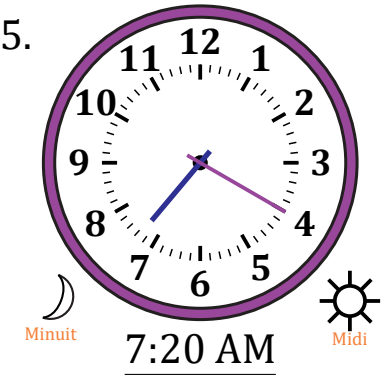

7:20 AM

6. 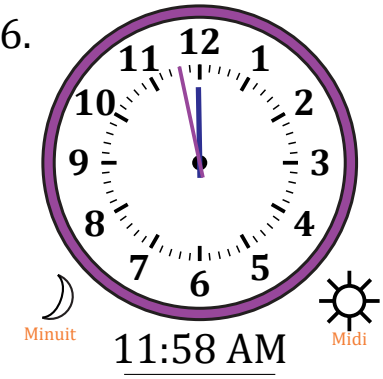

11:58 AM

7. 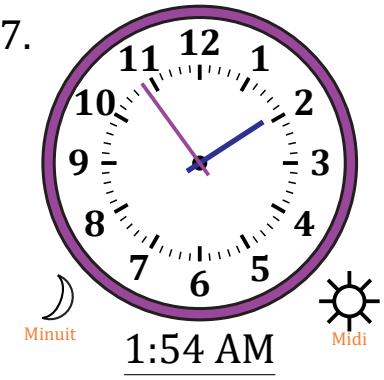

1:54 AM

8. 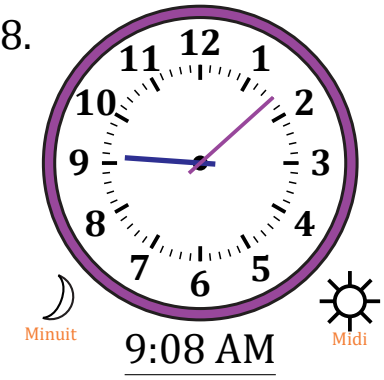

9:08 AM

9. 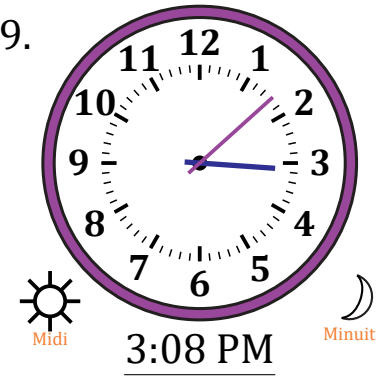

3:08 PM

10. 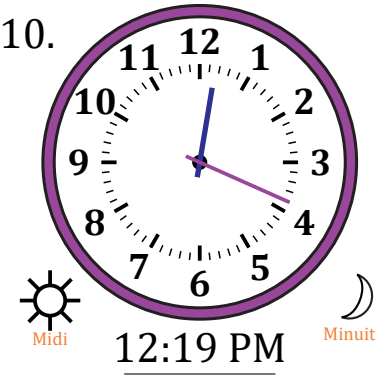

12:19 PM

11. 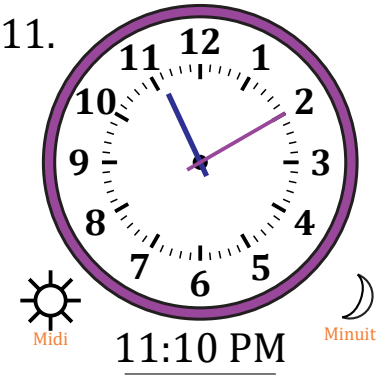

11:10 PM

12. 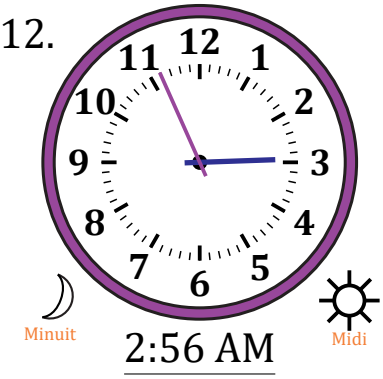

2:56 AM