Place d'Aiguiles sur Une Horloge Analogique (D)

Nom: _____ Date: _____

Placer les aiguilles de l'horloge pour qu'elles montrent le temps indiqué.

1. 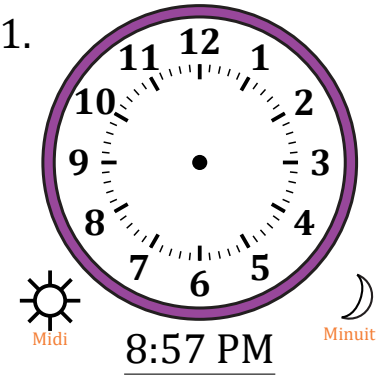

8:57 PM

2. 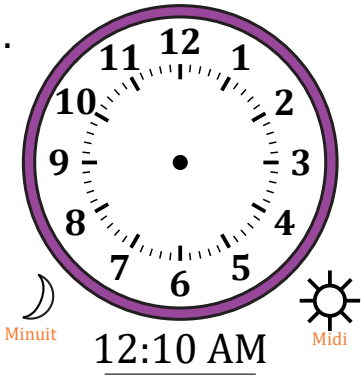

12:10 AM

3. 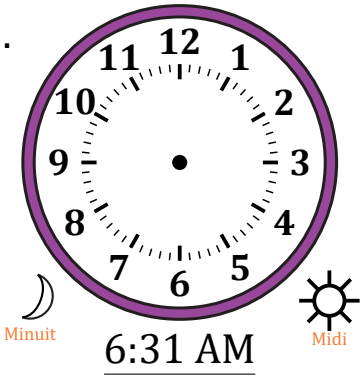

6:31 AM

4. 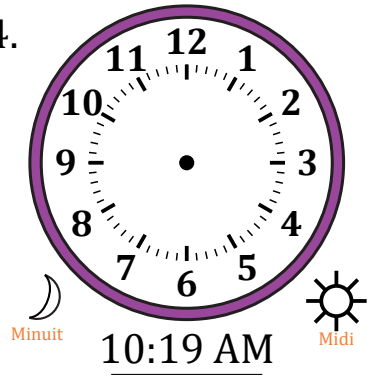

10:19 AM

5. 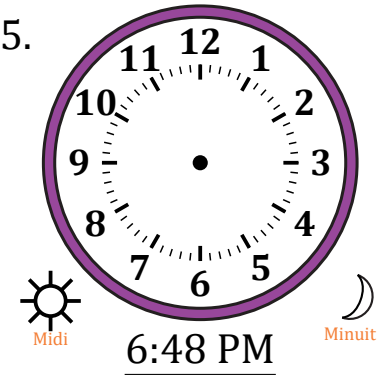

6:48 PM

6. 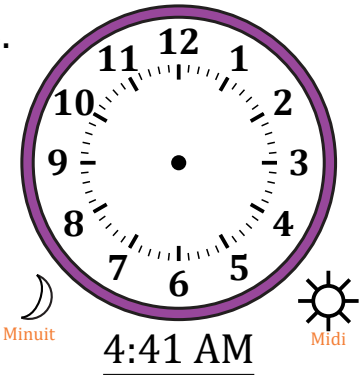

4:41 AM

7. 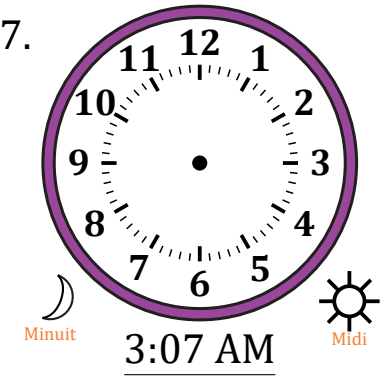

3:07 AM

8. 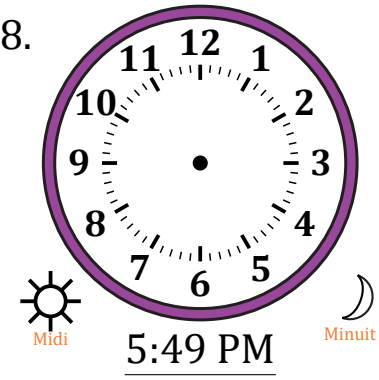

5:49 PM

9. 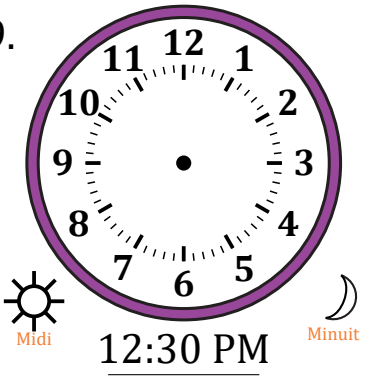

12:30 PM

10. 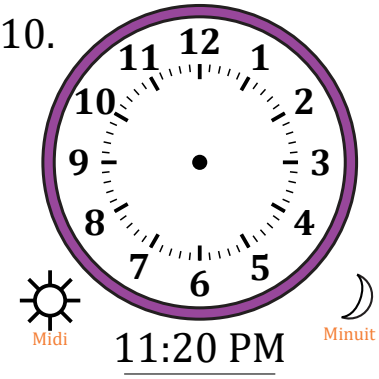

11:20 PM

11. 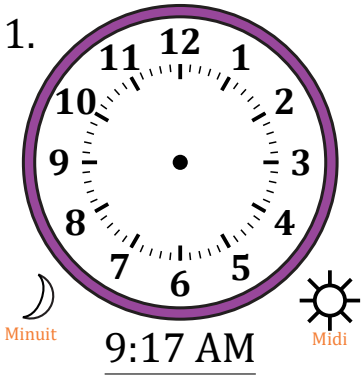

9:17 AM

12. 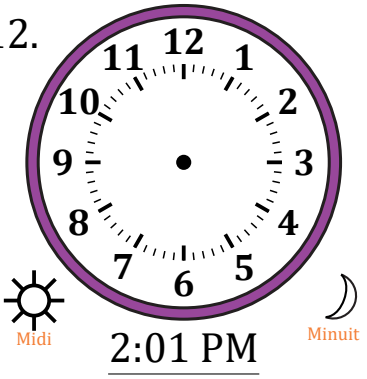

2:01 PM

Place d'Aiguiles sur Une Horloge Analogique (D) Solutions

Nom: _____ Date: _____

Placer les aiguilles de l'horloge pour qu'elles montrent le temps indiqué.

1. 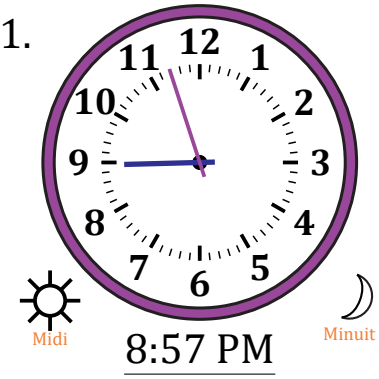

8:57 PM

2. 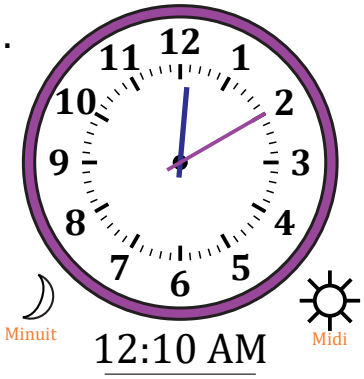

12:10 AM

3. 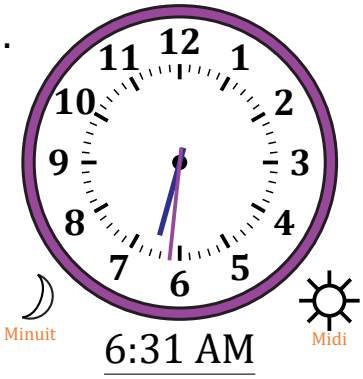

6:31 AM

4. 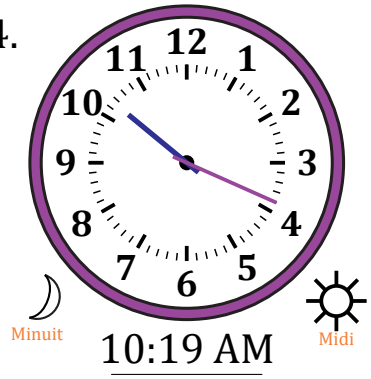

10:19 AM

5. 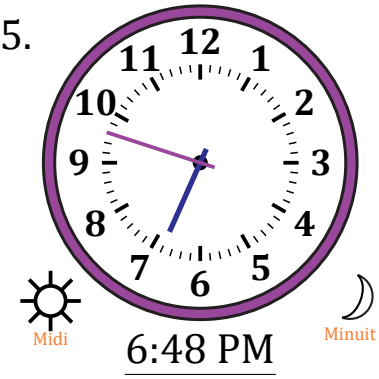

6:48 PM

6. 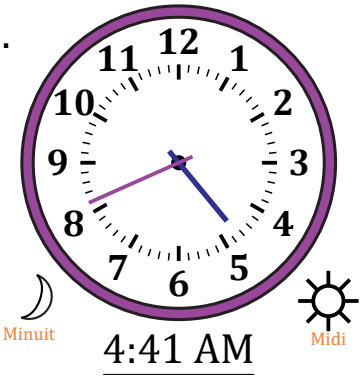

4:41 AM

7. 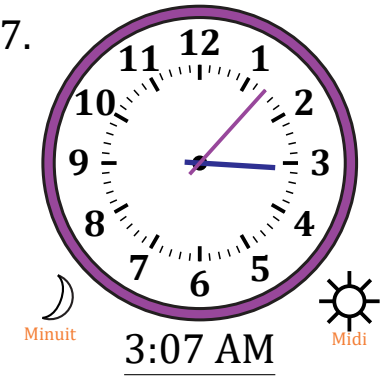

3:07 AM

8. 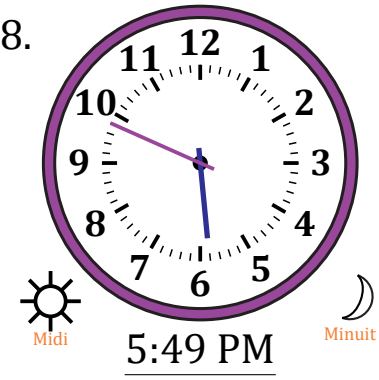

5:49 PM

9. 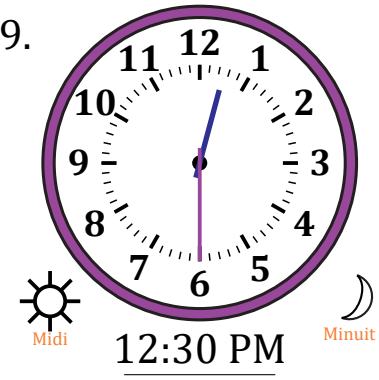

12:30 PM

10. 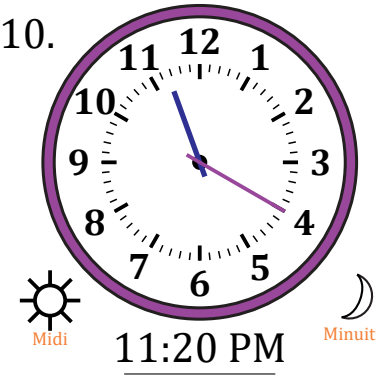

11:20 PM

11. 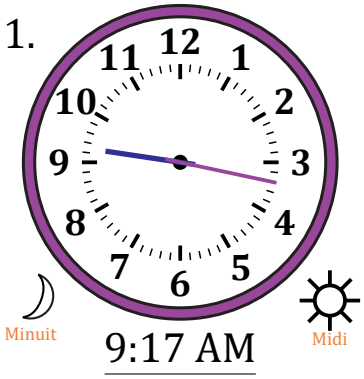

9:17 AM

12. 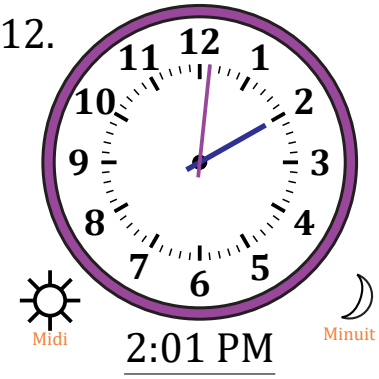

2:01 PM