Place d'Aiguiles sur Une Horloge Analogique (C)

Nom: _____ Date: _____

Placer les aiguilles de l'horloge pour qu'elles montrent le temps indiqué.

1. 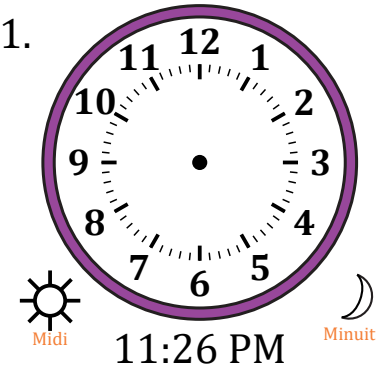

11:26 PM

2. 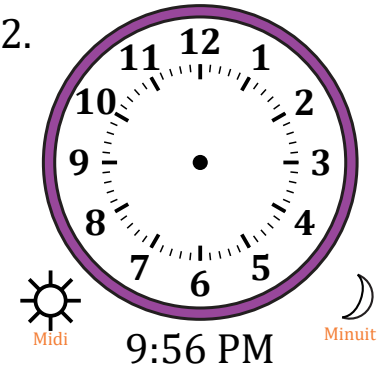

9:56 PM

3. 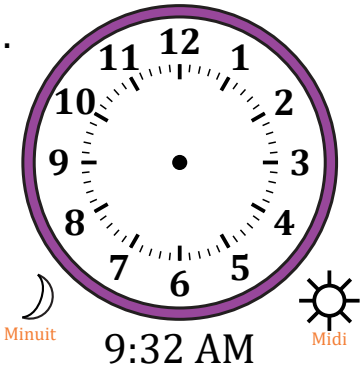

9:32 AM

4. 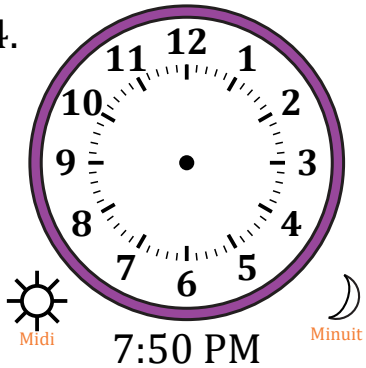

7:50 PM

5. 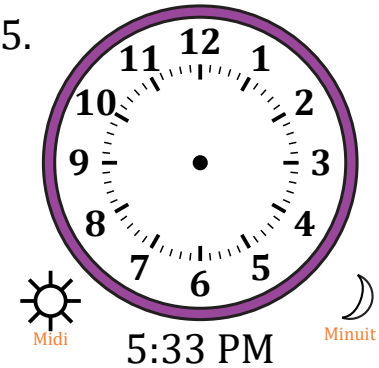

5:33 PM

6. 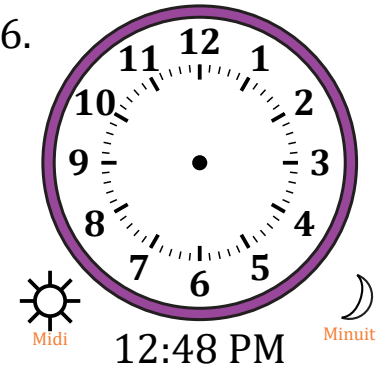

12:48 PM

7. 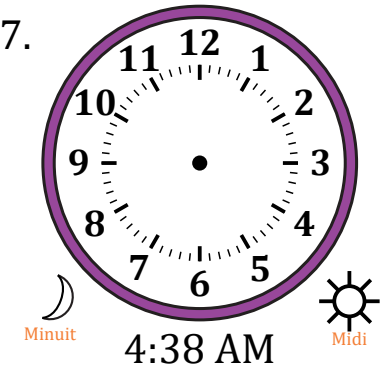

4:38 AM

8. 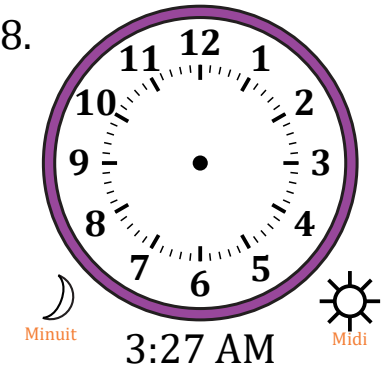

3:27 AM

9. 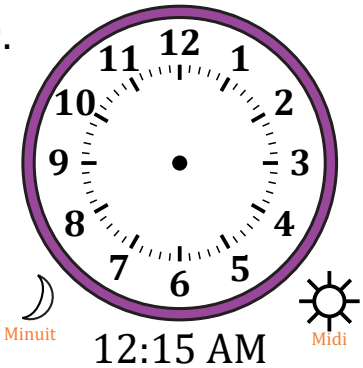

12:15 AM

10. 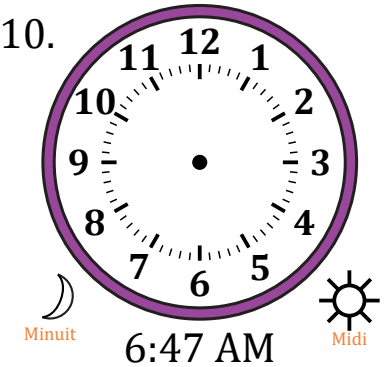

6:47 AM

11. 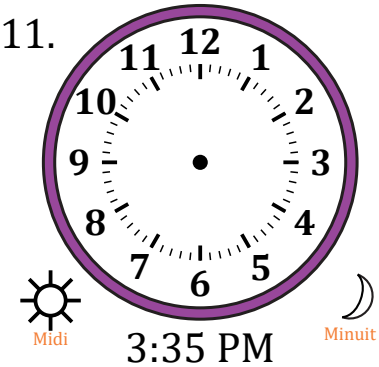

3:35 PM

12. 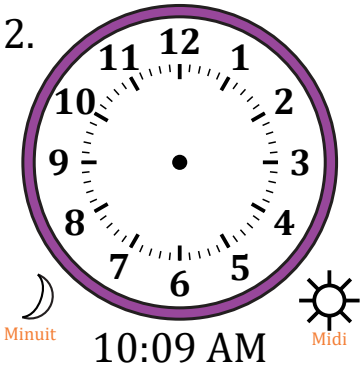

10:09 AM

Place d'Aiguiles sur Une Horloge Analogique (C) Solutions

Nom: _____ Date: _____

Placer les aiguilles de l'horloge pour qu'elles montrent le temps indiqué.

1. 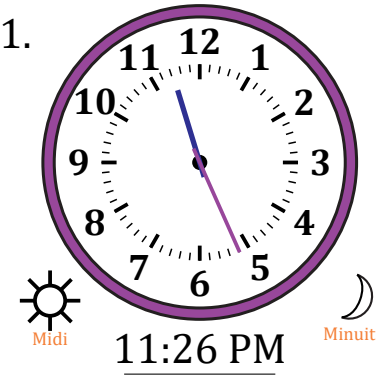

11:26 PM

2. 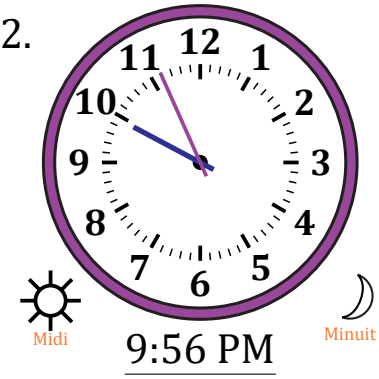

9:56 PM

3. 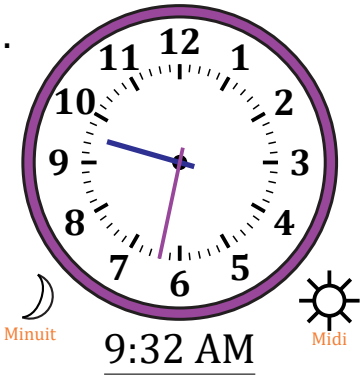

9:32 AM

4. 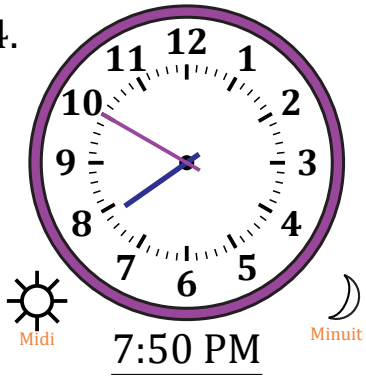

7:50 PM

5. 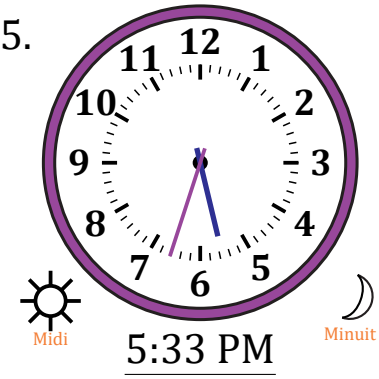

5:33 PM

6. 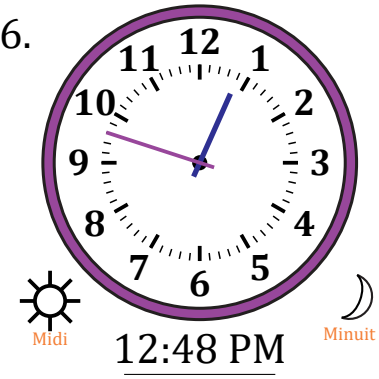

12:48 PM

7. 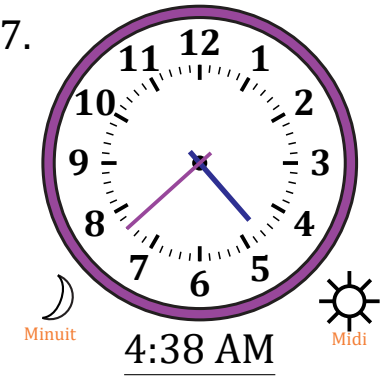

4:38 AM

8. 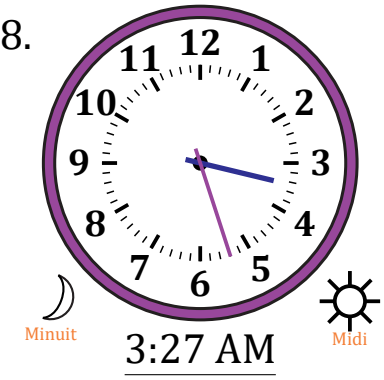

3:27 AM

9. 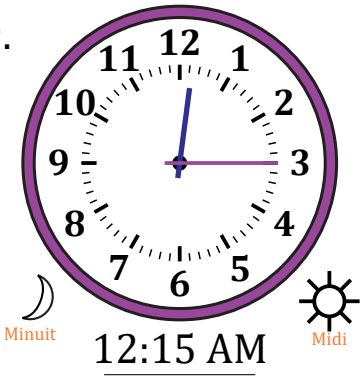

12:15 AM

10. 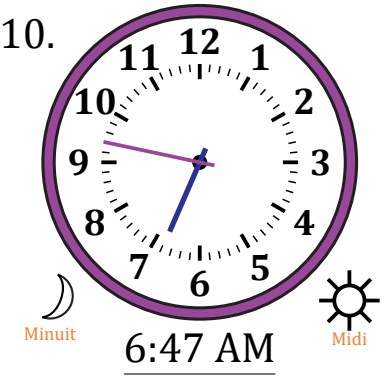

6:47 AM

11. 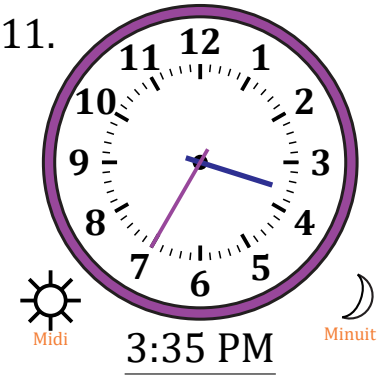

3:35 PM

12. 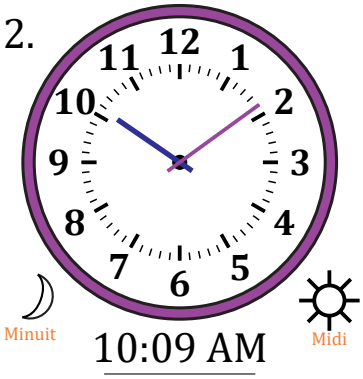

10:09 AM