Place d'Aiguiles sur Une Horloge Analogique (B)

Nom: _____ Date: _____

Placer les aiguilles de l'horloge pour qu'elles montrent le temps indiqué.

1.
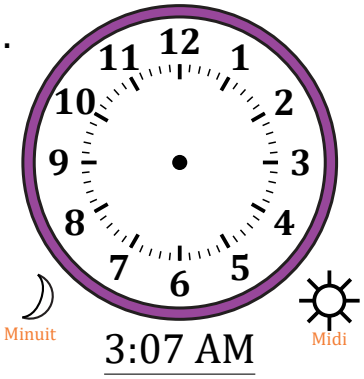

3:07 AM

2.
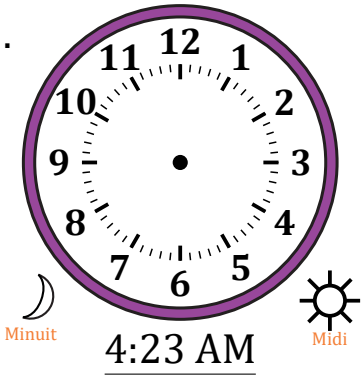

4:23 AM

3.
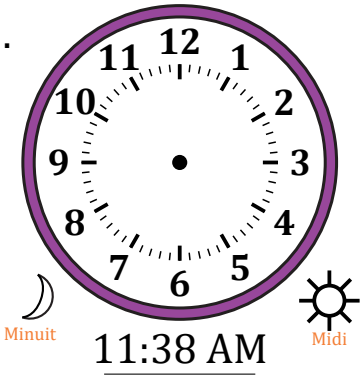

11:38 AM

4.
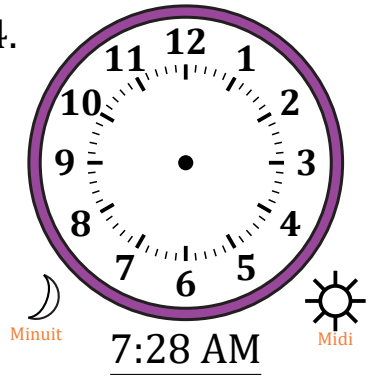

7:28 AM

5.
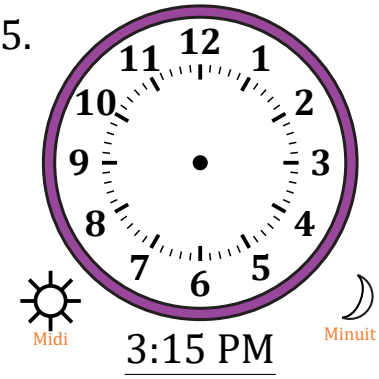

3:15 PM

6.
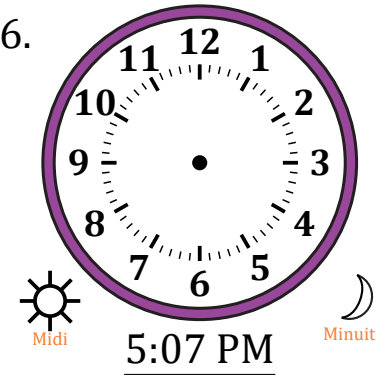

5:07 PM

7.
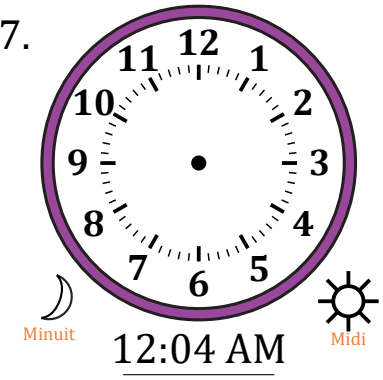

12:04 AM

8.
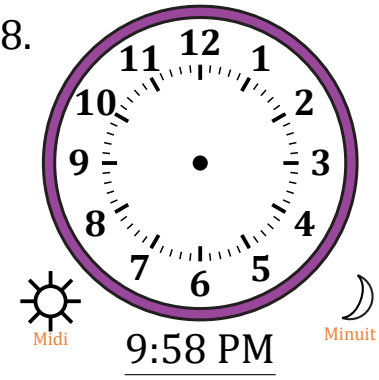

9:58 PM

9.
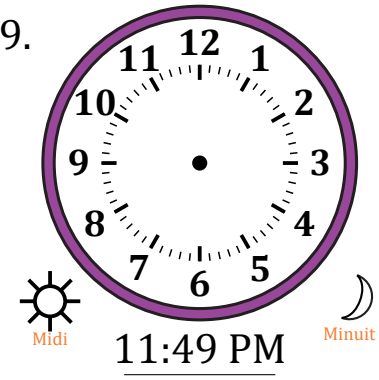

11:49 PM

10.
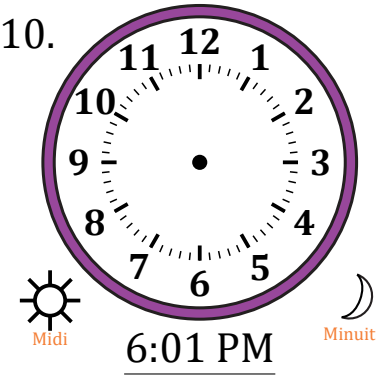

6:01 PM

11.
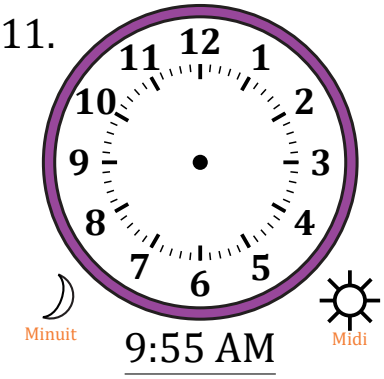

9:55 AM

12.
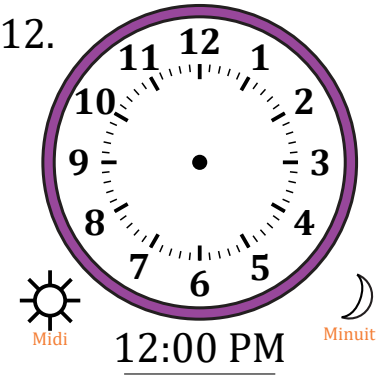

12:00 PM

Place d'Aiguiles sur Une Horloge Analogique (B) Solutions

Nom: _____ Date: _____

Placer les aiguilles de l'horloge pour qu'elles montrent le temps indiqué.

1.
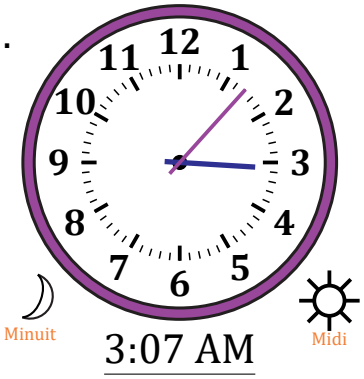

3:07 AM

2.
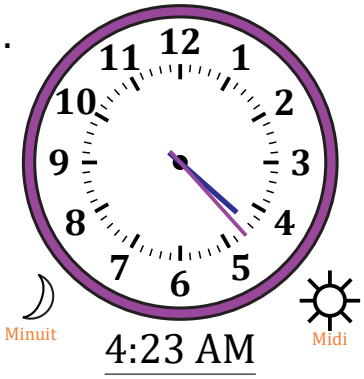

4:23 AM

3.
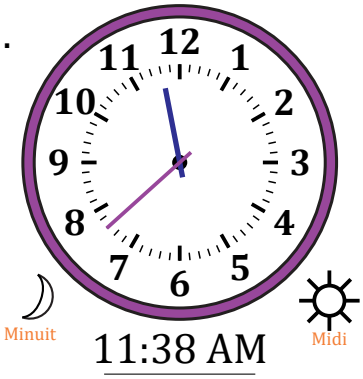

11:38 AM

4.
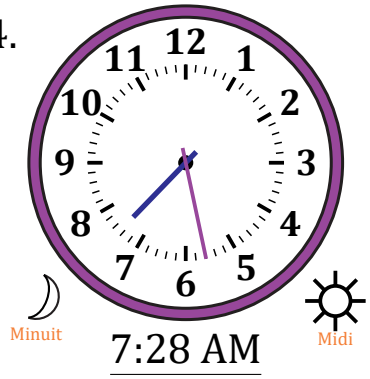

7:28 AM

5.
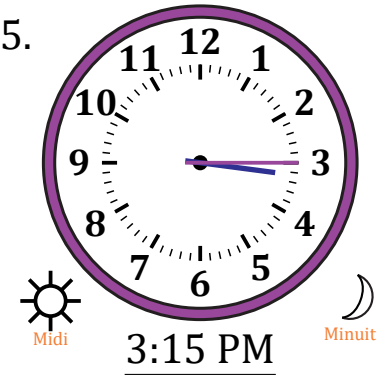

3:15 PM

6.
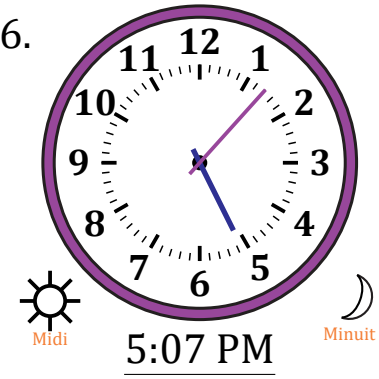

5:07 PM

7.
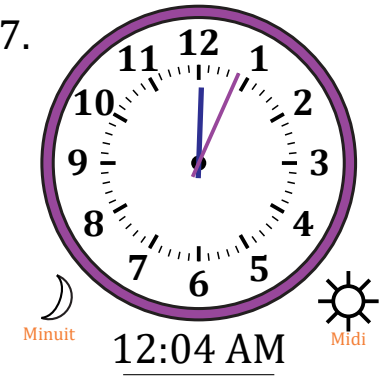

12:04 AM

8.
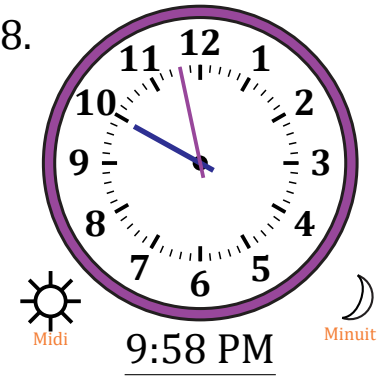

9:58 PM

9.
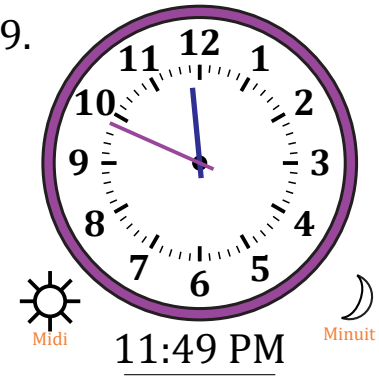

11:49 PM

10.
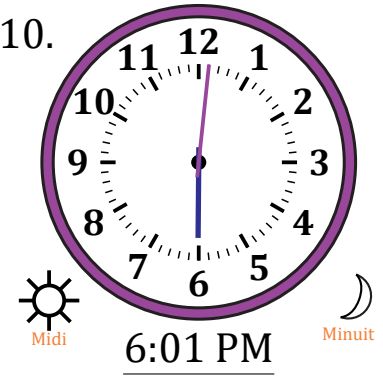

6:01 PM

11.
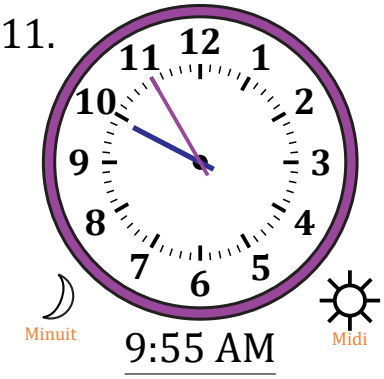

9:55 AM

12.
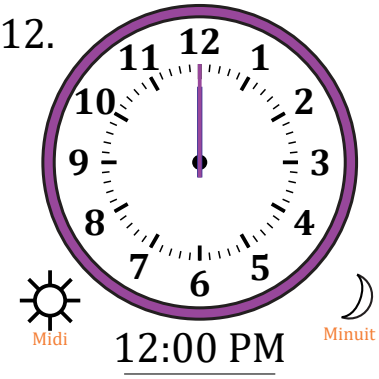

12:00 PM