Place d'Aiguiles sur Une Horloge Analogique (B)

Nom: _____ Date: _____

Placer les aiguilles de l'horloge pour qu'elles montrent le temps indiqué.

1. 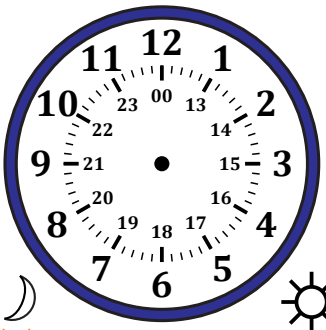

11h12m

2. 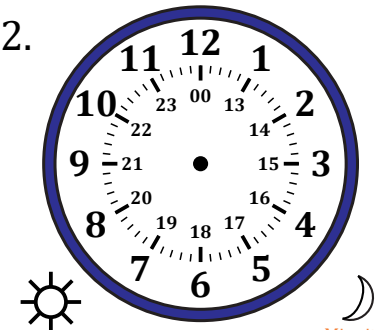

16h16m

3. 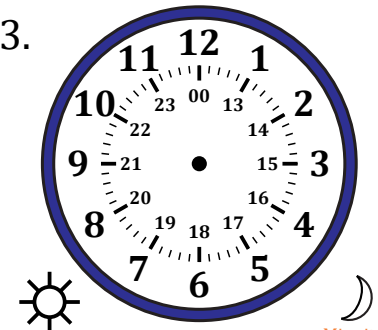

14h21m

4. 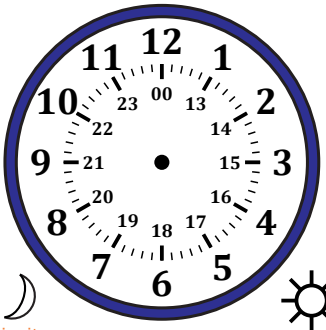

08h51m

5. 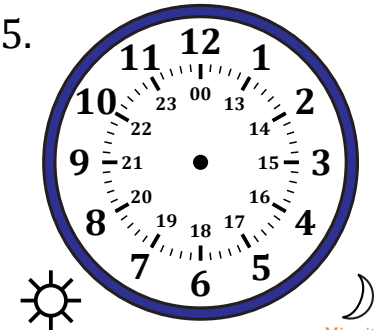

19h28m

6. 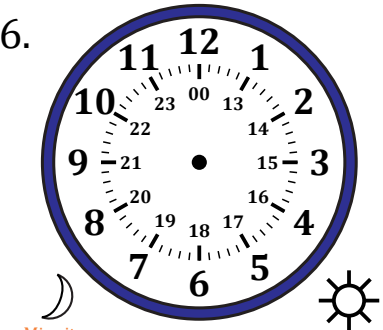

07h10m

7. 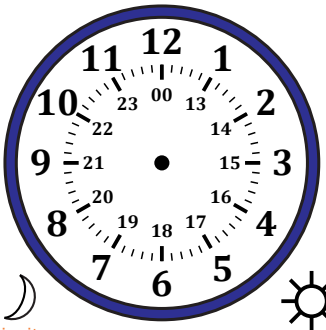

04h11m

8. 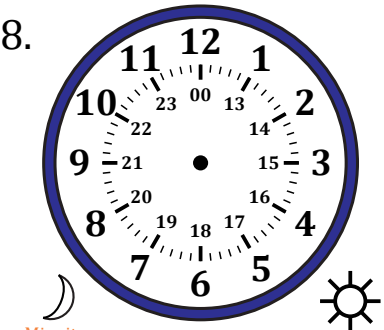

01h37m

9. 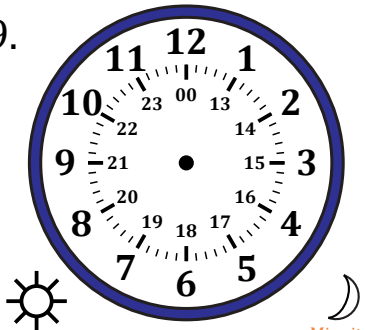

12h04m

10. 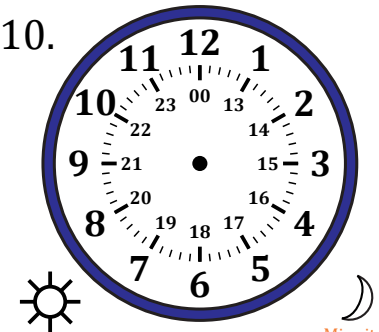

20h34m

11. 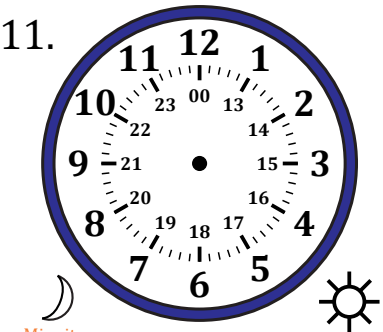

03h24m

12. 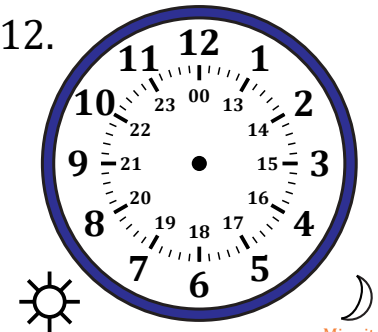

23h33m

Place d'Aiguiles sur Une Horloge Analogique (B) Solutions

Nom: _____ Date: _____

Placer les aiguilles de l'horloge pour qu'elles montrent le temps indiqué.

1. 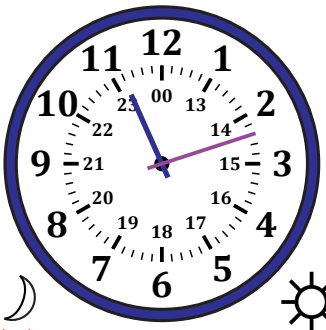

11h12m

2. 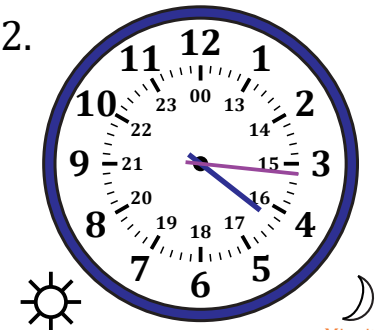

16h16m

3. 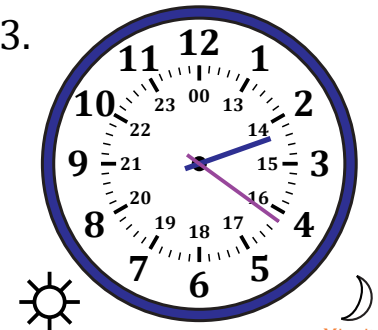

14h21m

4. 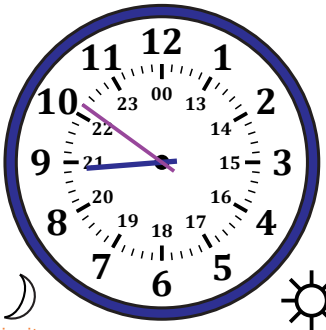

08h51m

5. 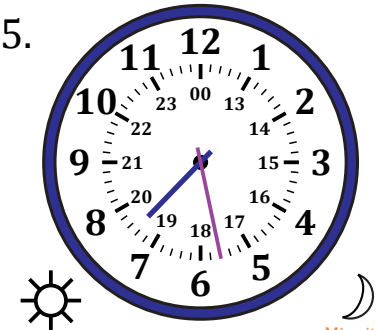

19h28m

6. 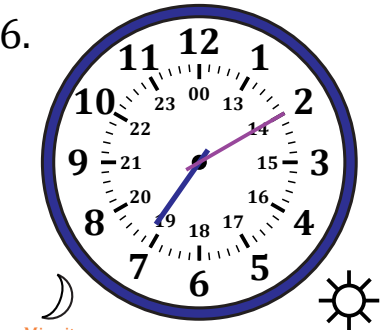

07h10m

7. 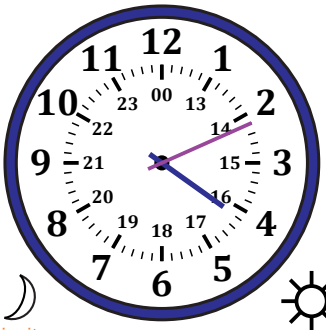

04h11m

8. 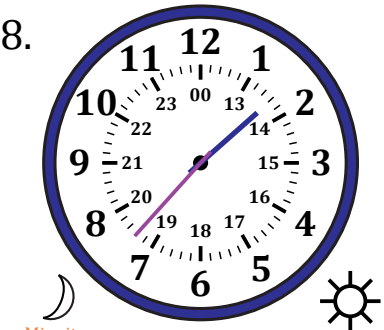

01h37m

9. 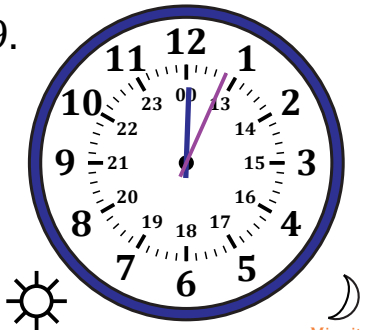

12h04m

10. 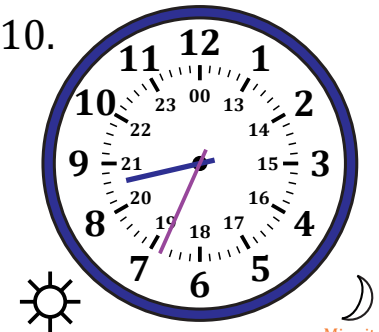

20h34m

11. 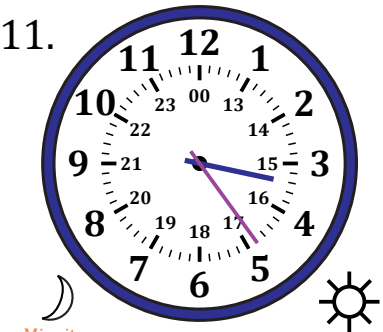

03h24m

12. 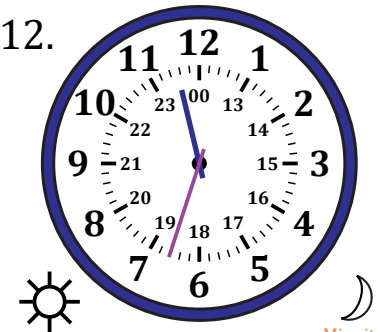

23h33m