


Lecture d'une Horloge Analogique (J)

Nom: _____

Date: _____

Lisez chaque heure et écrivez-la dans l'espace sous l'horloge.


1.



Minuit

Midi


2.



Midi

Minuit


3.



Midi

Minuit


4.



Midi

Minuit


5.



Minuit

Midi

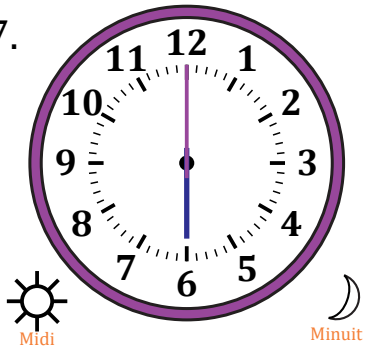
6.



Minuit

Midi

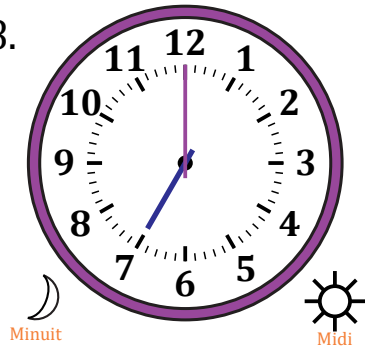
7.



Midi

Minuit


8.



Minuit

Midi


9.



Minuit

Midi

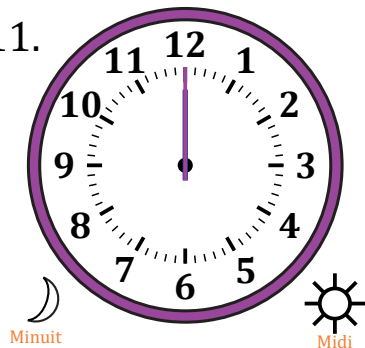
10.



Midi

Minuit


11.



Minuit

Midi

12.



Midi

Minuit
