Lecture d'une Horloge Analogique (I)

Nom: _____ Date: _____

Lisez chaque heure et écrivez-la dans l'espace sous l'horloge.

1.
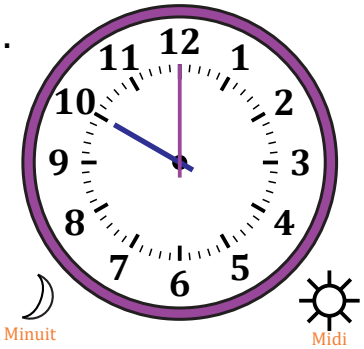

_____

2.
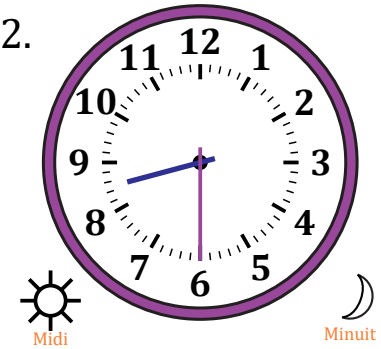

_____

3.
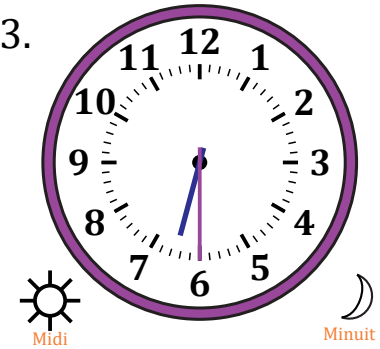

_____

4.
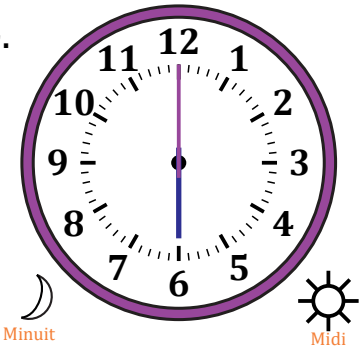

_____

5.
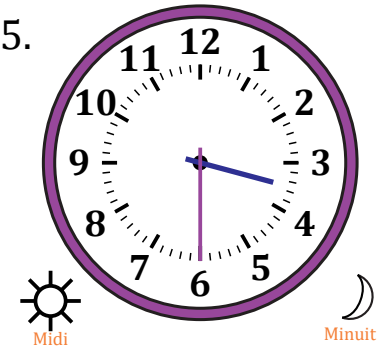

_____

6.
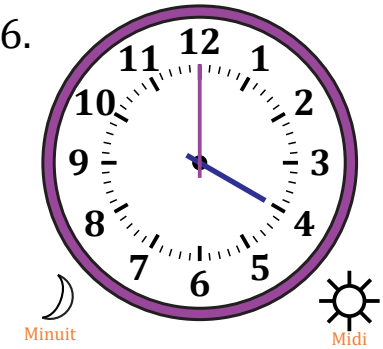

_____

7.
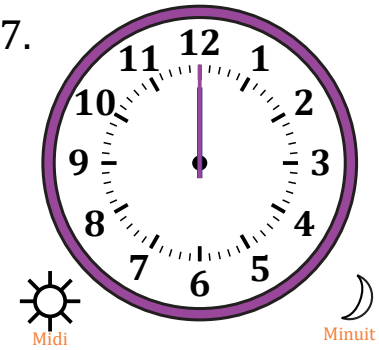

_____

8.
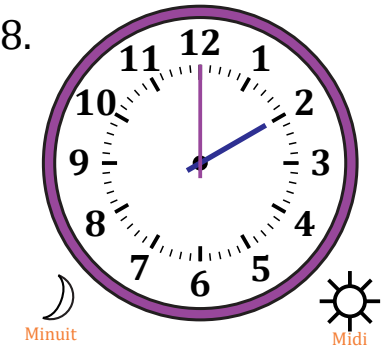

_____

9.
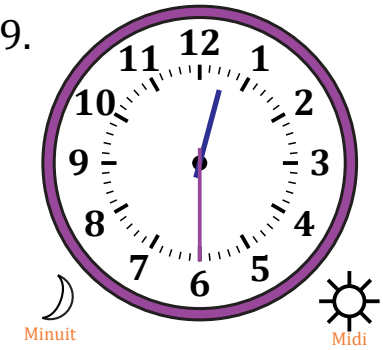

_____

10.
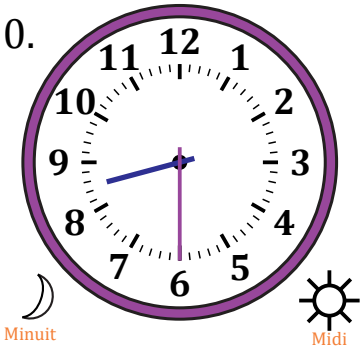

_____

11.
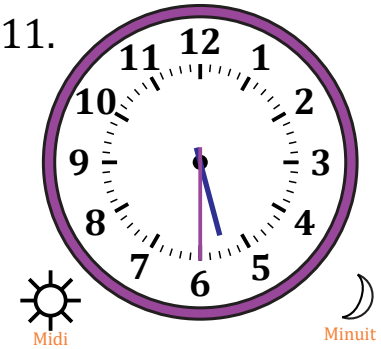

_____

12.
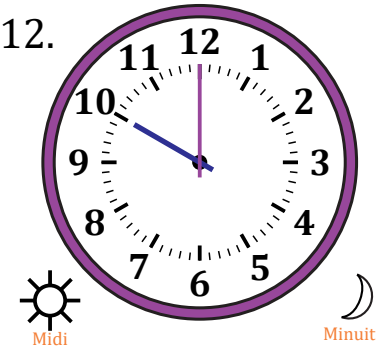

_____

Lecture d'une Horloge Analogique (I) Solutions

Nom: _____ Date: _____

Lisez chaque heure et écrivez-la dans l'espace sous l'horloge.

1. 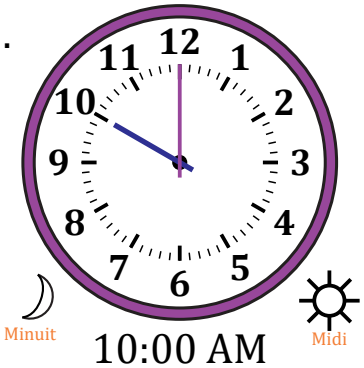

10:00 AM

2. 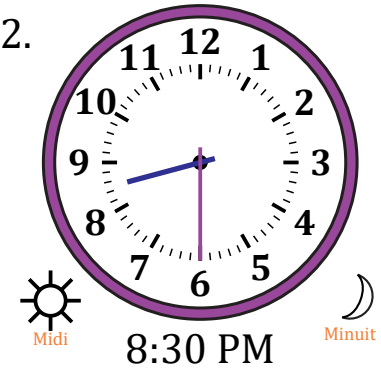

8:30 PM

3. 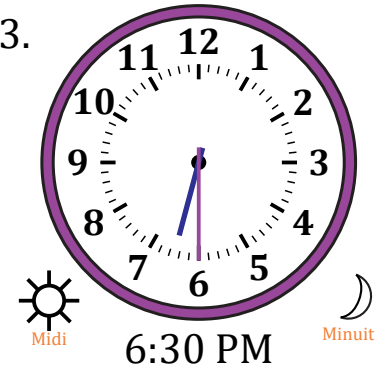

6:30 PM

4. 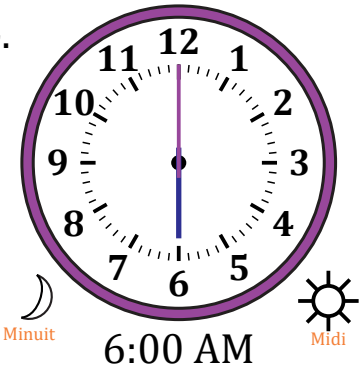

6:00 AM

5. 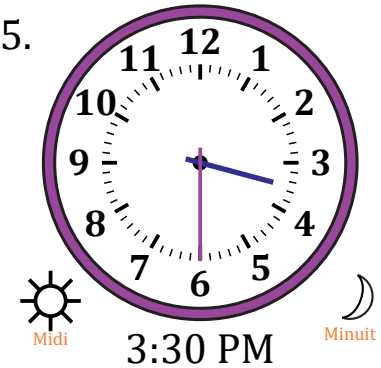

3:30 PM

6. 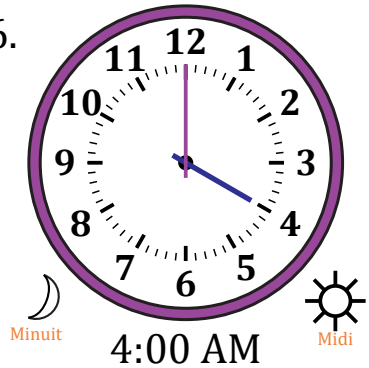

4:00 AM

7. 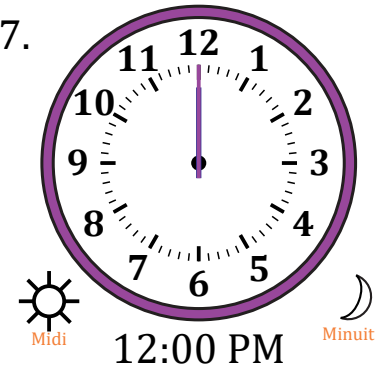

12:00 PM

8. 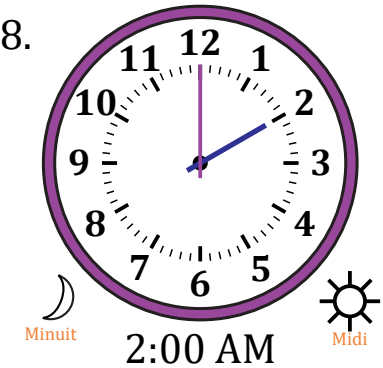

2:00 AM

9. 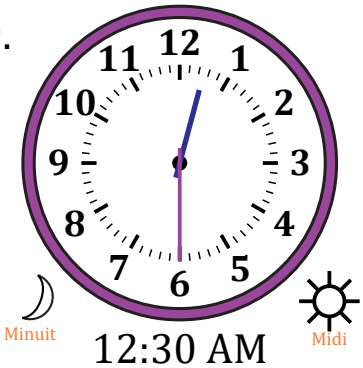

12:30 AM

10. 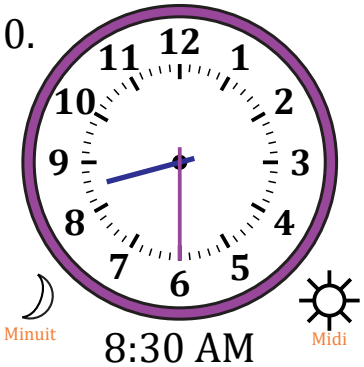

8:30 AM

11. 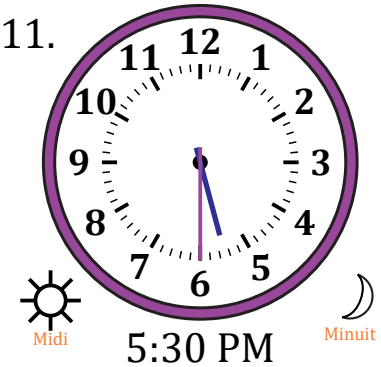

5:30 PM

12. 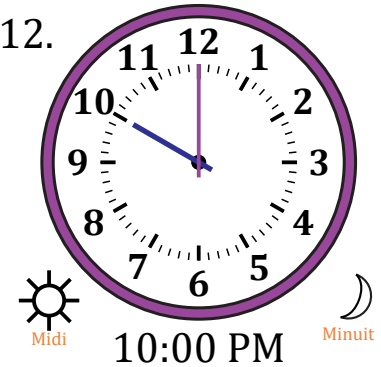

10:00 PM