Lecture d'une Horloge Analogique (B)

Nom: _____ Date: _____

Lisez chaque heure et écrivez-la dans l'espace sous l'horloge.

1.
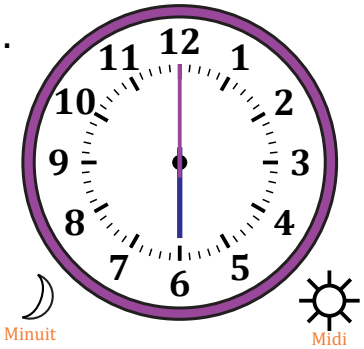

_____

2.
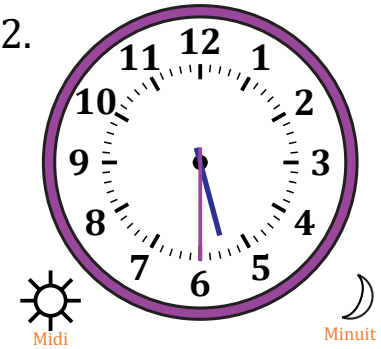

_____

3.
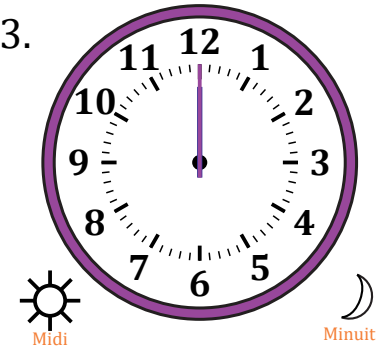

_____

4.
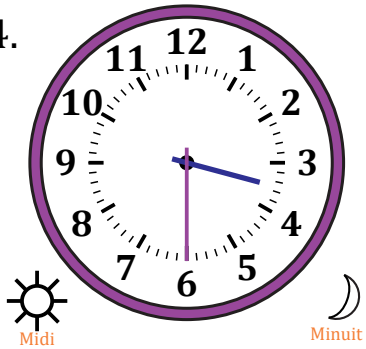

_____

5.
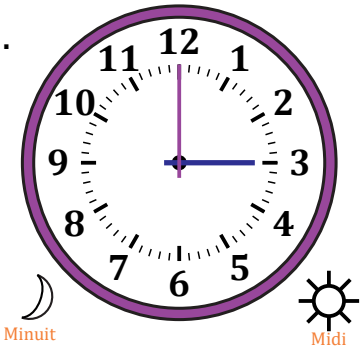

_____

6.
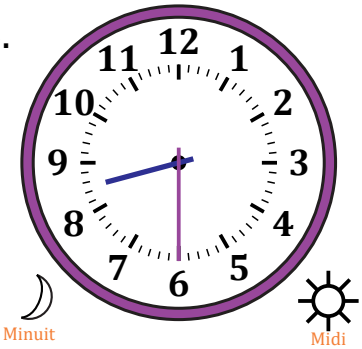

_____

7.
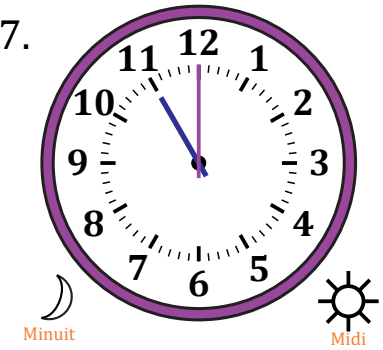

_____

8.
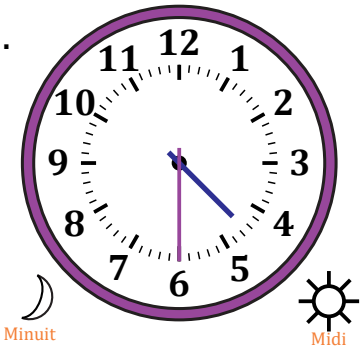

_____

9.
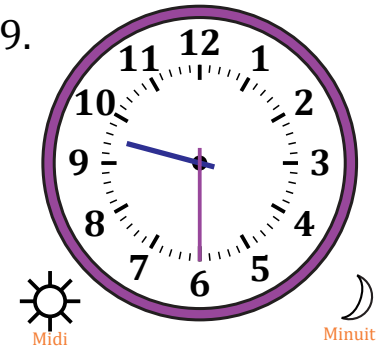

_____

10.
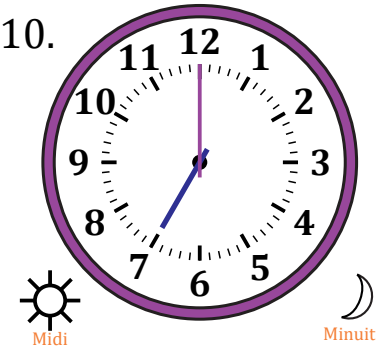

_____

11.
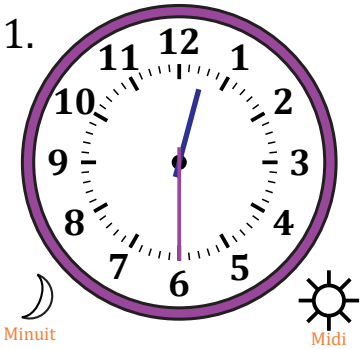

_____

12.
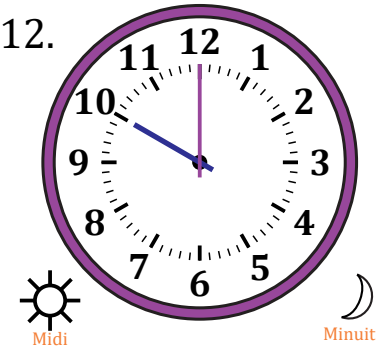

_____

Lecture d'une Horloge Analogique (B) Solutions

Nom: _____ Date: _____

Lisez chaque heure et écrivez-la dans l'espace sous l'horloge.

1. 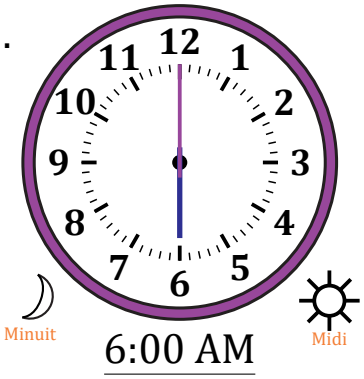

6:00 AM

2. 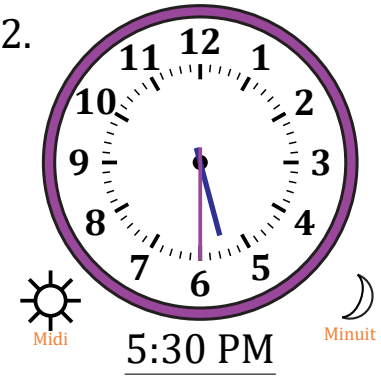

5:30 PM

3. 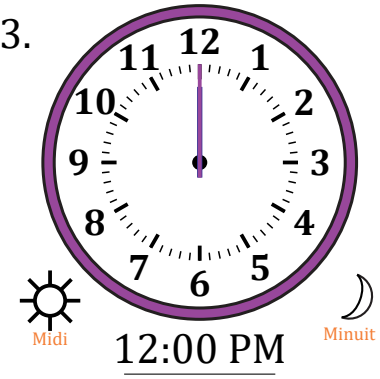

12:00 PM

4. 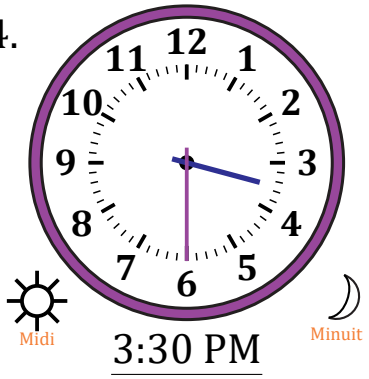

3:30 PM

5. 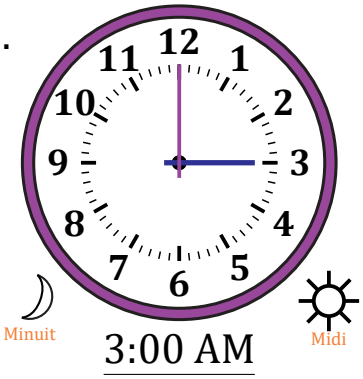

3:00 AM

6. 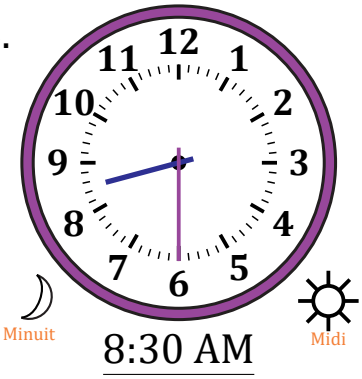

8:30 AM

7. 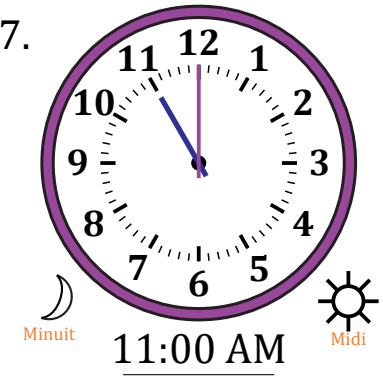

11:00 AM

8. 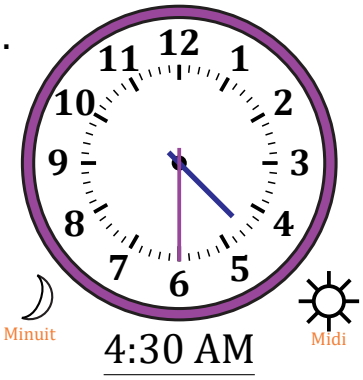

4:30 AM

9. 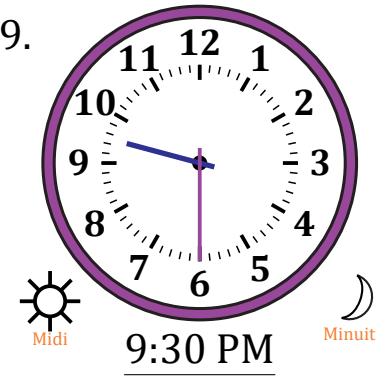

9:30 PM

10. 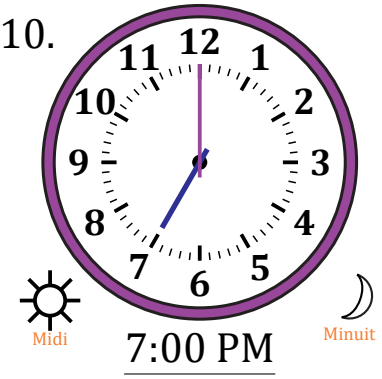

7:00 PM

11. 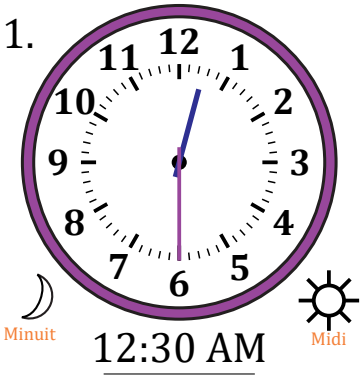

12:30 AM

12. 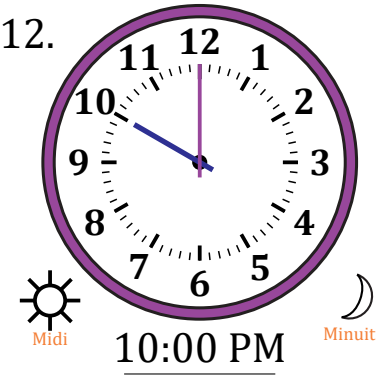

10:00 PM