Lecture d'une Horloge Analogique (H)

Nom: _____ Date: _____

Lisez chaque heure et écrivez-la dans l'espace sous l'horloge.

1.
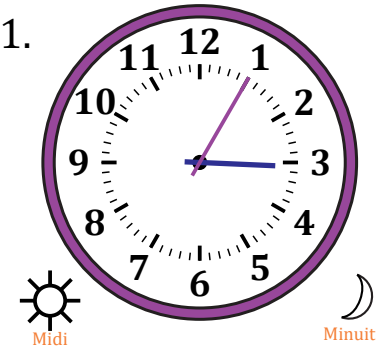

_____

2.
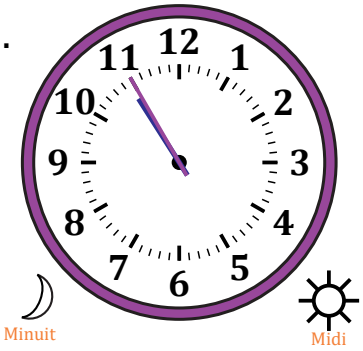

_____

3.
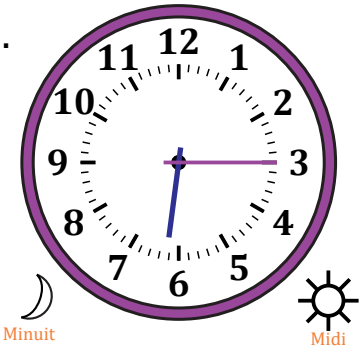

_____

4.
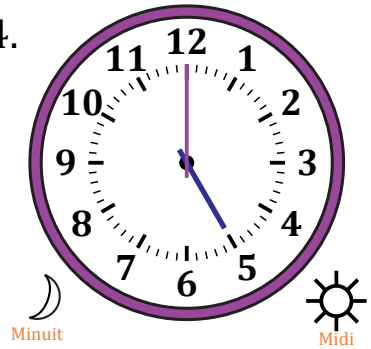

_____

5.
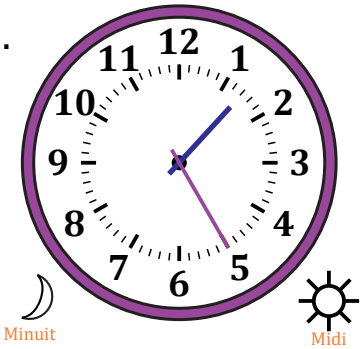

_____

6.
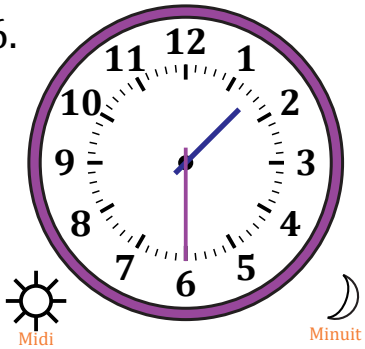

_____

7.
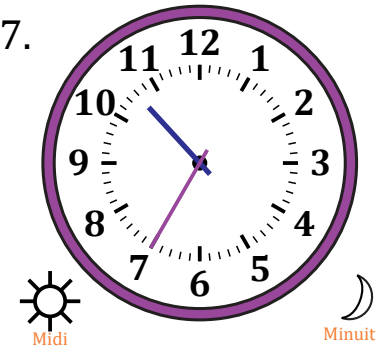

_____

8.
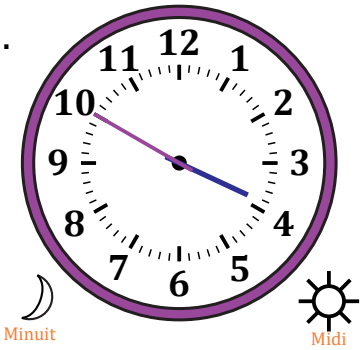

_____

9.
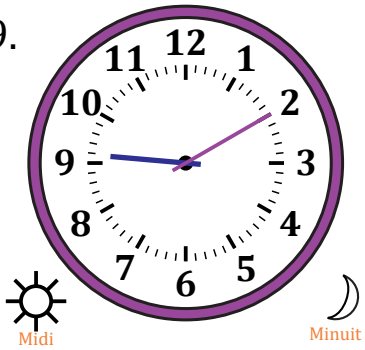

_____

10.
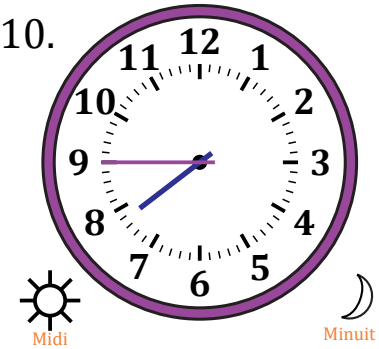

_____

11.
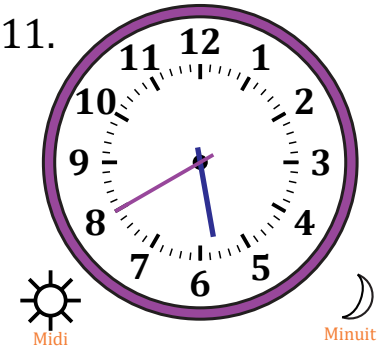

_____

12.
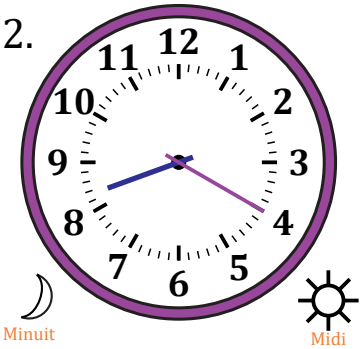

_____

Lecture d'une Horloge Analogique (H) Solutions

Nom: _____ Date: _____

Lisez chaque heure et écrivez-la dans l'espace sous l'horloge.

1. 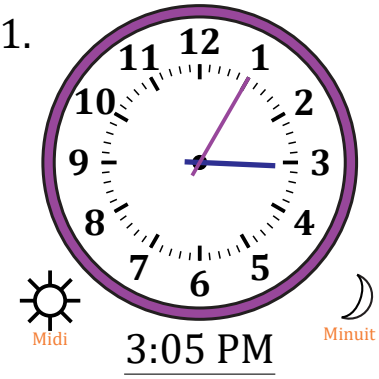

3:05 PM

2. 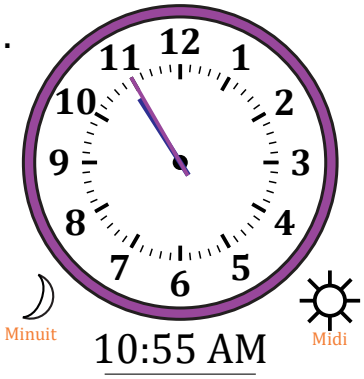

10:55 AM

3. 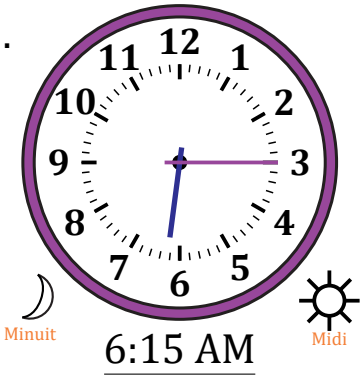

6:15 AM

4. 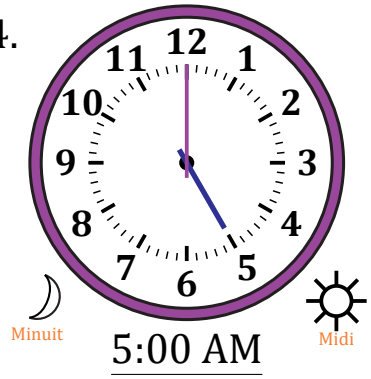

5:00 AM

5. 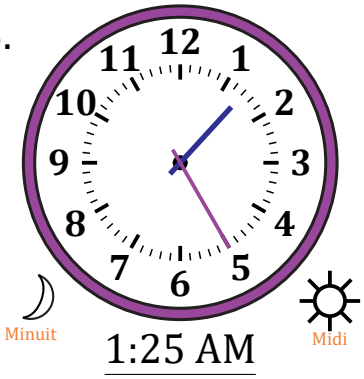

1:25 AM

6. 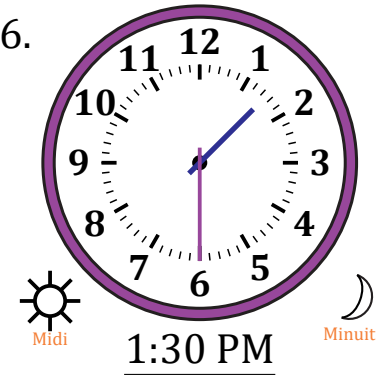

1:30 PM

7. 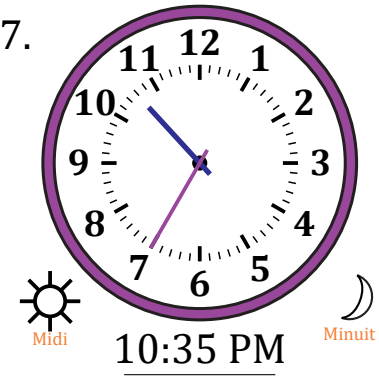

10:35 PM

8. 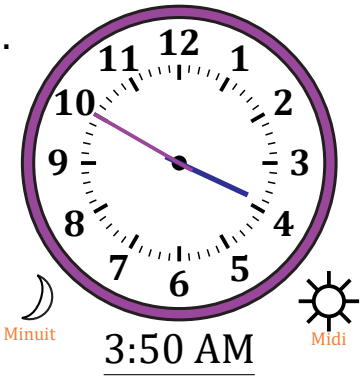

3:50 AM

9. 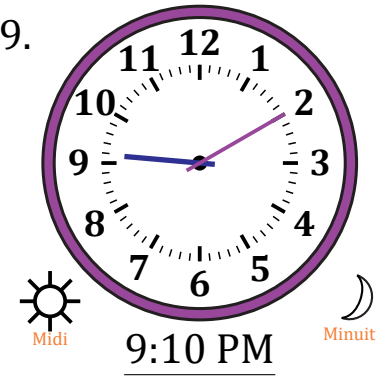

9:10 PM

10. 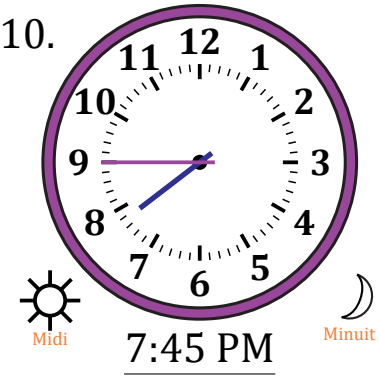

7:45 PM

11. 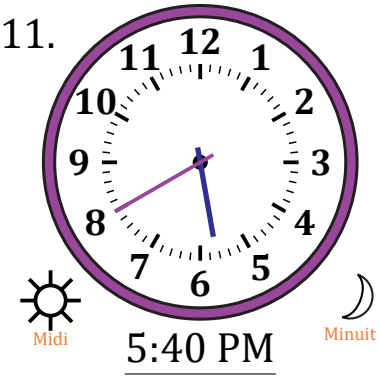

5:40 PM

12. 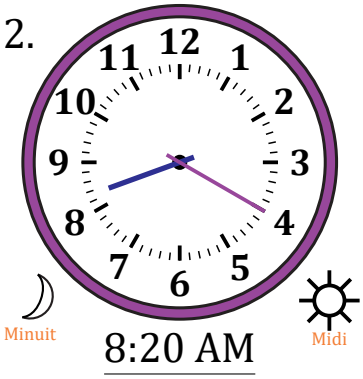

8:20 AM