Lecture d'une Horloge Analogique (C)

Nom: _____ Date: _____

Lisez chaque heure et écrivez-la dans l'espace sous l'horloge.

1.
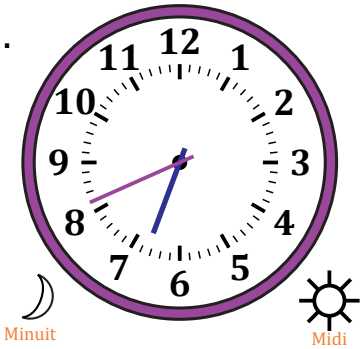

_____

2.
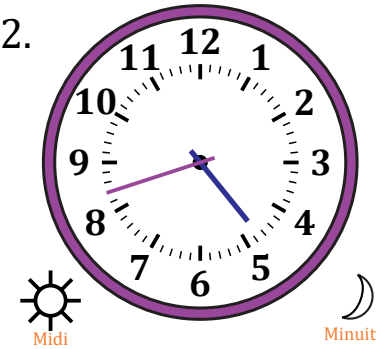

_____

3.
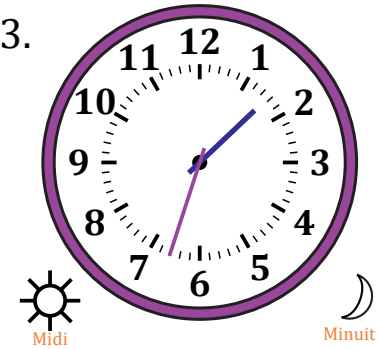

_____

4.
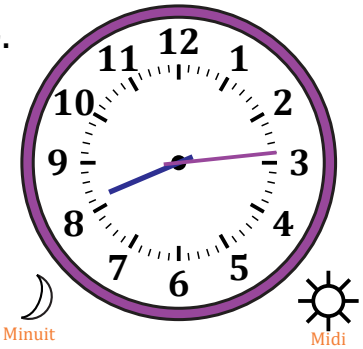

_____

5.
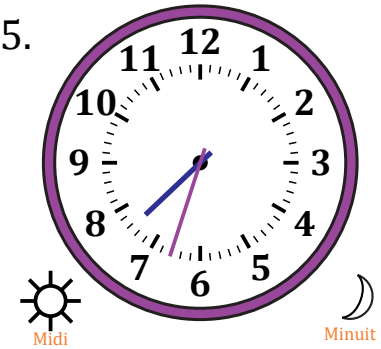

_____

6.
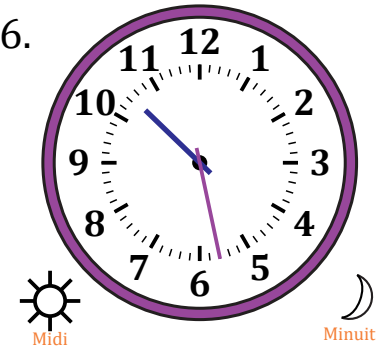

_____

7.
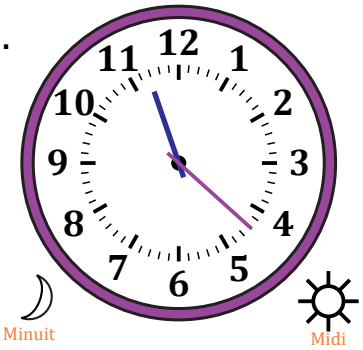

_____

8.
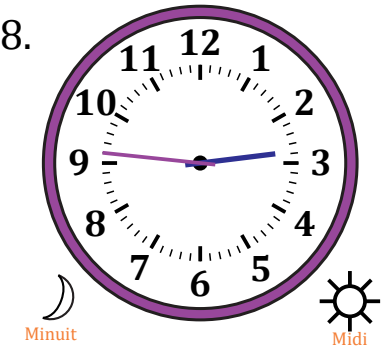

_____

9.
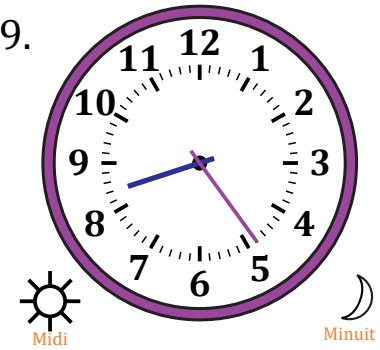

_____

10.
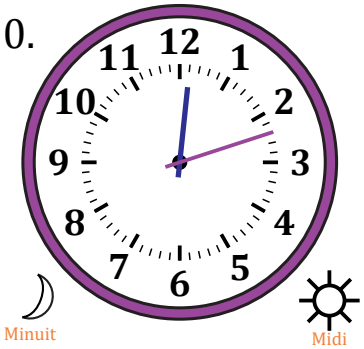

_____

11.
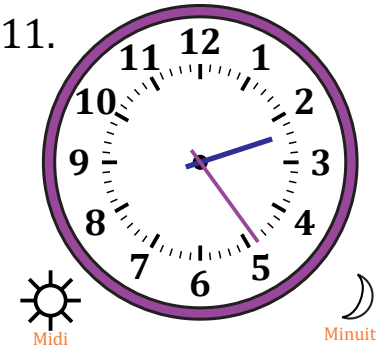

_____

12.
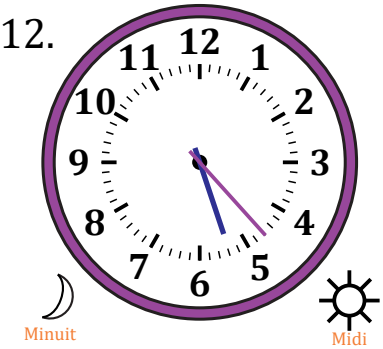

_____

Lecture d'une Horloge Analogique (C) Solutions

Nom: _____ Date: _____

Lisez chaque heure et écrivez-la dans l'espace sous l'horloge.

1. 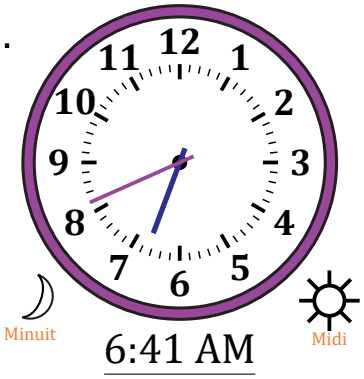

6:41 AM

2. 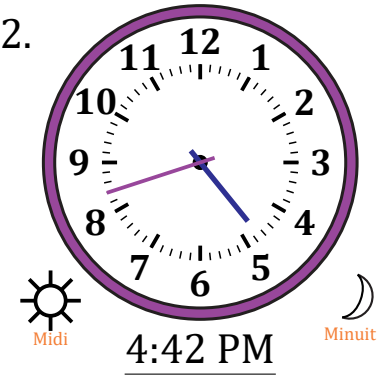

4:42 PM

3. 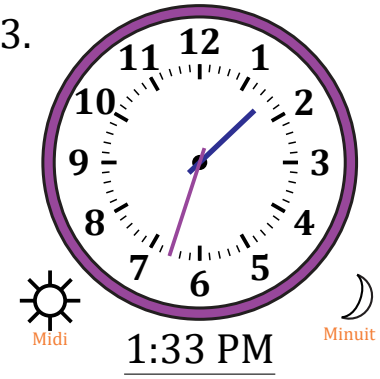

1:33 PM

4. 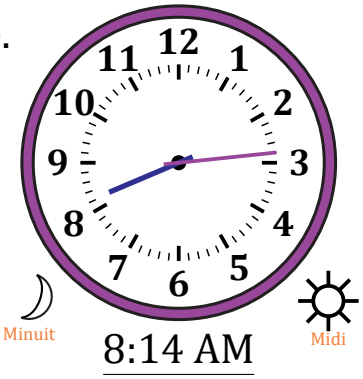

8:14 AM

5. 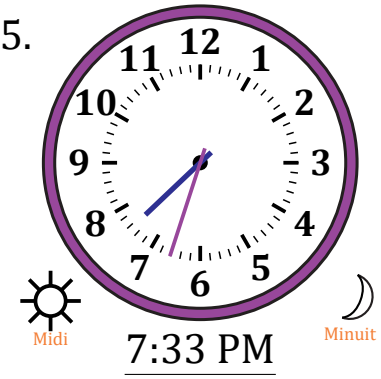

7:33 PM

6. 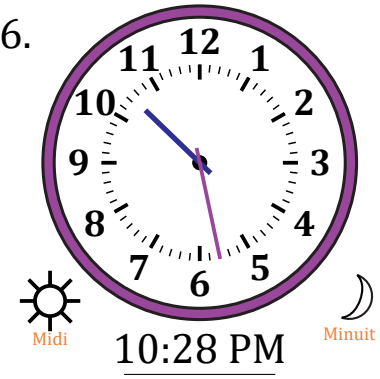

10:28 PM

7. 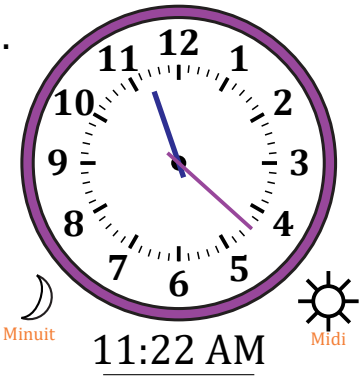

11:22 AM

8. 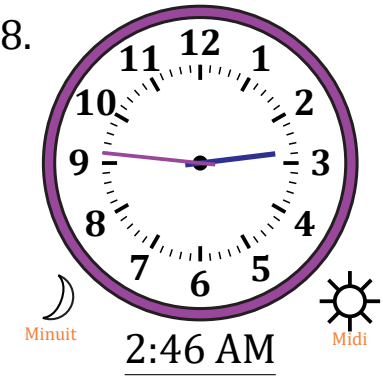

2:46 AM

9. 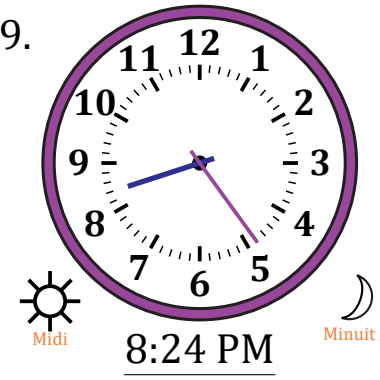

8:24 PM

10. 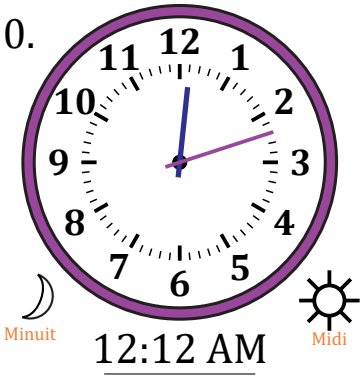

12:12 AM

11. 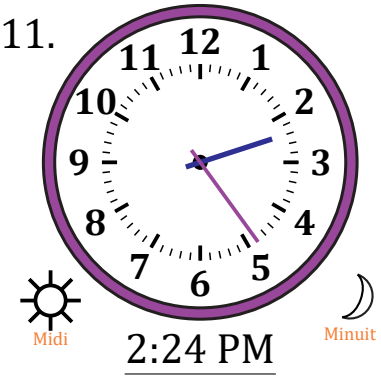

2:24 PM

12. 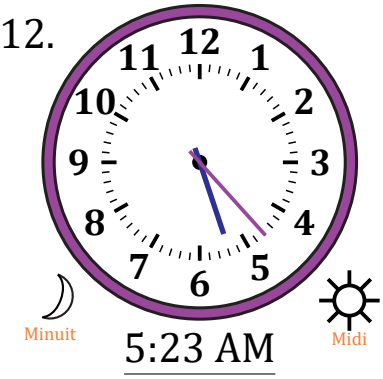

5:23 AM