Lecture d'une Horloge Analogique (B)

Nom: _____ Date: _____

Lisez chaque heure et écrivez-la dans l'espace sous l'horloge.

1.
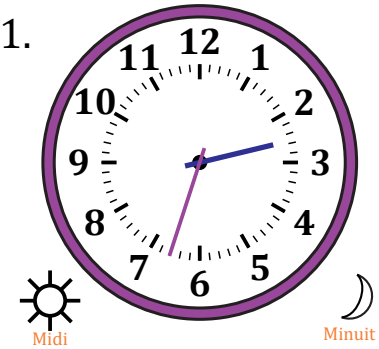

_____

2.
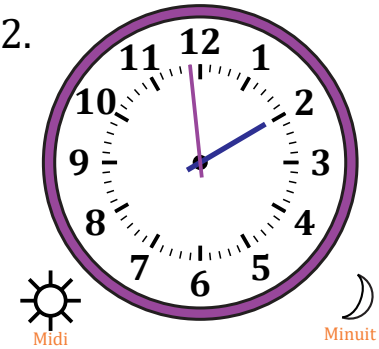

_____

3.
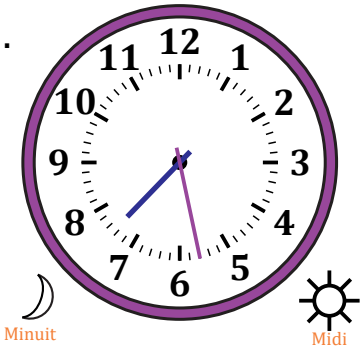

_____

4.
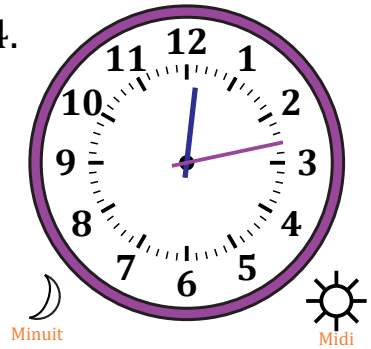

_____

5.
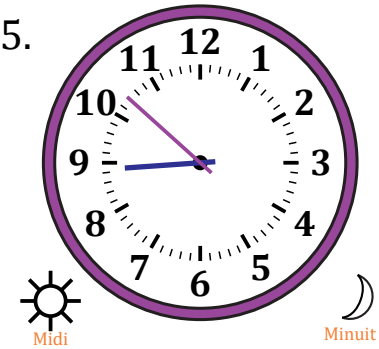

_____

6.
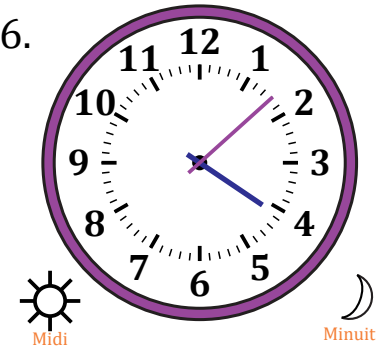

_____

7.
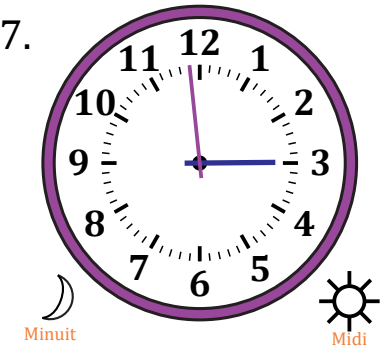

_____

8.
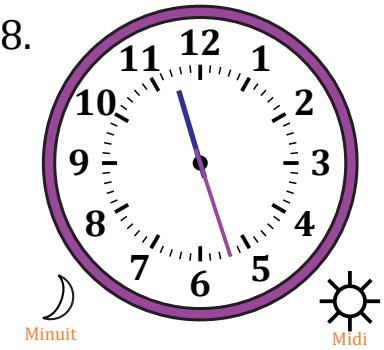

_____

9.
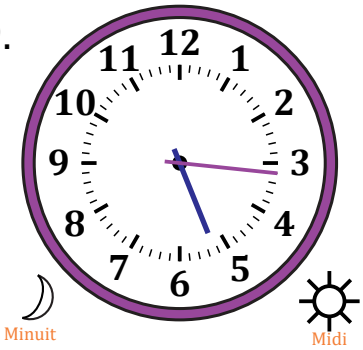

_____

10.
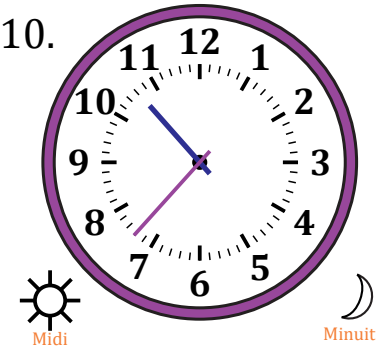

_____

11.
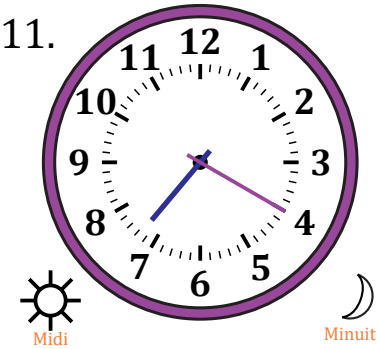

_____

12.
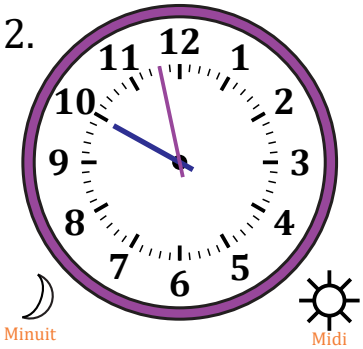

_____

Lecture d'une Horloge Analogique (B) Solutions

Nom: _____ Date: _____

Lisez chaque heure et écrivez-la dans l'espace sous l'horloge.

1. 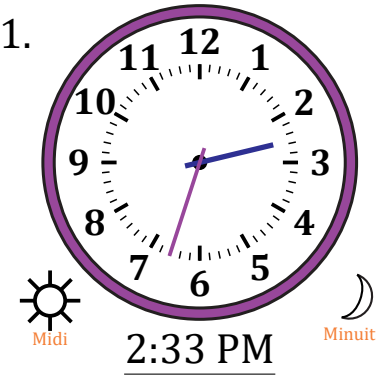

2:33 PM

2. 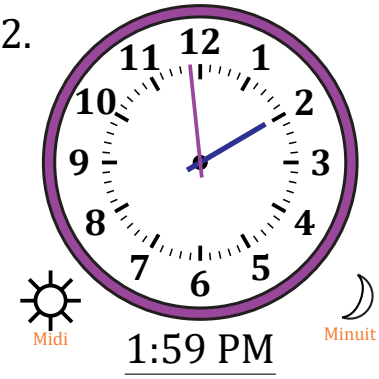

1:59 PM

3. 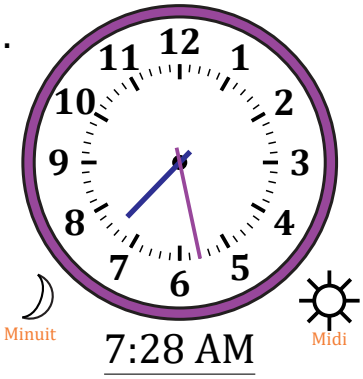

7:28 AM

4. 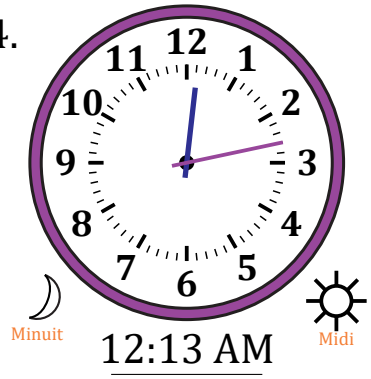

12:13 AM

5. 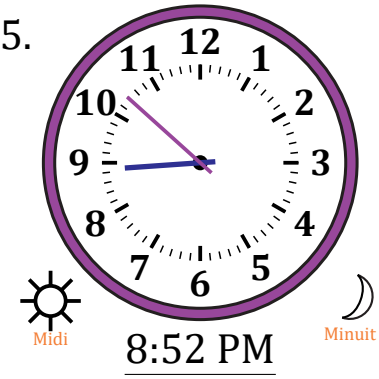

8:52 PM

6. 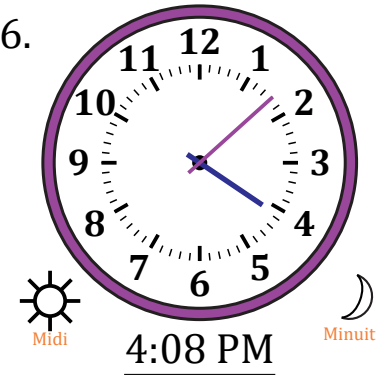

4:08 PM

7. 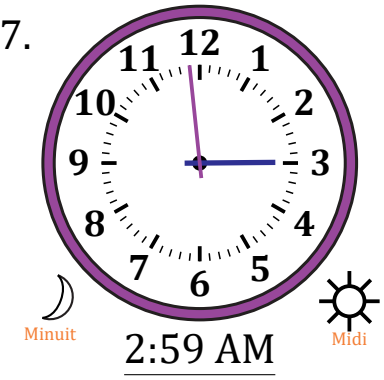

2:59 AM

8. 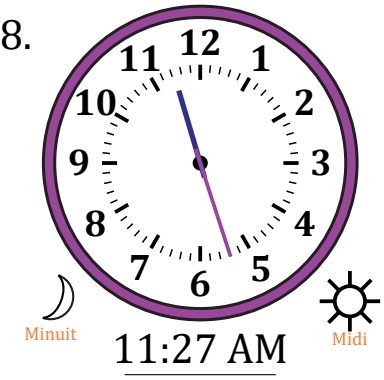

11:27 AM

9. 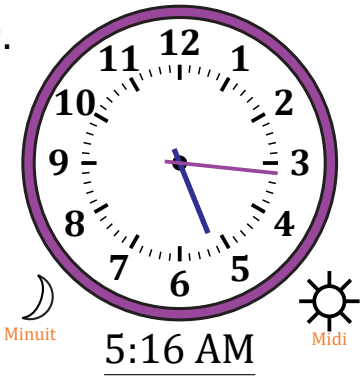

5:16 AM

10. 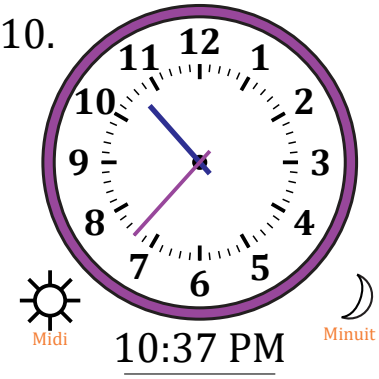

10:37 PM

11. 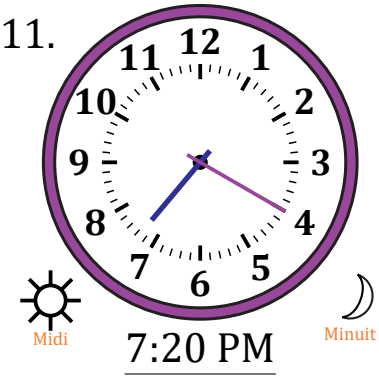

7:20 PM

12. 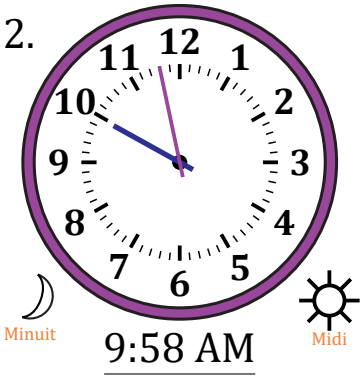

9:58 AM