Lecture d'une Horloge Analogique (E)

Nom: _____ Date: _____

Lisez chaque heure et écrivez-la dans l'espace sous l'horloge.

1.

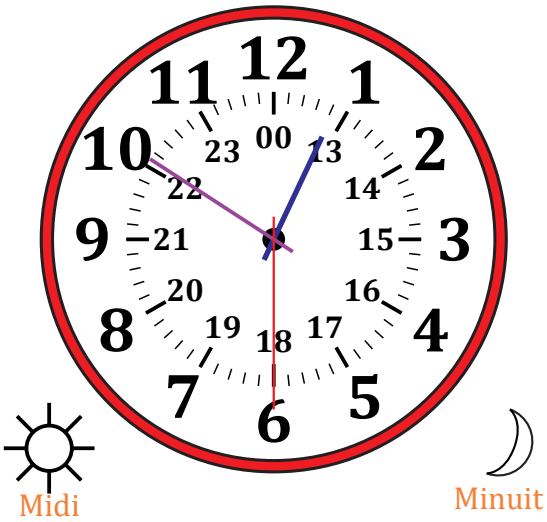

_____

2.

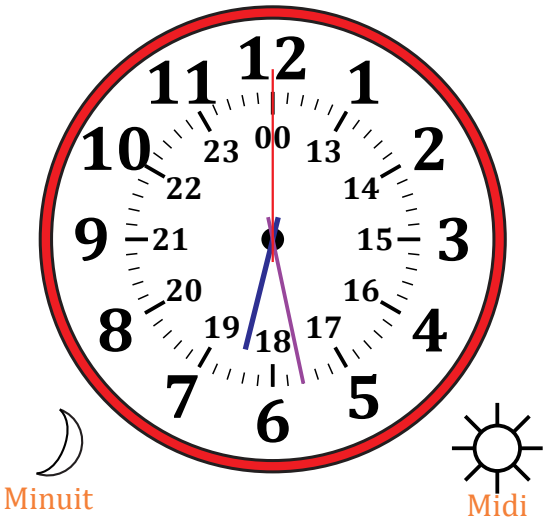

_____

3.

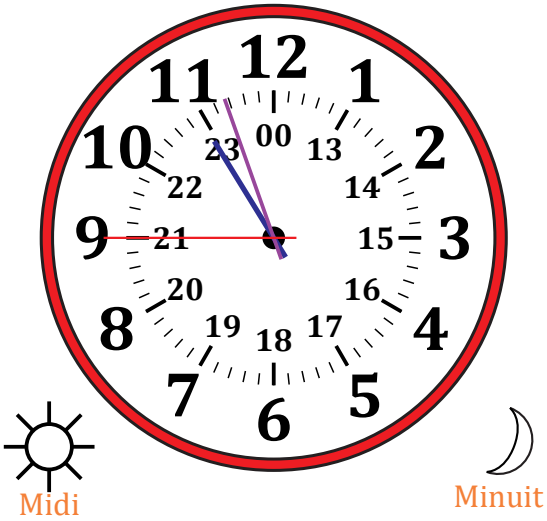

_____

4.

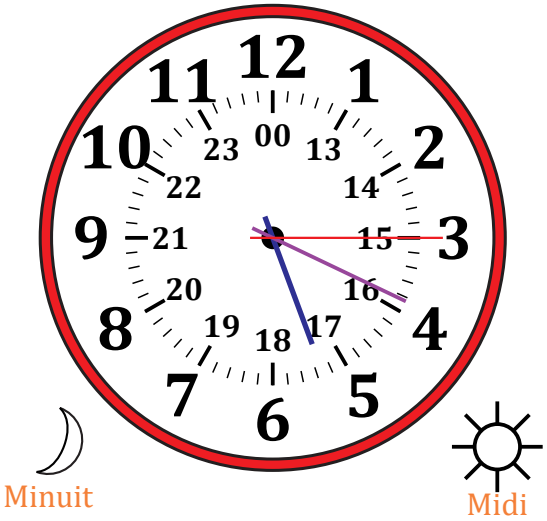

_____

Lecture d'une Horloge Analogique (E) Solutions

Nom: _____ Date: _____

Lisez chaque heure et écrivez-la dans l'espace sous l'horloge.

1.

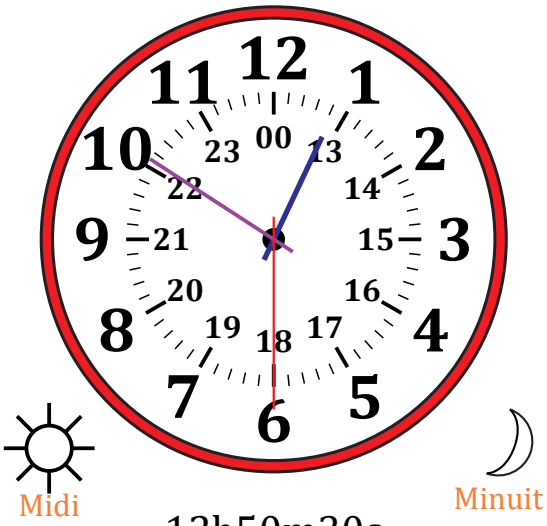

12h50m30s

2.

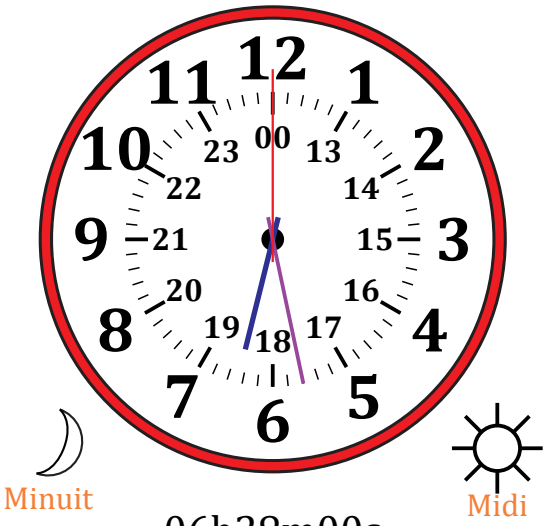

06h28m00s

3.

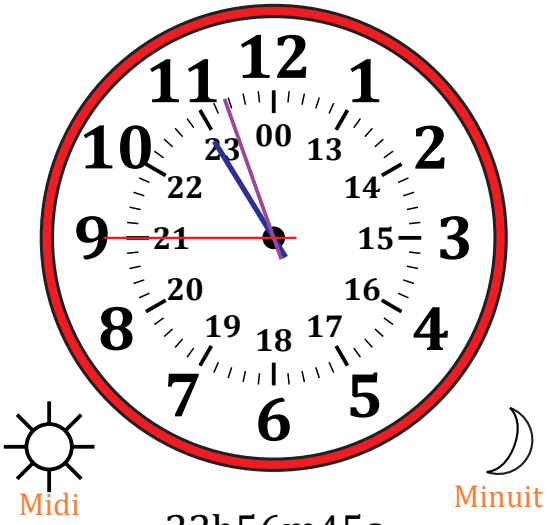

22h56m45s

4.

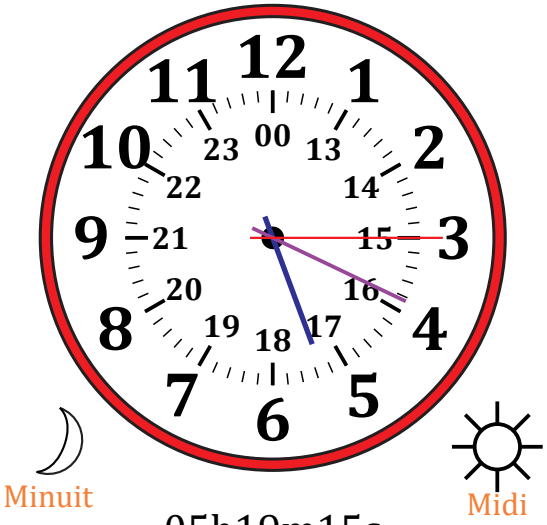

05h19m15s