Lecture d'une Horloge Analogique (A)

Nom: _____ Date: _____

Lisez chaque heure et écrivez-la dans l'espace sous l'horloge.

1.

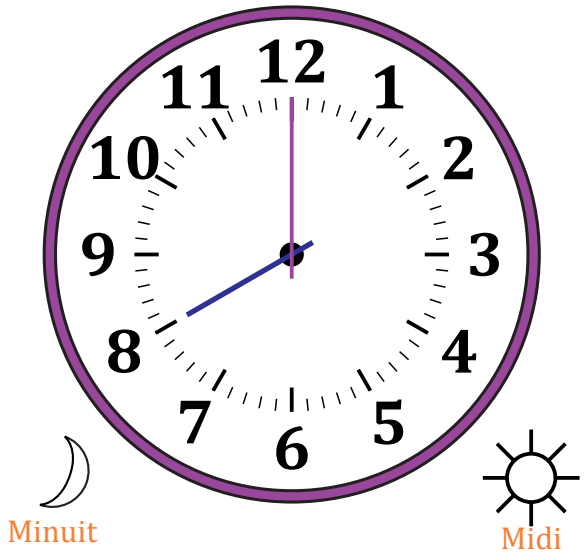

_____

2.

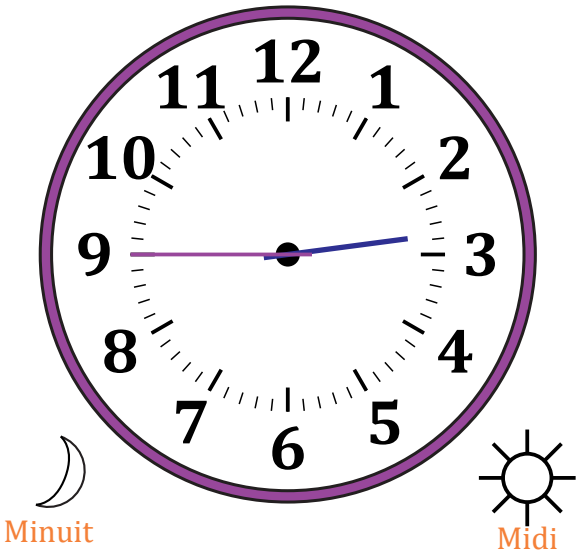

_____

3.

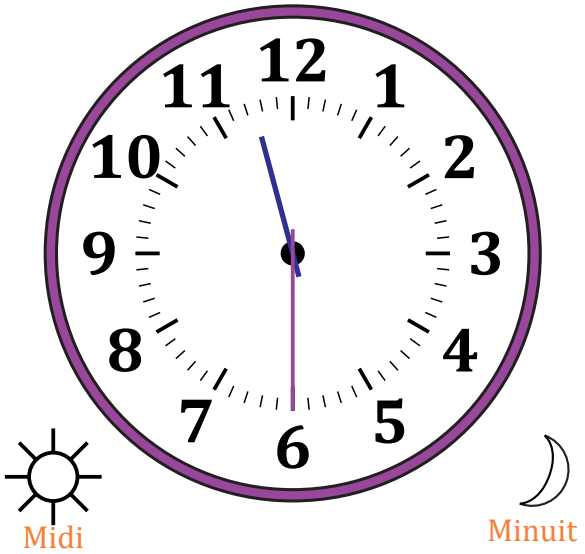

_____

4.

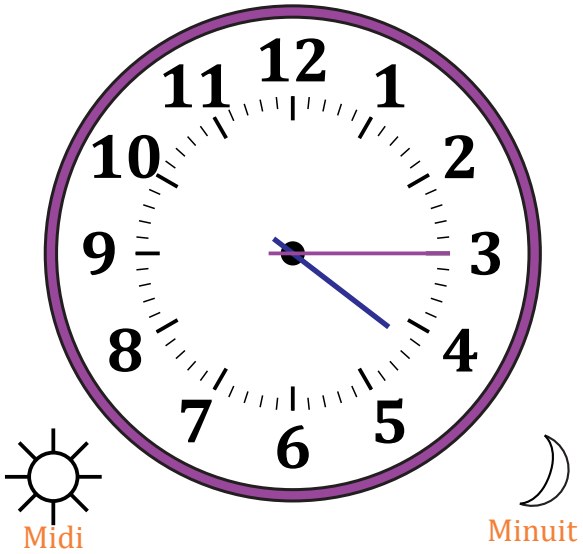

_____

Lecture d'une Horloge Analogique (A) Solutions

Nom: _____ Date: _____

Lisez chaque heure et écrivez-la dans l'espace sous l'horloge.

1.

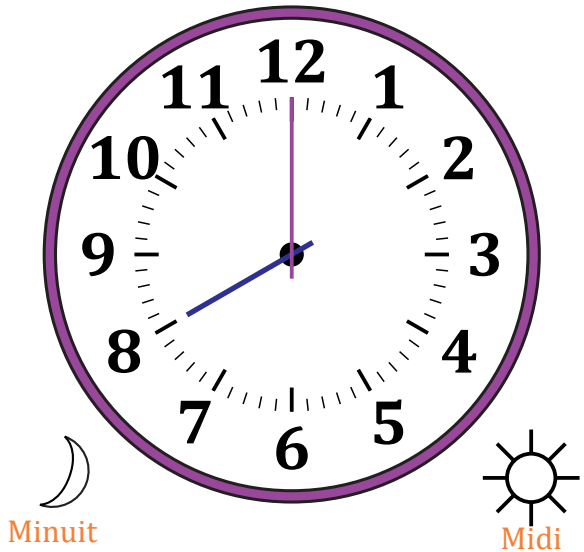

8:00 AM

2.

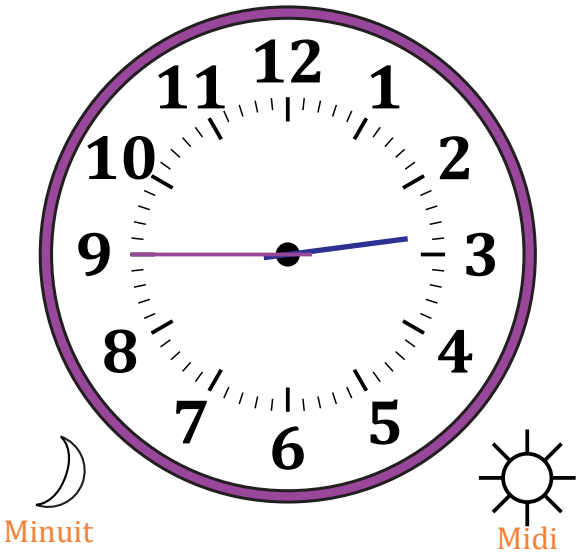

2:45 AM

3.

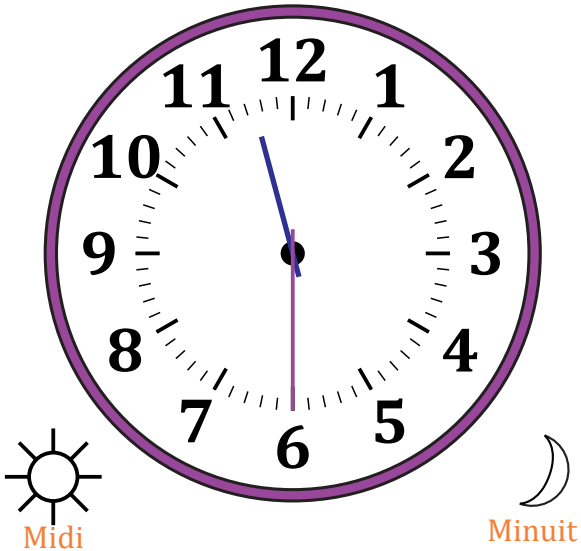

11:30 PM

4.

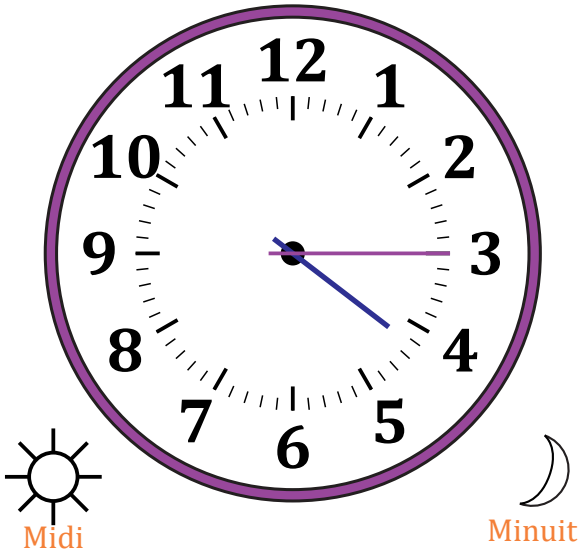

4:15 PM

Lecture d'une Horloge Analogique (B)

Nom: _____ Date: _____

Lisez chaque heure et écrivez-la dans l'espace sous l'horloge.

1.

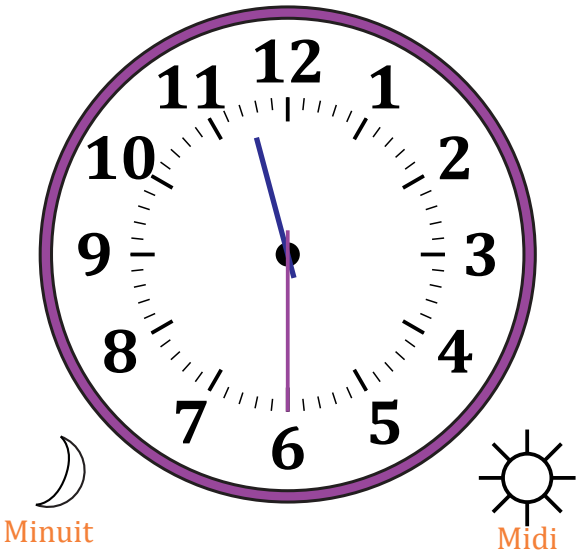

_____

2.

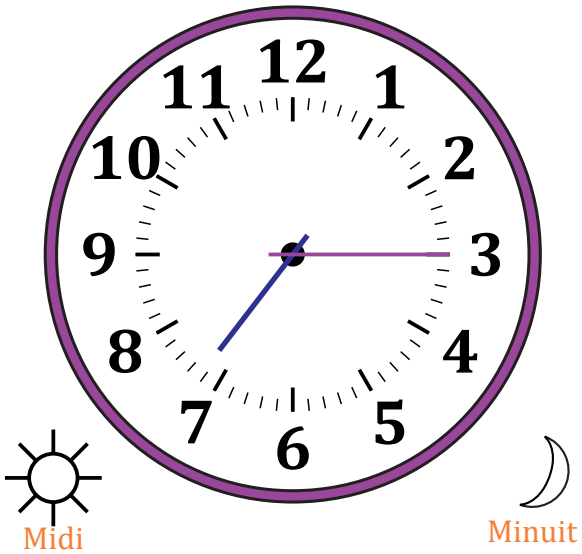

_____

3.

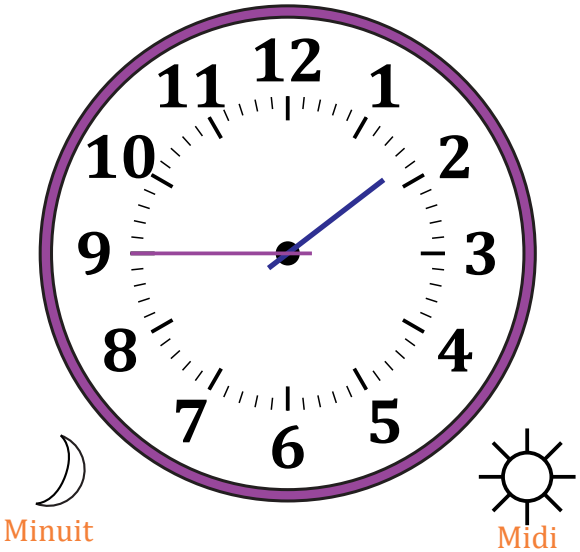

_____

4.

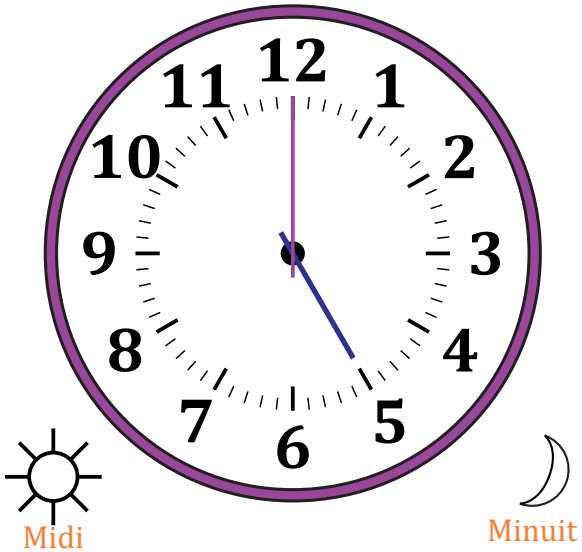

_____

Lecture d'une Horloge Analogique (B) Solutions

Nom: _____ Date: _____

Lisez chaque heure et écrivez-la dans l'espace sous l'horloge.

1.

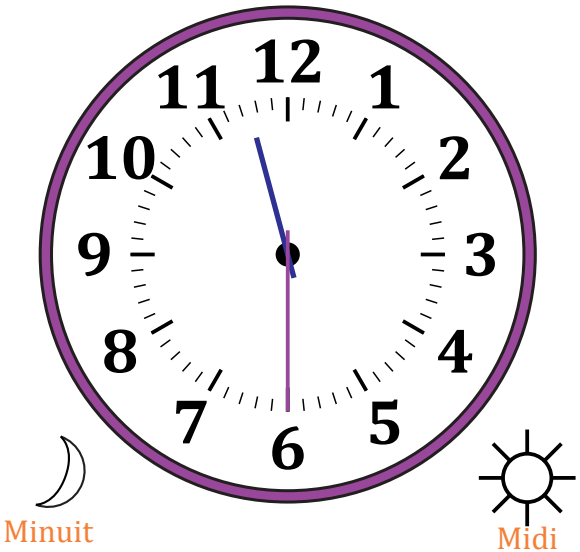

11:30 AM

2.

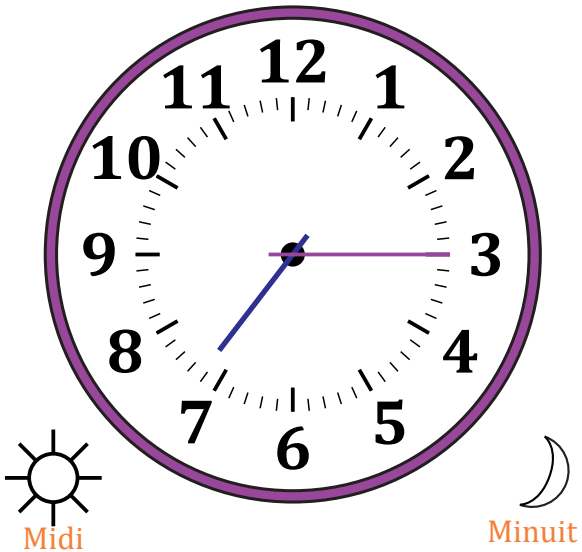

7:15 PM

3.

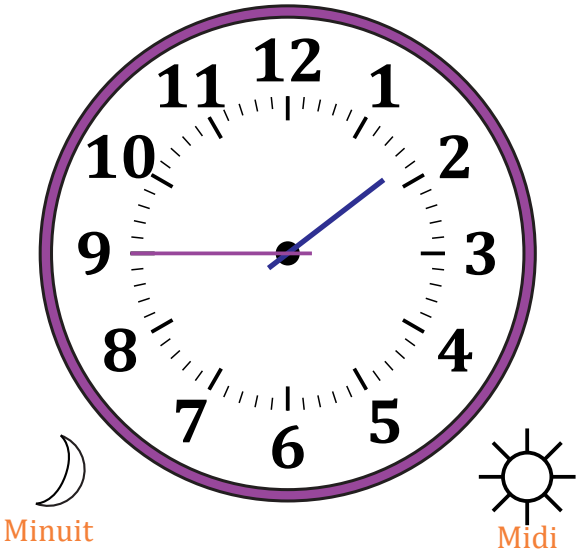

1:45 AM

4.

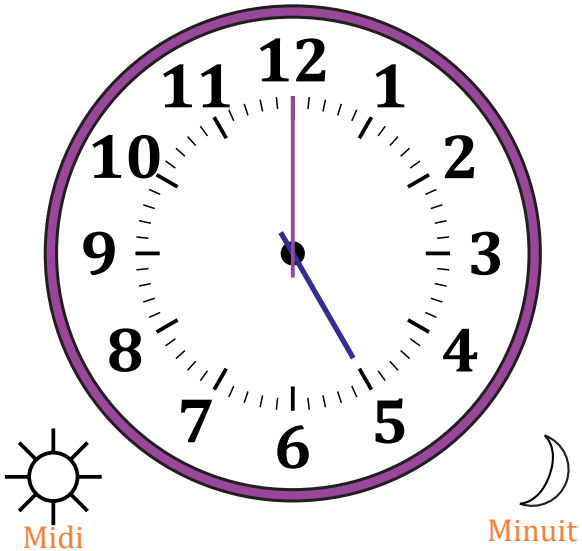

5:00 PM

Lecture d'une Horloge Analogique (C)

Nom: _____ Date: _____

Lisez chaque heure et écrivez-la dans l'espace sous l'horloge.

1.

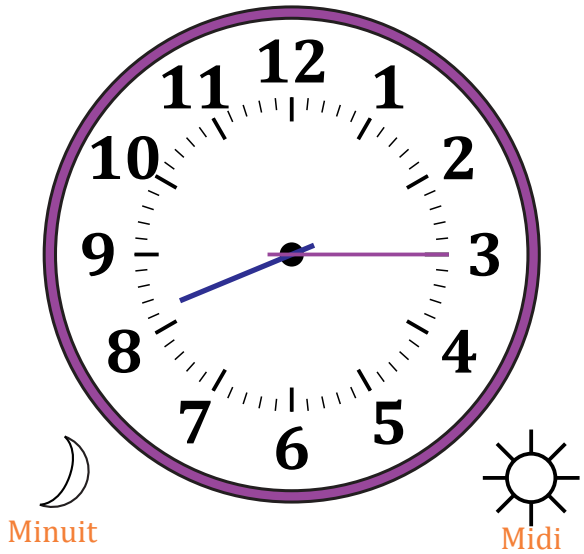

_____

2.

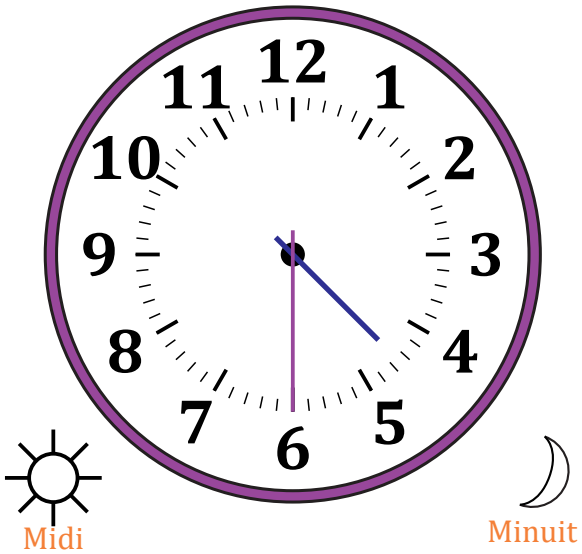

_____

3.

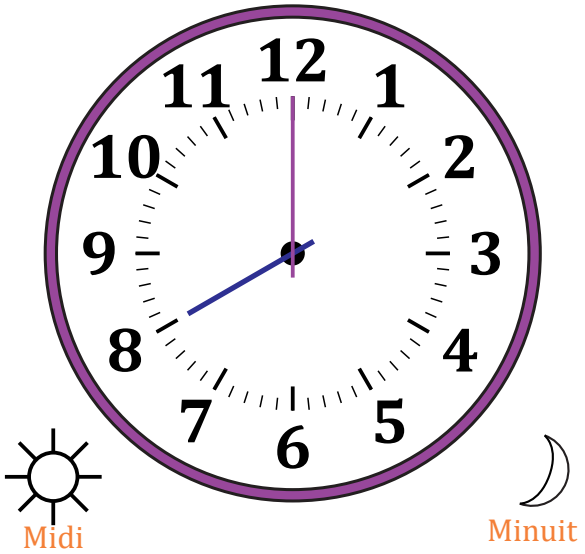

_____

4.

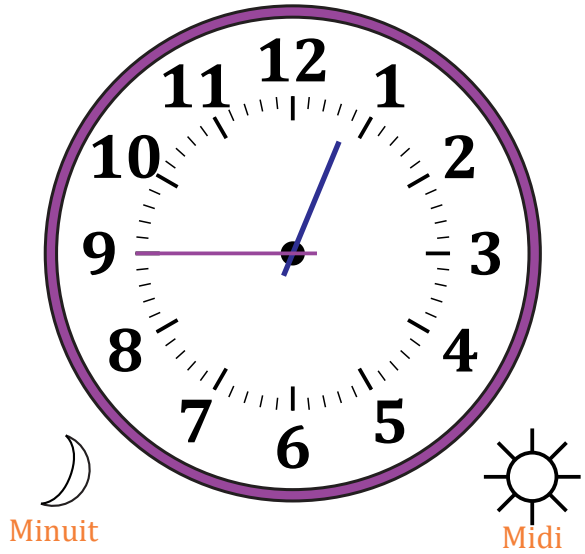

_____

Lecture d'une Horloge Analogique (C) Solutions

Nom: _____ Date: _____

Lisez chaque heure et écrivez-la dans l'espace sous l'horloge.

1.

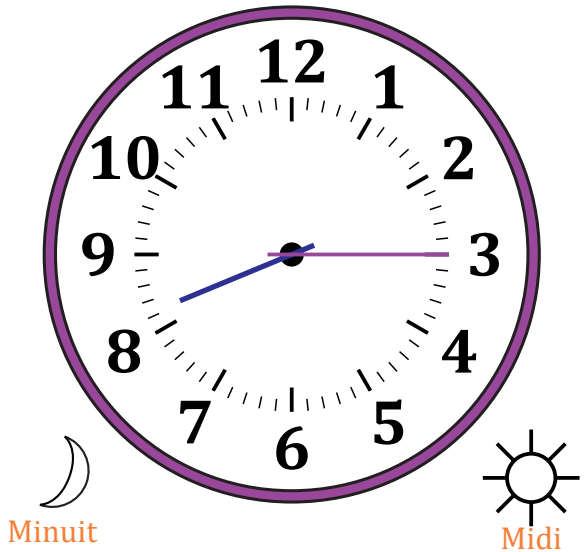

8:15 AM

2.

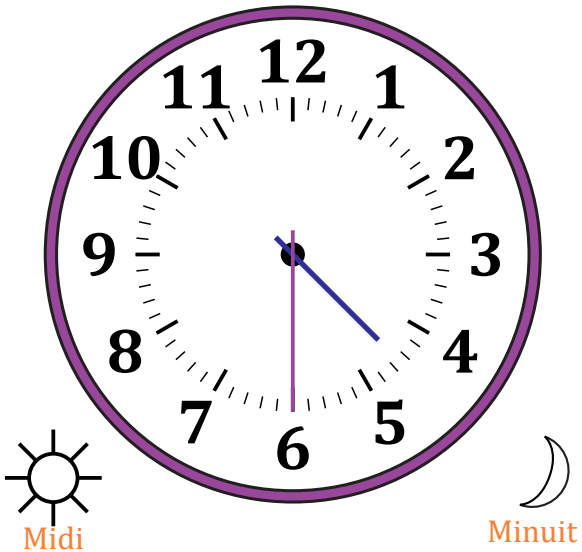

4:30 PM

3.

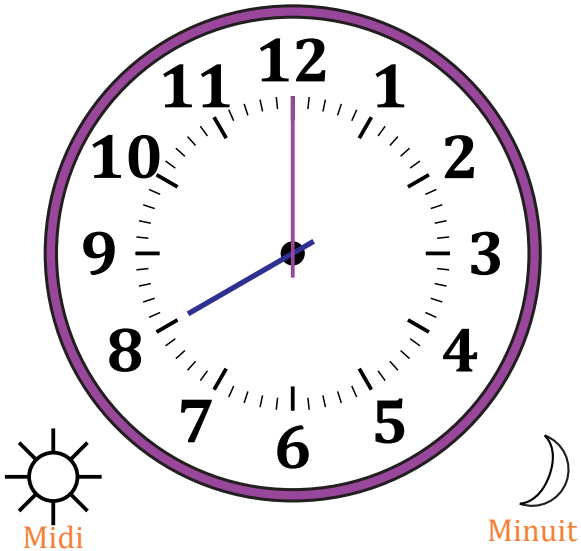

8:00 PM

4.

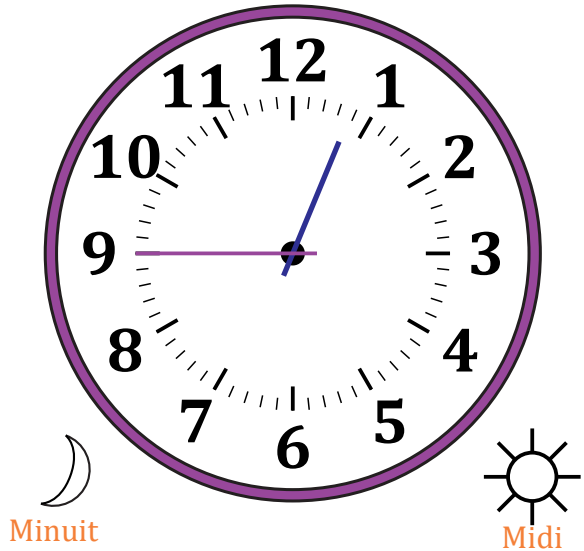

12:45 AM

Lecture d'une Horloge Analogique (D)

Nom: _____ Date: _____

Lisez chaque heure et écrivez-la dans l'espace sous l'horloge.

1.

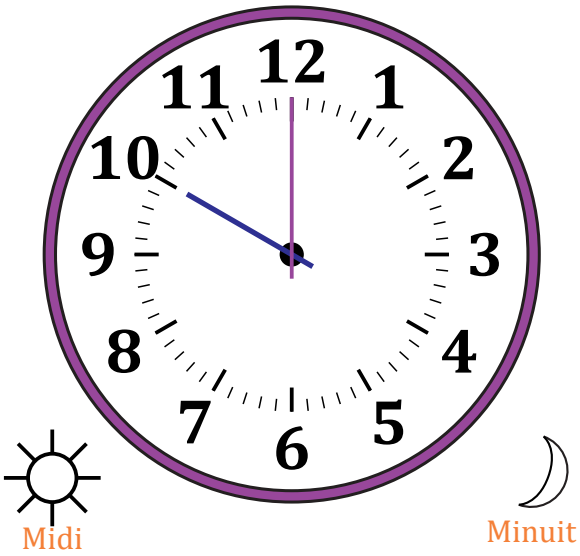

_____

2.

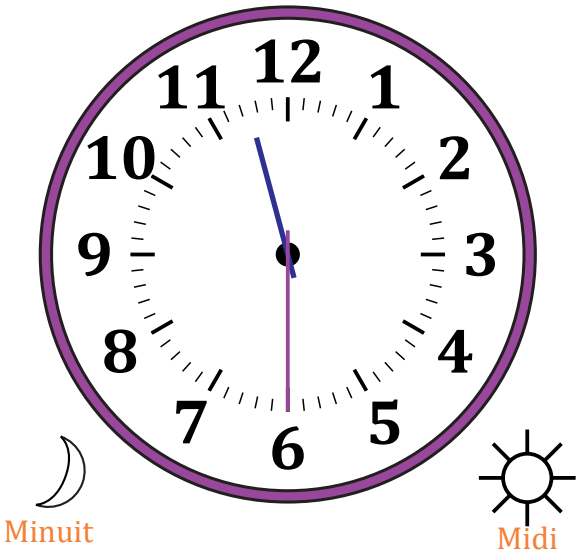

_____

3.

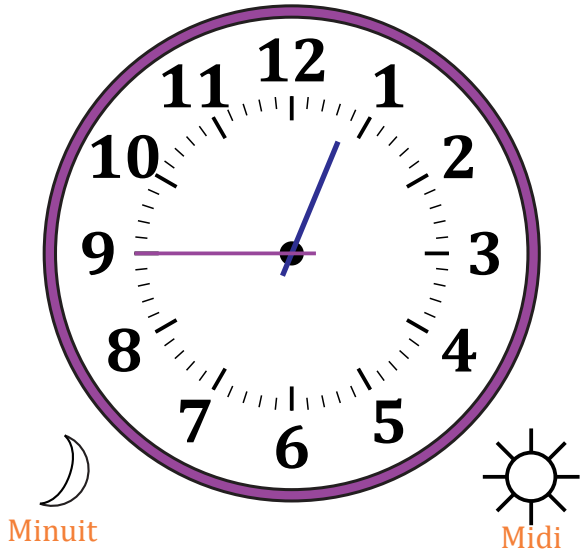

_____

4.

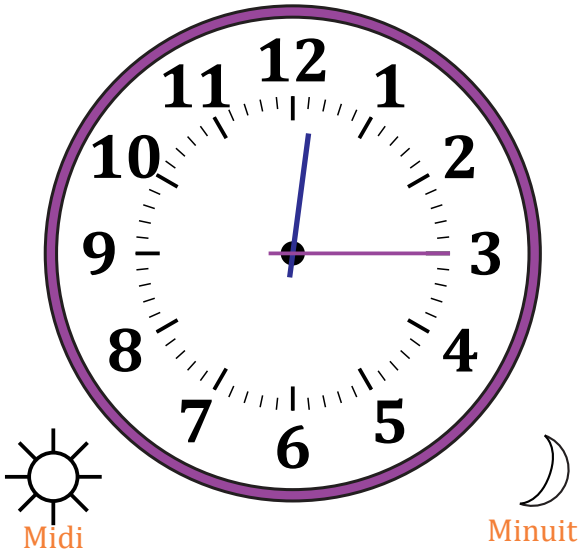

_____

Lecture d'une Horloge Analogique (D) Solutions

Nom: _____ Date: _____

Lisez chaque heure et écrivez-la dans l'espace sous l'horloge.

1.

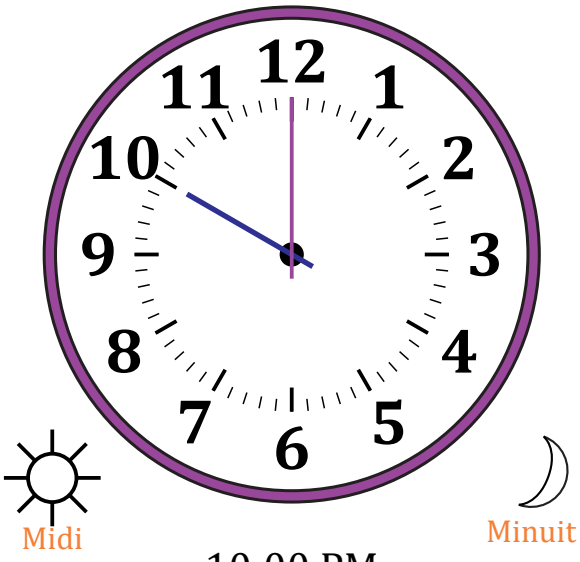

10:00 PM

2.

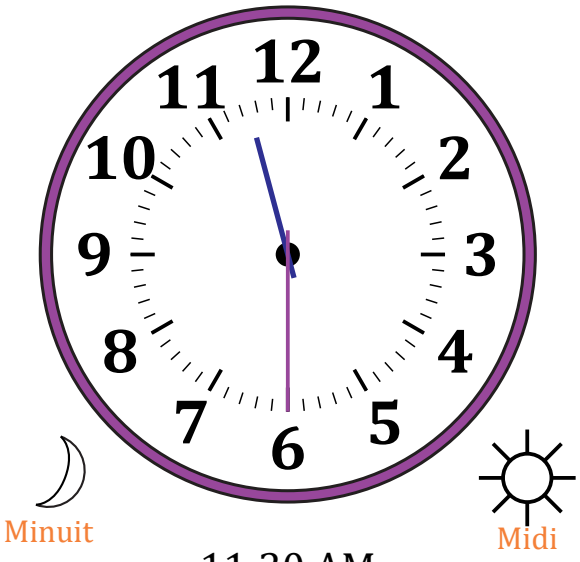

11:30 AM

3.

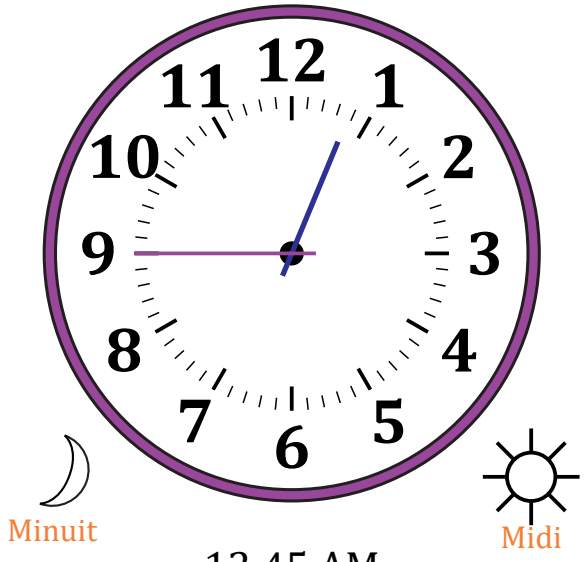

12:45 AM

4.

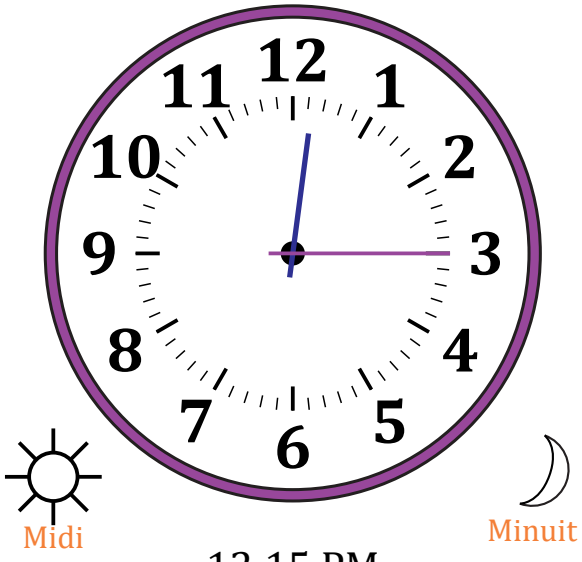

12:15 PM

Lecture d'une Horloge Analogique (E)

Nom: _____ Date: _____

Lisez chaque heure et écrivez-la dans l'espace sous l'horloge.

1.

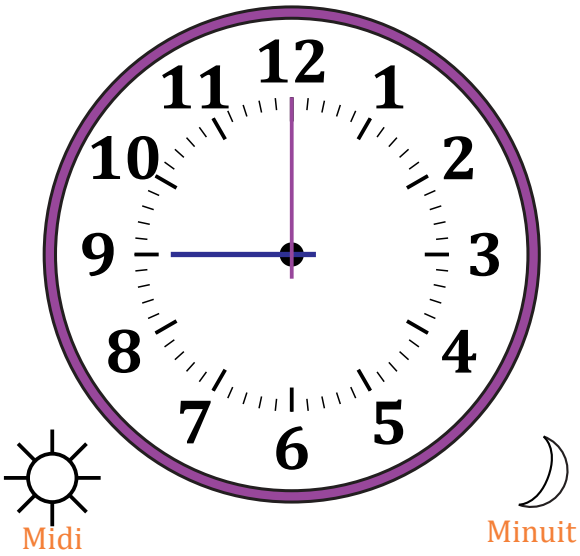

_____

2.

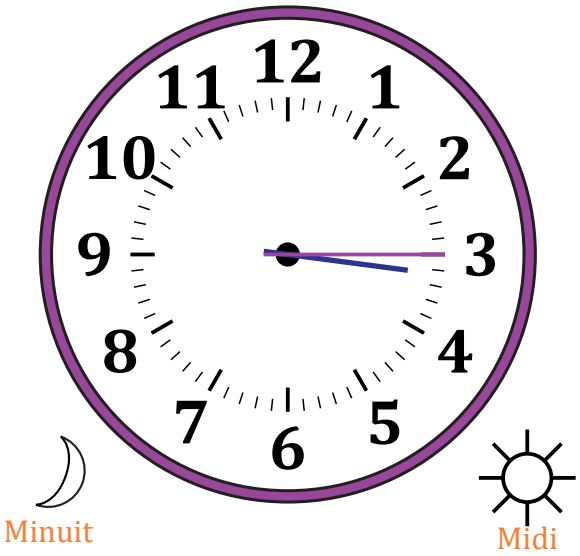

_____

3.

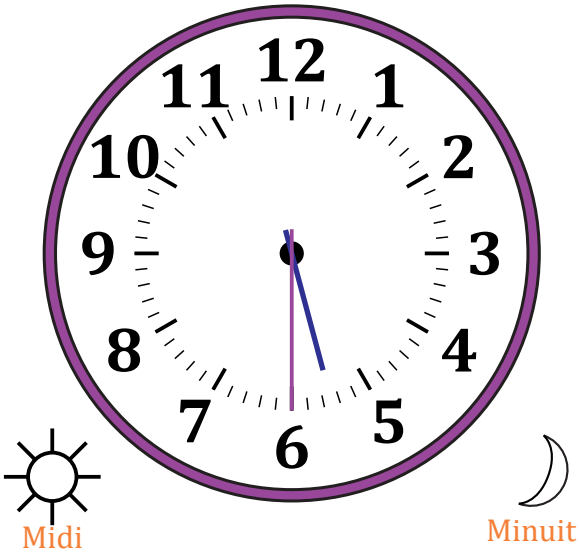

_____

4.

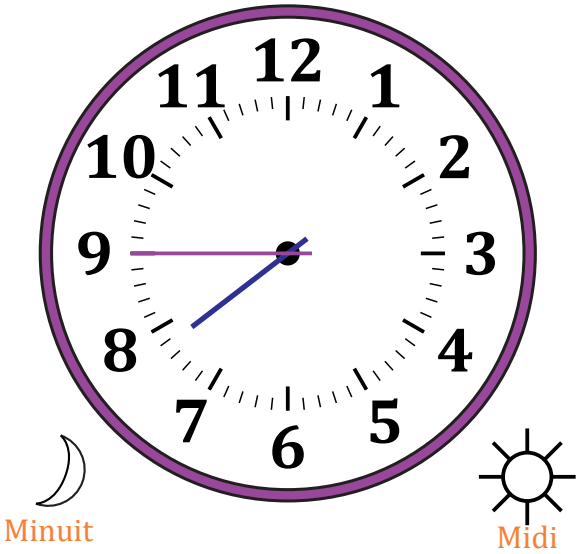

_____

Lecture d'une Horloge Analogique (E) Solutions

Nom: _____ Date: _____

Lisez chaque heure et écrivez-la dans l'espace sous l'horloge.

1.

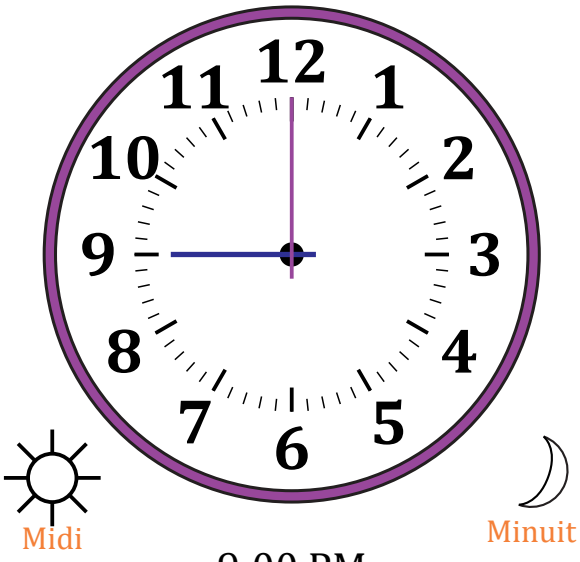

9:00 PM

2.

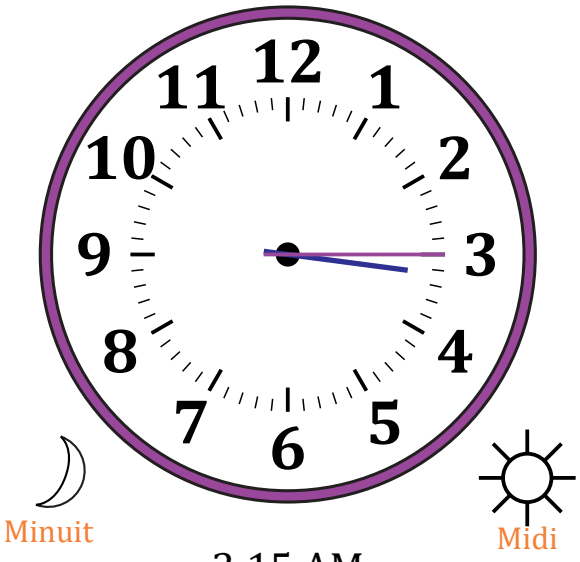

3:15 AM

3.

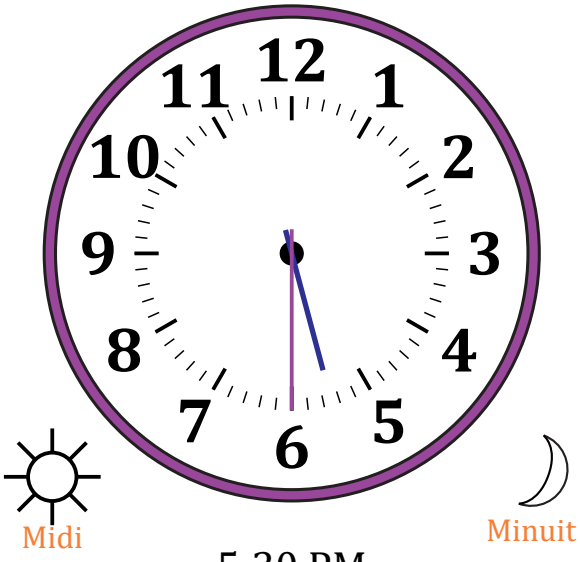

5:30 PM

4.

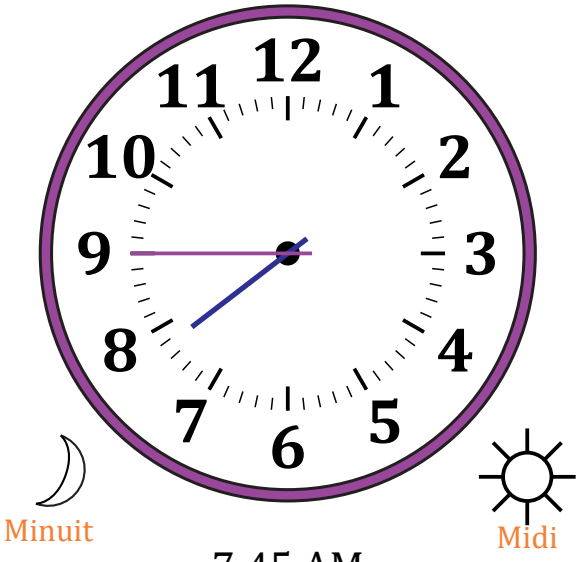

7:45 AM

Lecture d'une Horloge Analogique (F)

Nom: _____ Date: _____

Lisez chaque heure et écrivez-la dans l'espace sous l'horloge.

1.

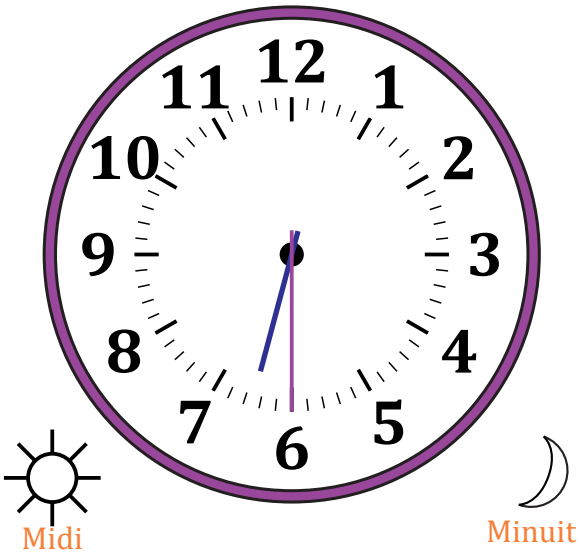

_____

2.

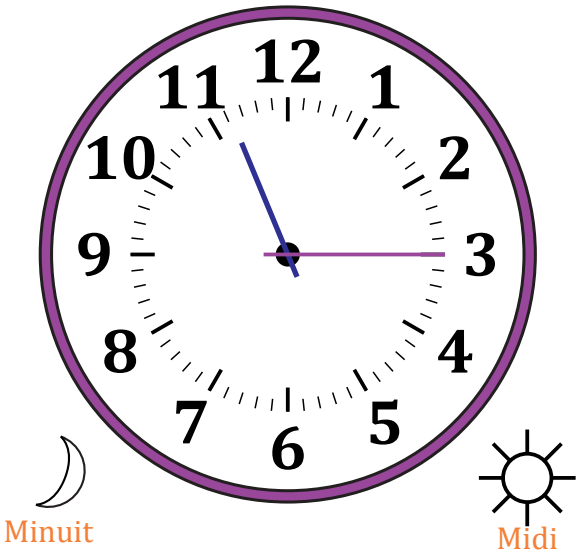

_____

3.

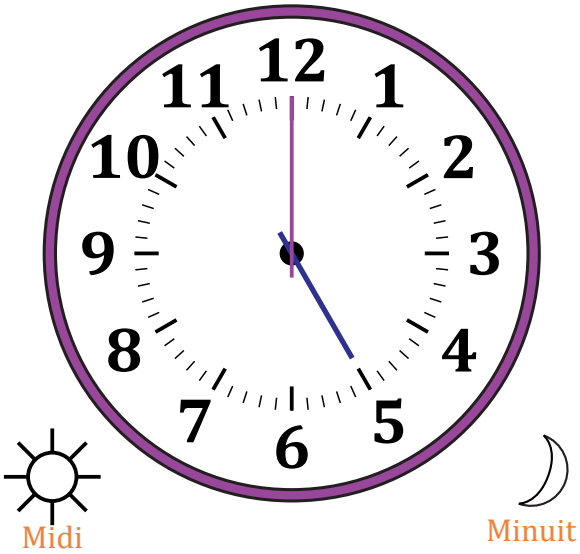

_____

4.

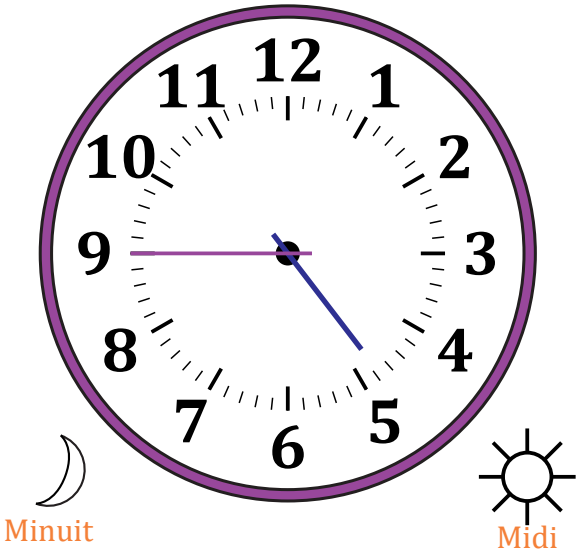

_____

Lecture d'une Horloge Analogique (F) Solutions

Nom: _____ Date: _____

Lisez chaque heure et écrivez-la dans l'espace sous l'horloge.

1.

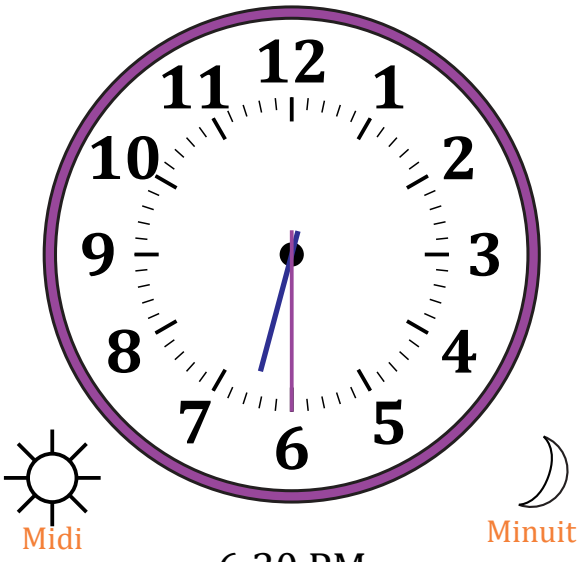

6:30 PM

2.

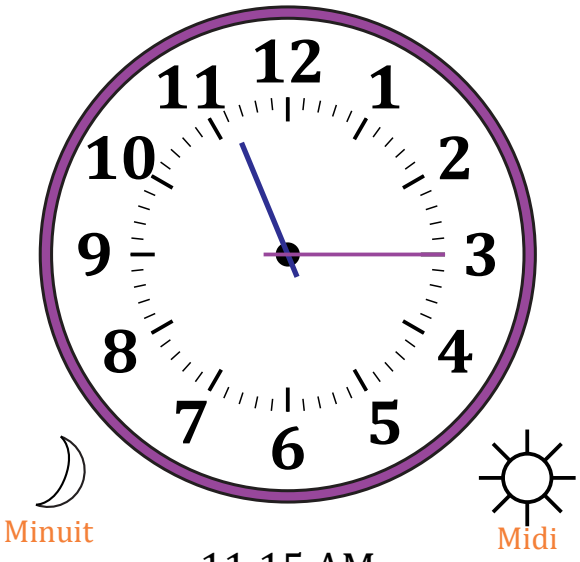

11:15 AM

3.

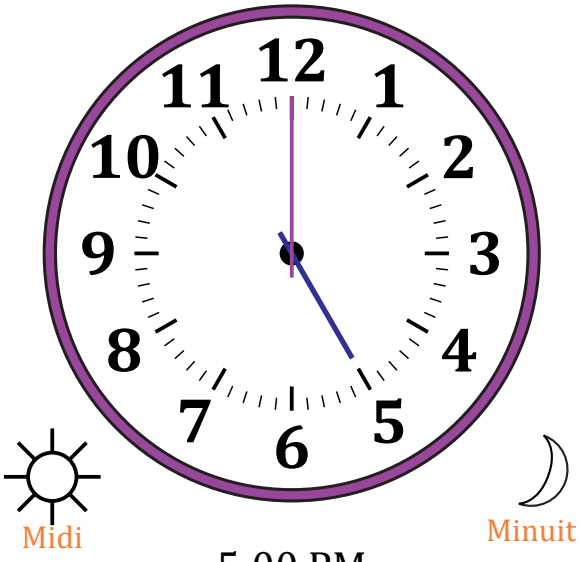

5:00 PM

4.

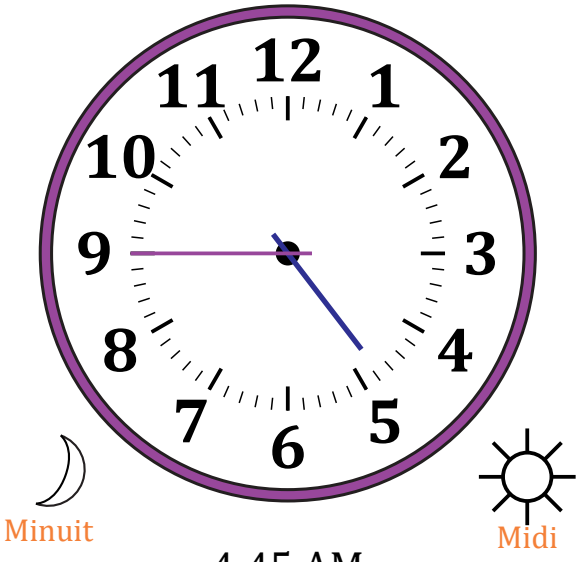

4:45 AM

Lecture d'une Horloge Analogique (G)

Nom: _____ Date: _____

Lisez chaque heure et écrivez-la dans l'espace sous l'horloge.

1.

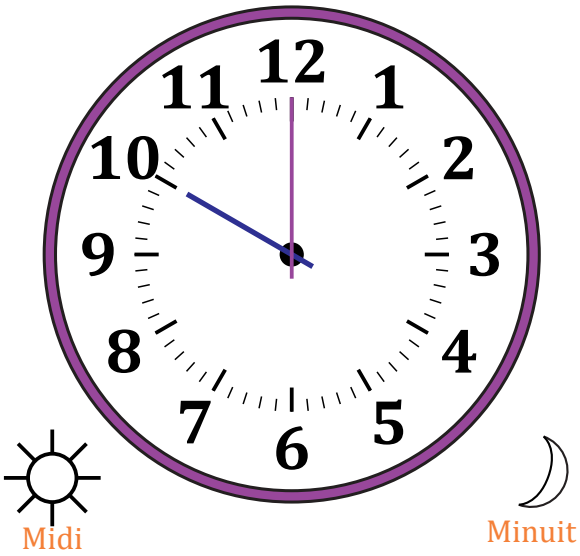

_____

2.

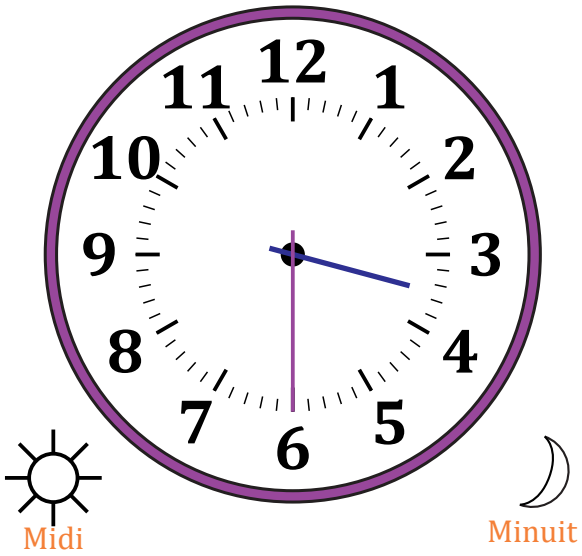

_____

3.

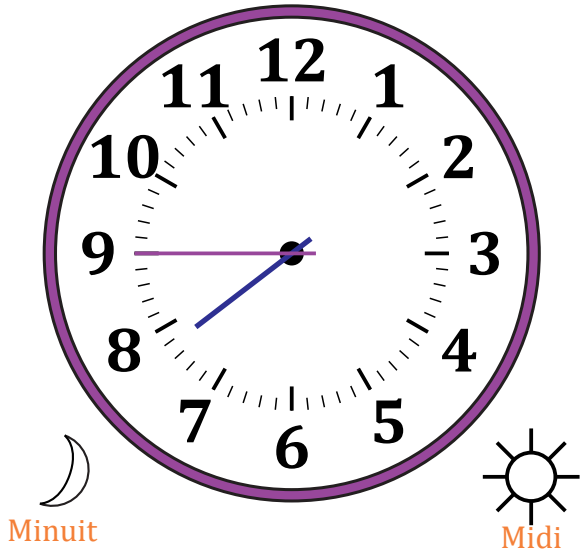

_____

4.

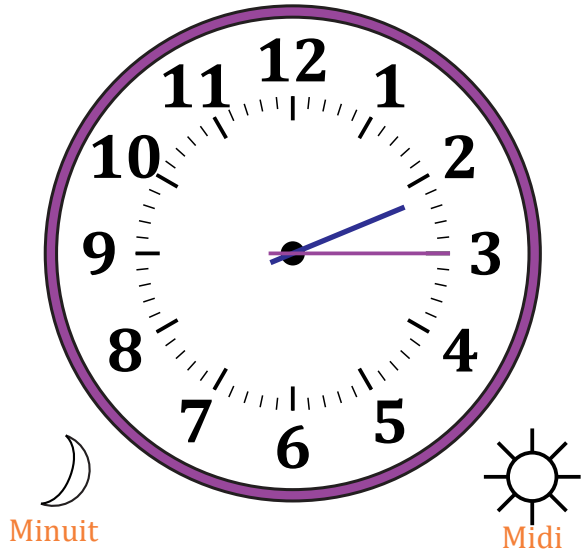

_____

Lecture d'une Horloge Analogique (G) Solutions

Nom: _____ Date: _____

Lisez chaque heure et écrivez-la dans l'espace sous l'horloge.

1.

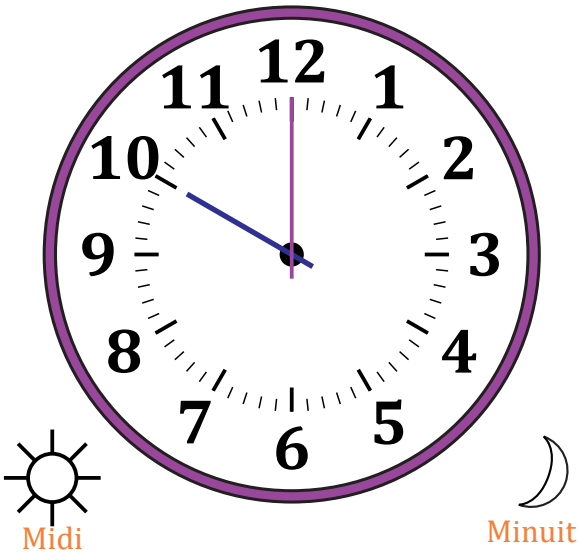

10:00 PM

2.

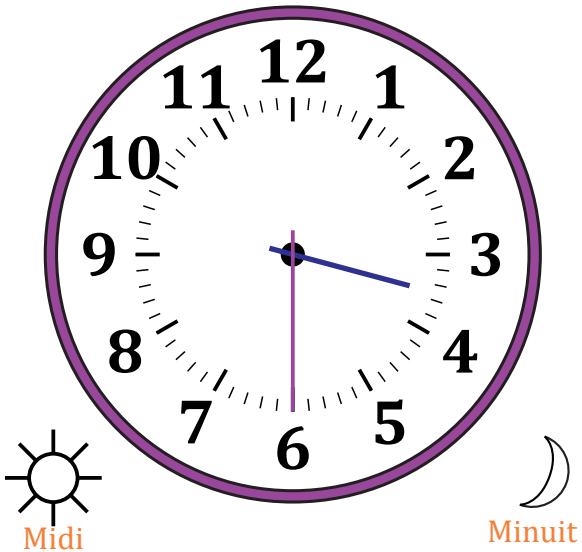

3:30 PM

3.

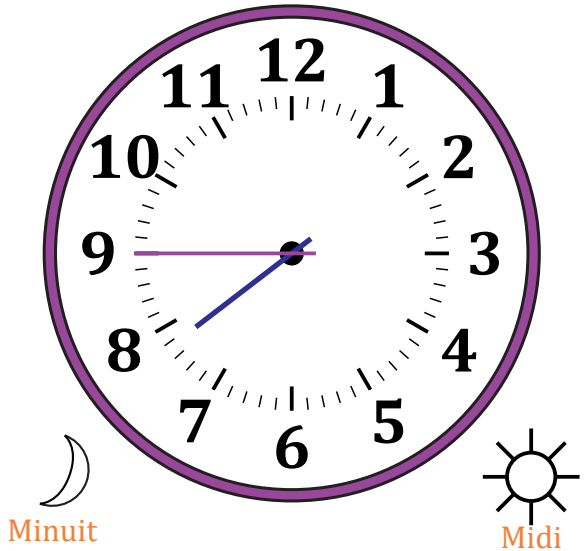

7:45 AM

4.

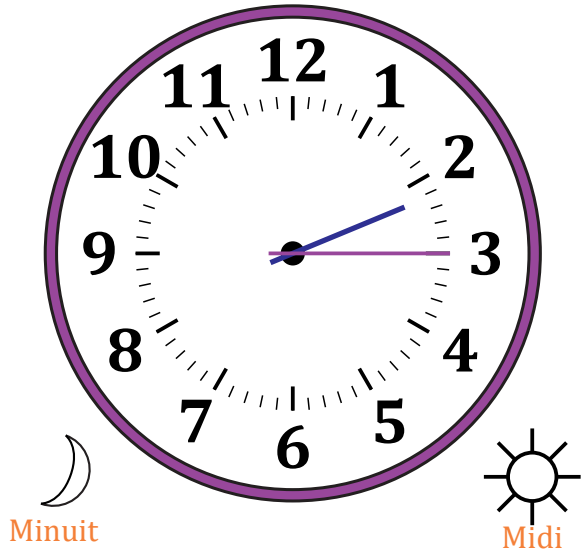

2:15 AM

Lecture d'une Horloge Analogique (H)

Nom: _____ Date: _____

Lisez chaque heure et écrivez-la dans l'espace sous l'horloge.

1.

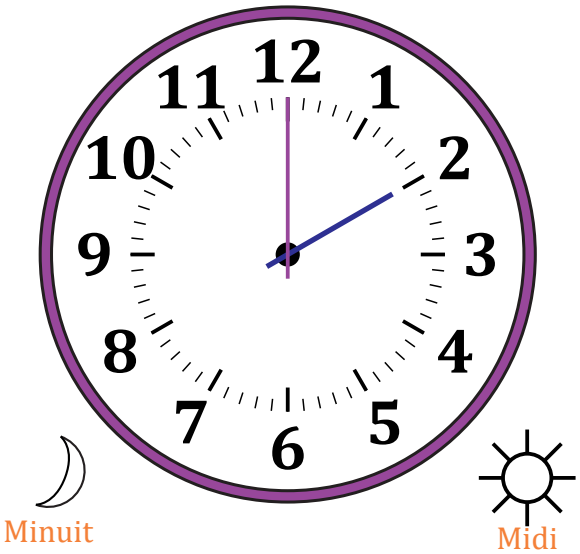

_____

2.

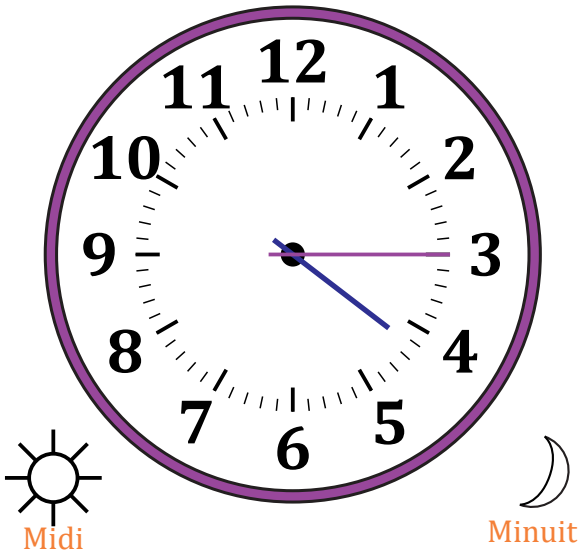

_____

3.

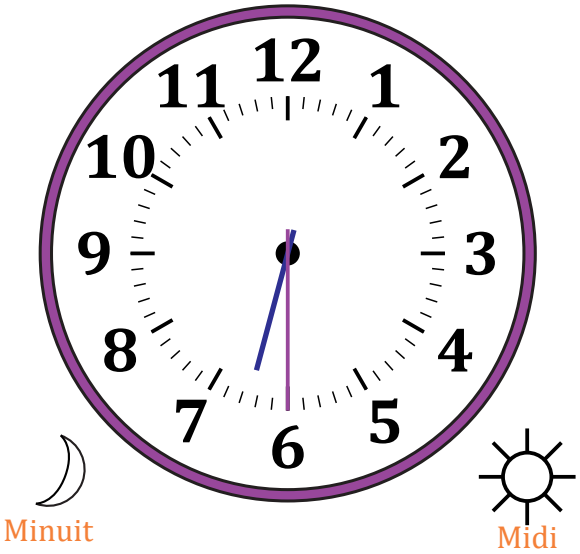

_____

4.

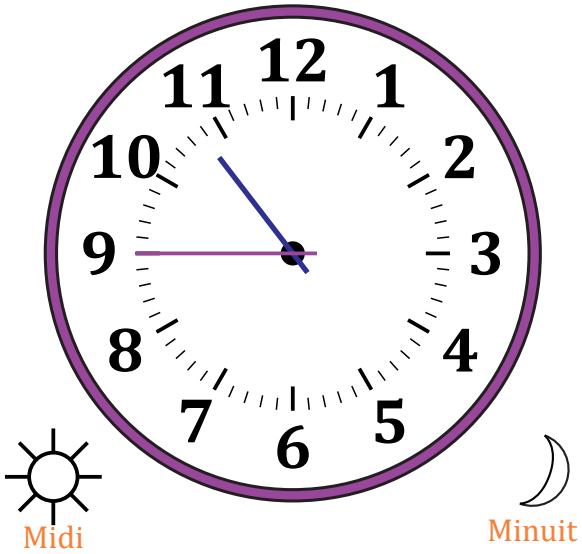

_____

Lecture d'une Horloge Analogique (H) Solutions

Nom: _____ Date: _____

Lisez chaque heure et écrivez-la dans l'espace sous l'horloge.

1.

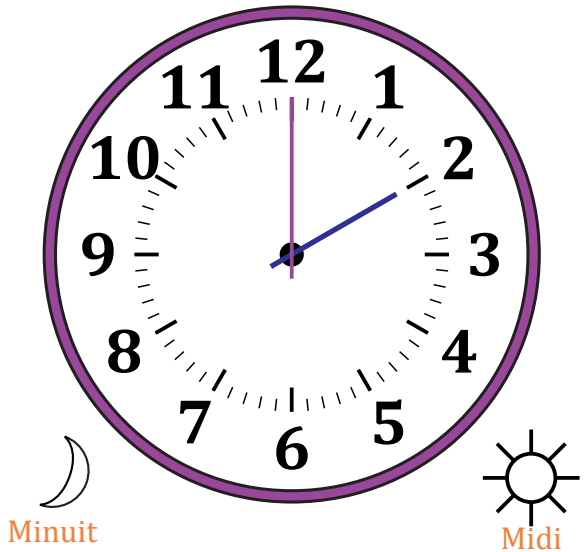

2:00 AM

2.

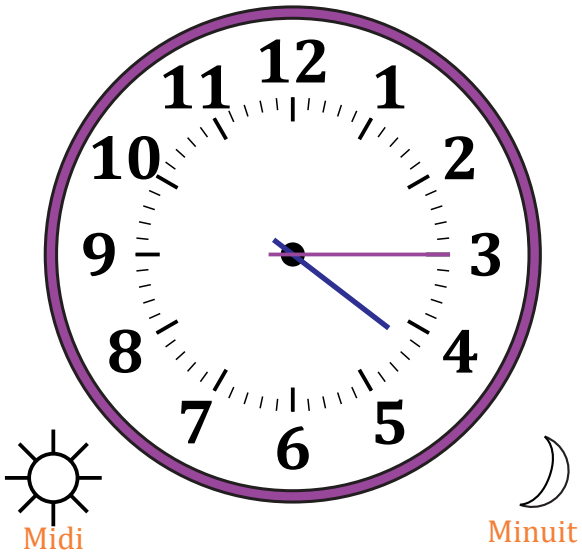

4:15 PM

3.

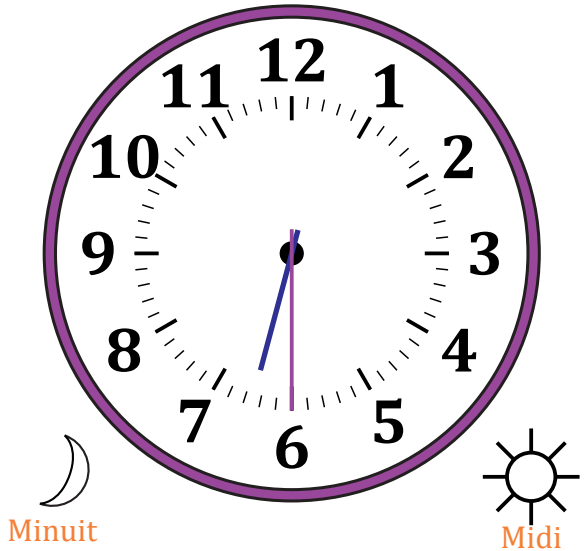

6:30 AM

4.

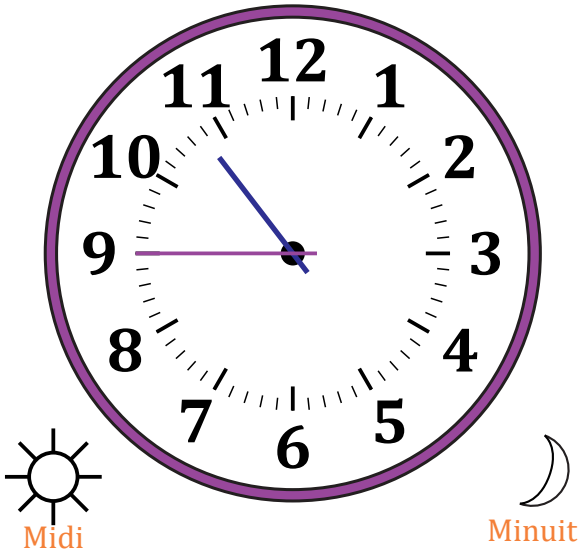

10:45 PM

Lecture d'une Horloge Analogique (I)

Nom: _____ Date: _____

Lisez chaque heure et écrivez-la dans l'espace sous l'horloge.

1.

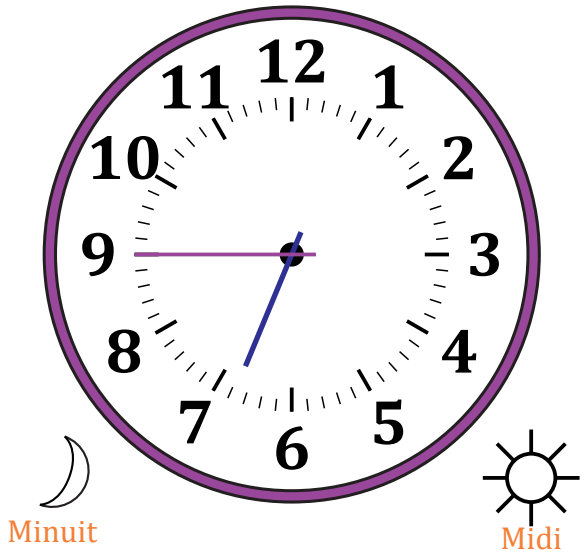

_____

2.

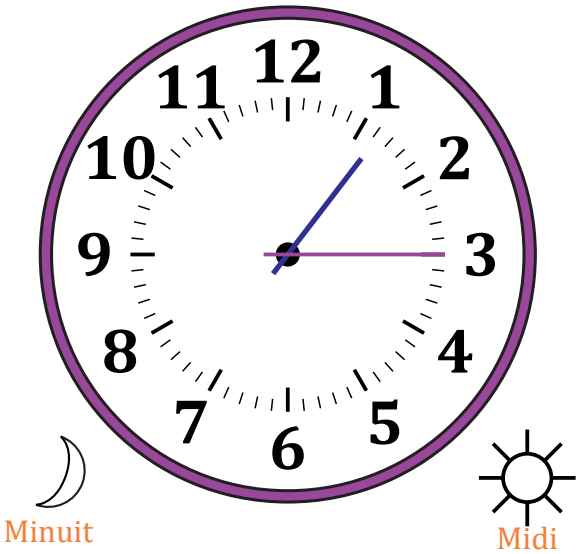

_____

3.

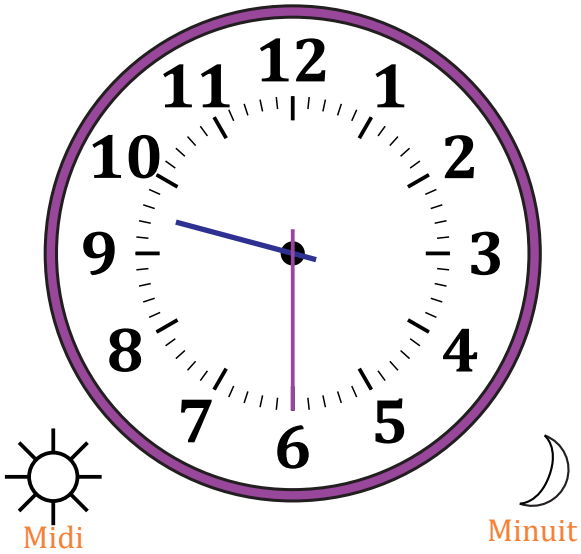

_____

4.

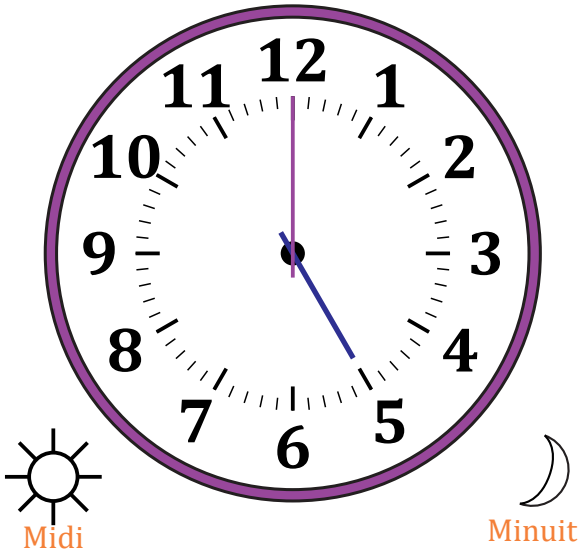

_____

Lecture d'une Horloge Analogique (I) Solutions

Nom: _____ Date: _____

Lisez chaque heure et écrivez-la dans l'espace sous l'horloge.

1.

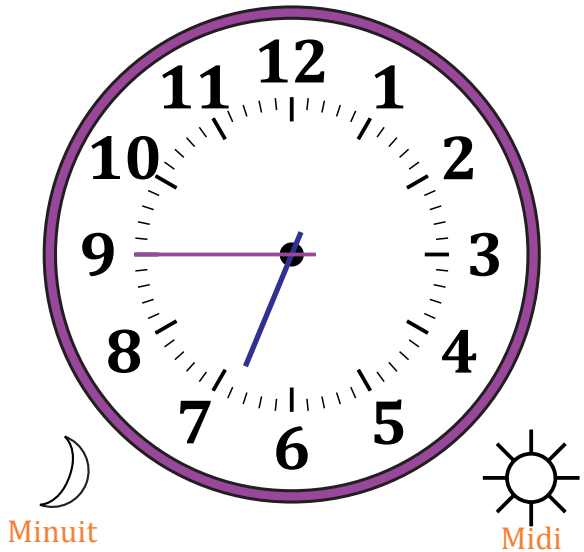

6:45 AM

2.

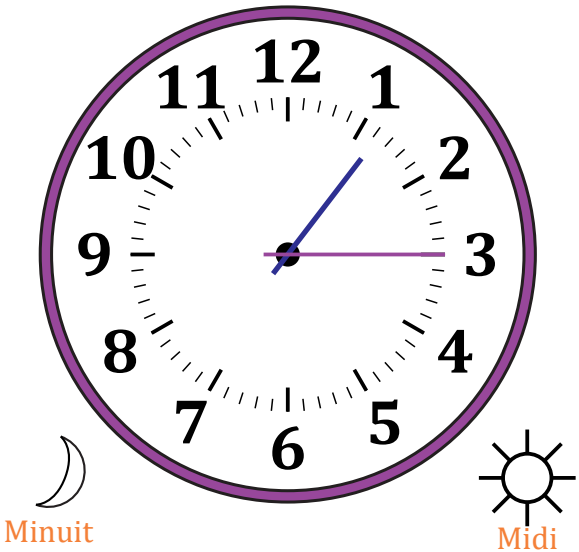

1:15 AM

3.

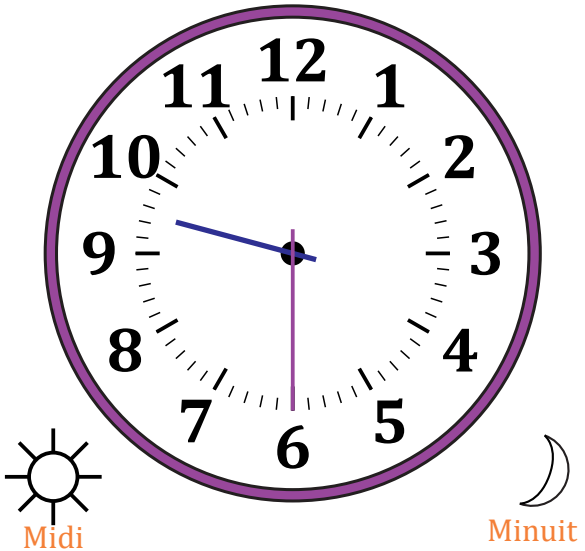

9:30 PM

4.

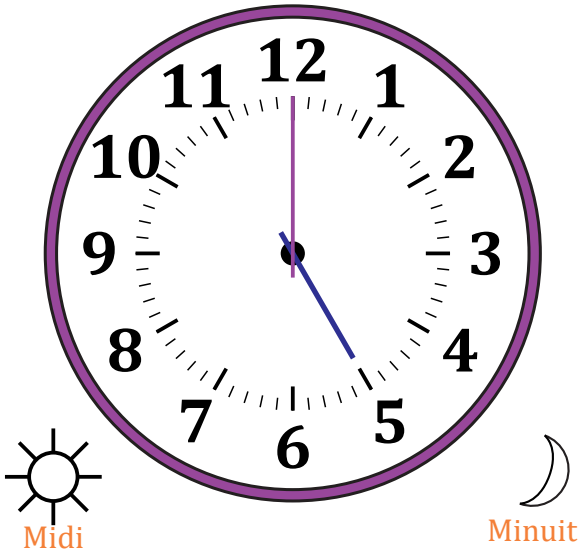

5:00 PM

Lecture d'une Horloge Analogique (J)

Nom: _____ Date: _____

Lisez chaque heure et écrivez-la dans l'espace sous l'horloge.

1.

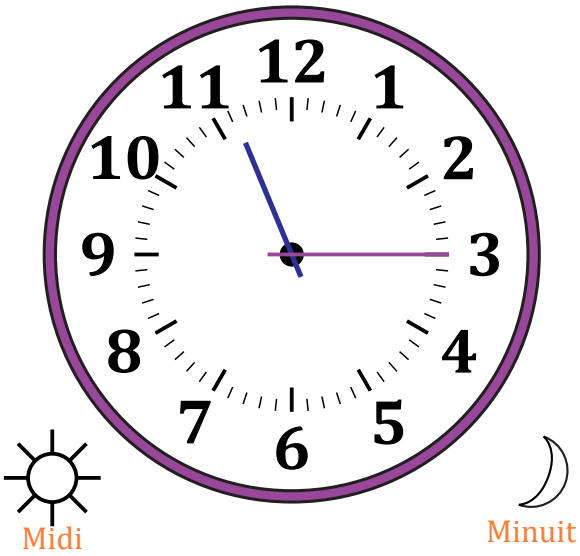

_____

2.

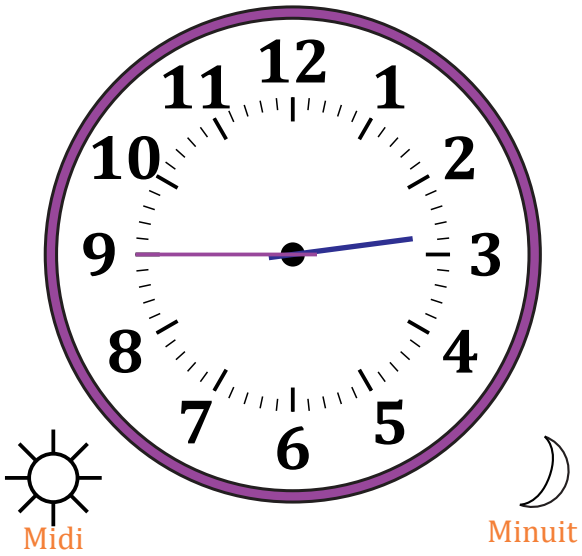

_____

3.

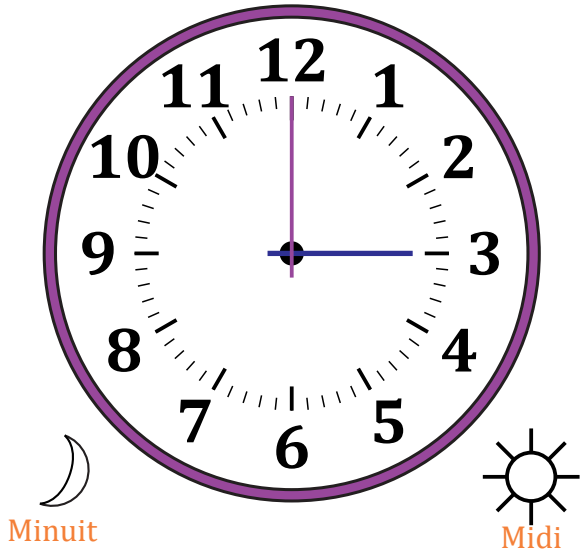

_____

4.

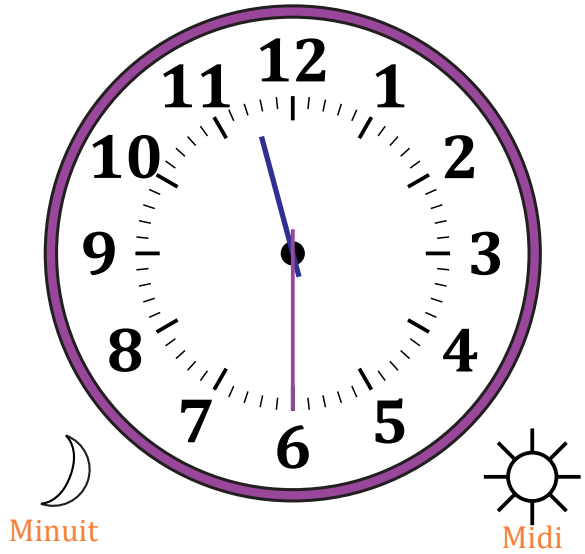

_____

Lecture d'une Horloge Analogique (J) Solutions

Nom: _____ Date: _____

Lisez chaque heure et écrivez-la dans l'espace sous l'horloge.

1.

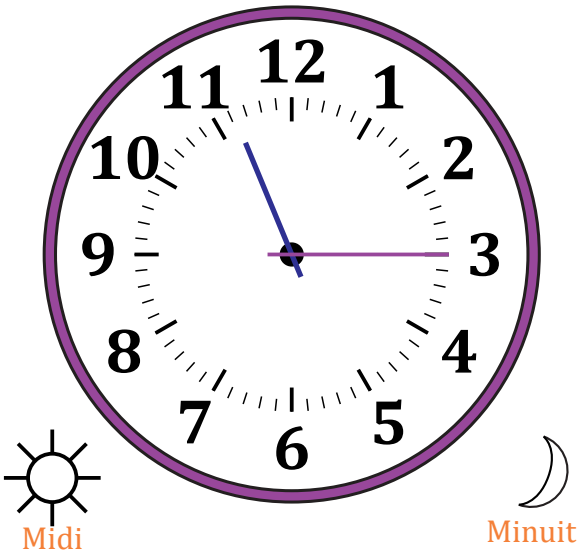

11:15 PM

2.

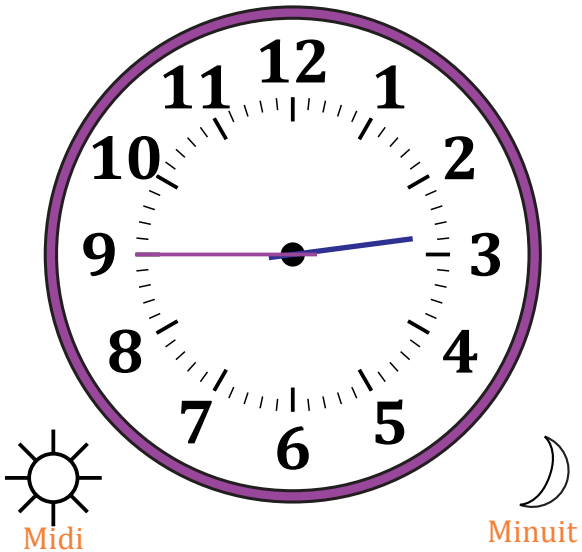

2:45 PM

3.

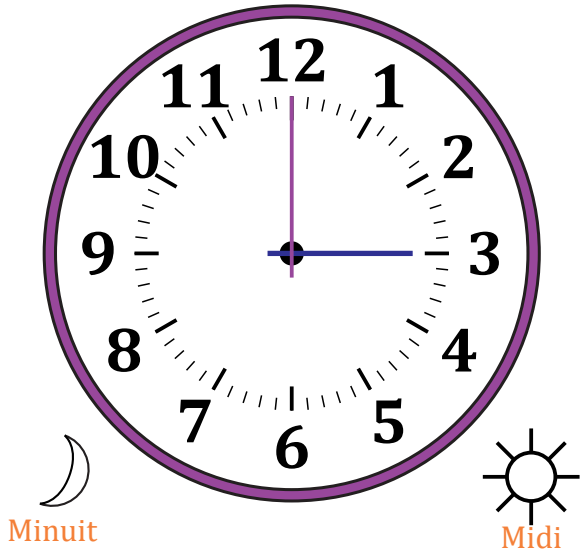

3:00 AM

4.

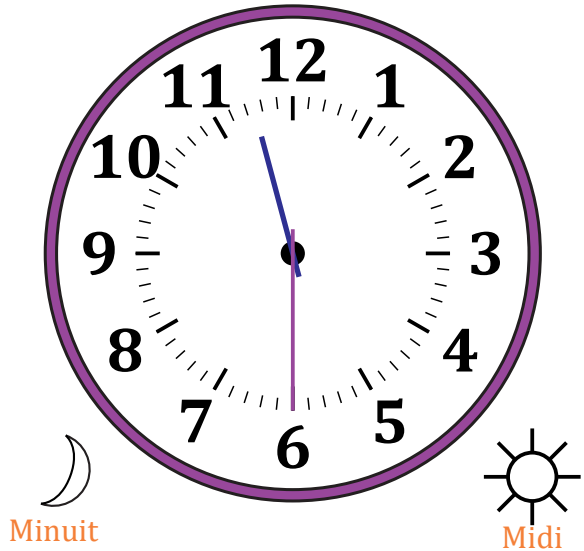

11:30 AM