


Lecture d'une Horloge Analogique (J)

Nom: _____


Date: _____

Lisez chaque heure et écrivez-la dans l'espace sous l'horloge.


1.



2.



3.



4.



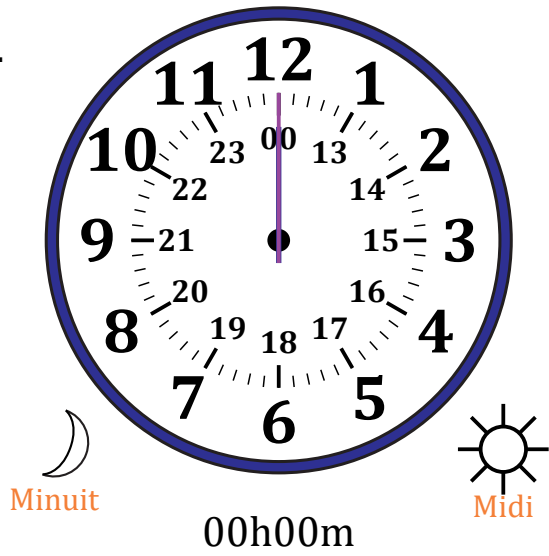
Lecture d'une Horloge Analogique (J) Solutions

Nom: _____

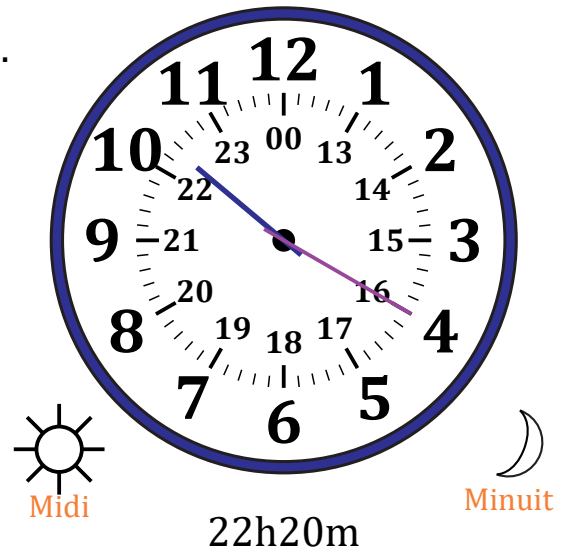
Date: _____

Lisez chaque heure et écrivez-la dans l'espace sous l'horloge.

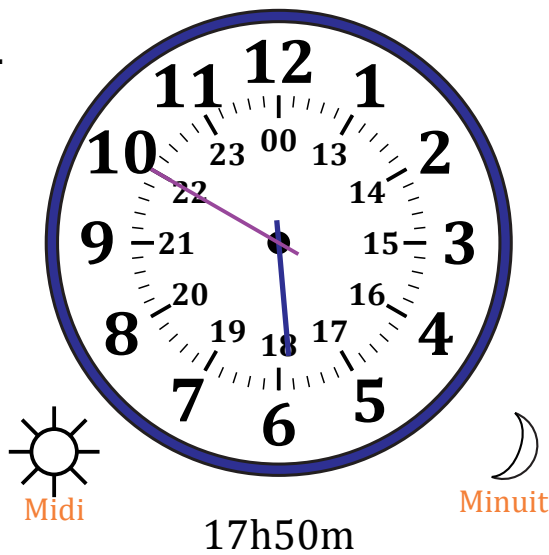
1.



2.



3.



4.

