Lecture d'une Horloge Analogique (E)

Nom: _____ Date: _____

Lisez chaque heure et écrivez-la dans l'espace sous l'horloge.

1.
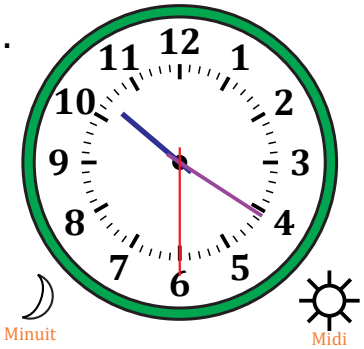

_____

2.
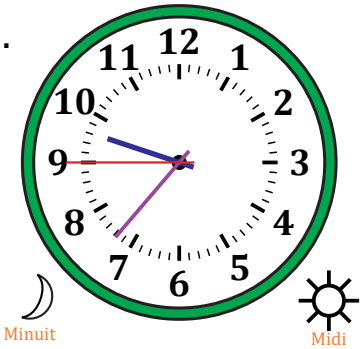

_____

3.
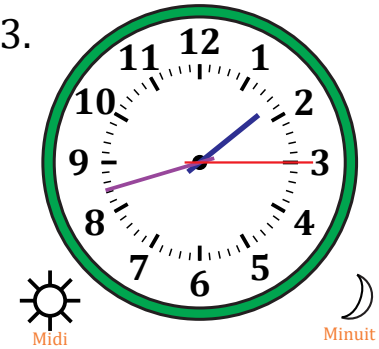

_____

4.
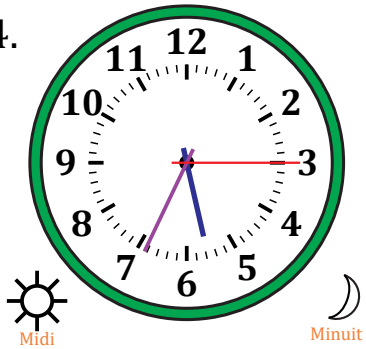

_____

5.
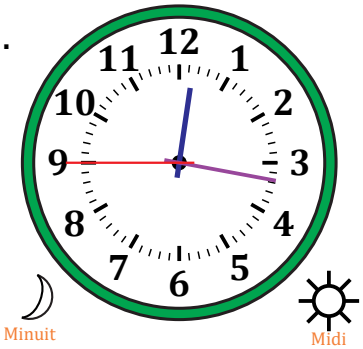

_____

6.
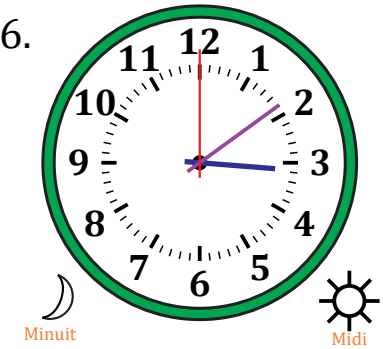

_____

7.
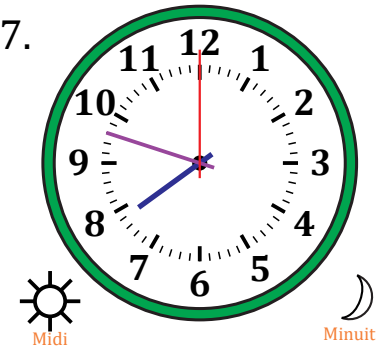

_____

8.
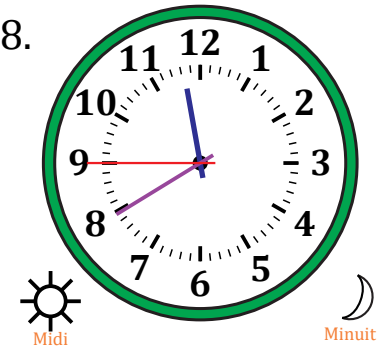

_____

9.
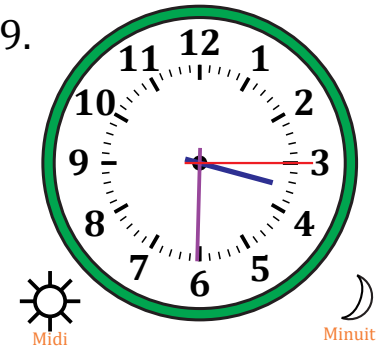

_____

10.
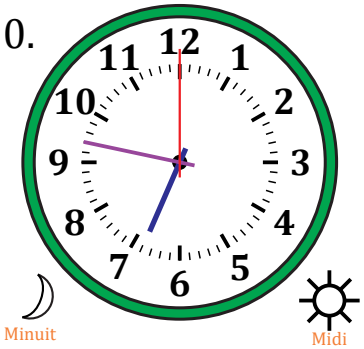

_____

11.
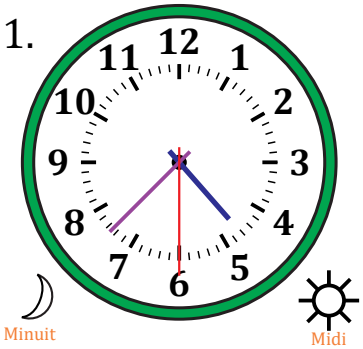

_____

12.
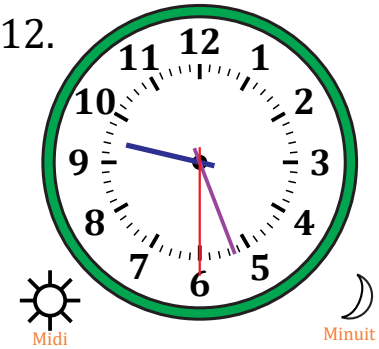

_____

Lecture d'une Horloge Analogique (E) Solutions

Nom: _____ Date: _____

Lisez chaque heure et écrivez-la dans l'espace sous l'horloge.

1.
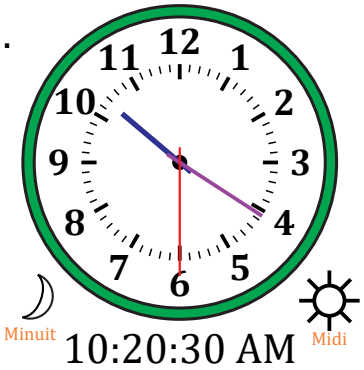

10:20:30 AM

2.
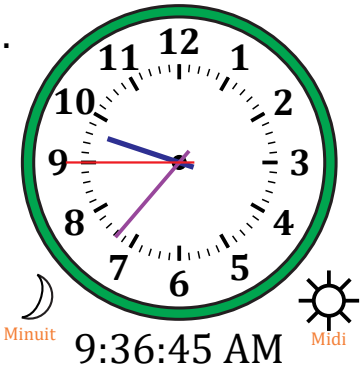

9:36:45 AM

3.
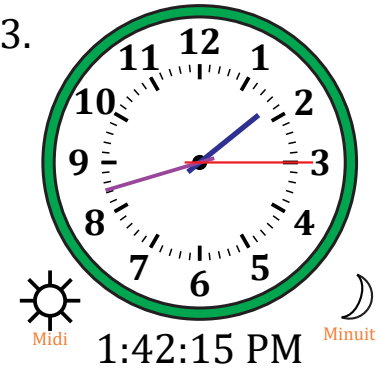

1:42:15 PM

4.
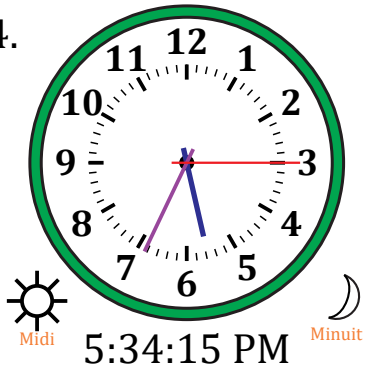

5:34:15 PM

5.
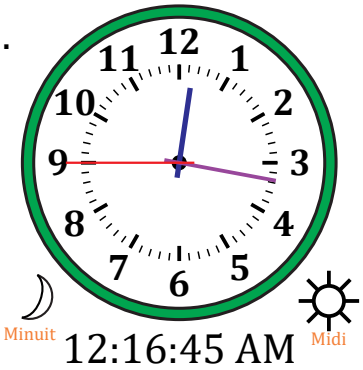

12:16:45 AM

6.
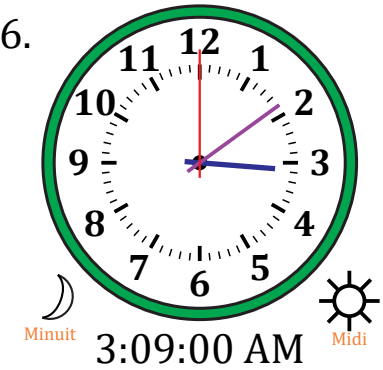

3:09:00 AM

7.
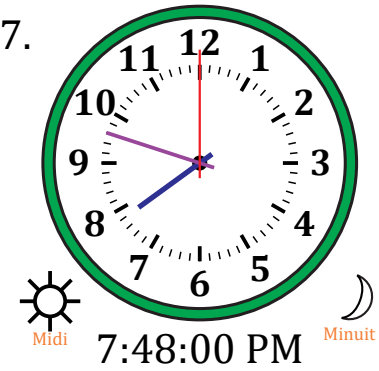

7:48:00 PM

8.
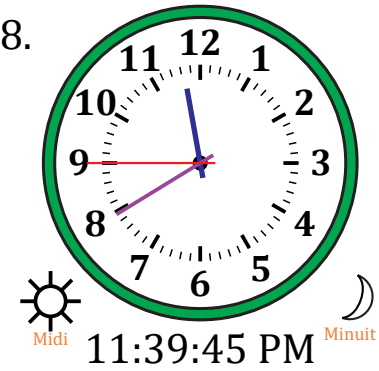

11:39:45 PM

9.
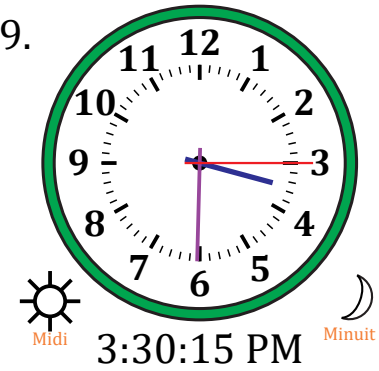

3:30:15 PM

10.
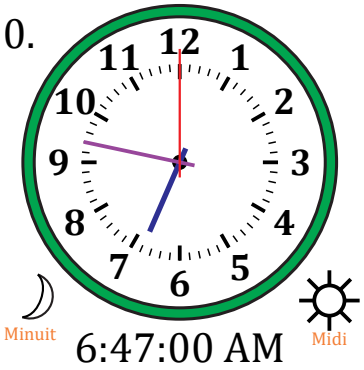

6:47:00 AM

11.
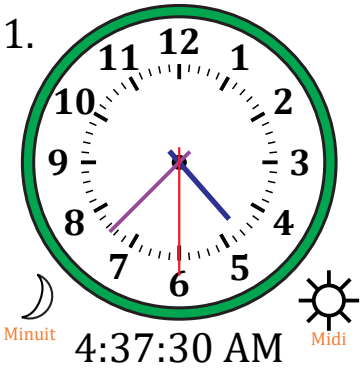

4:37:30 AM

12.
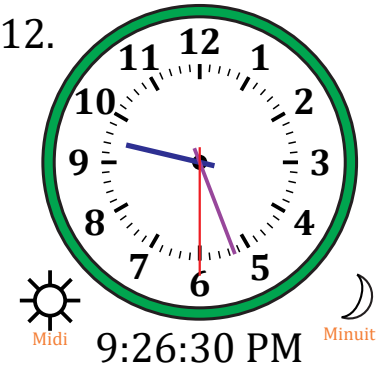

9:26:30 PM