Lecture d'une Horloge Analogique (C)

Nom: _____ Date: _____

Lisez chaque heure et écrivez-la dans l'espace sous l'horloge.

1.
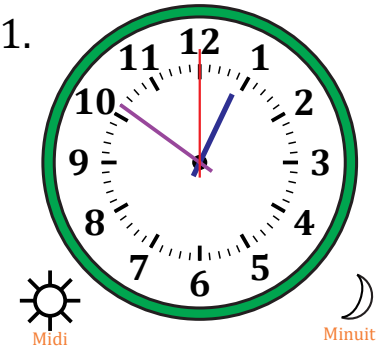

_____

2.
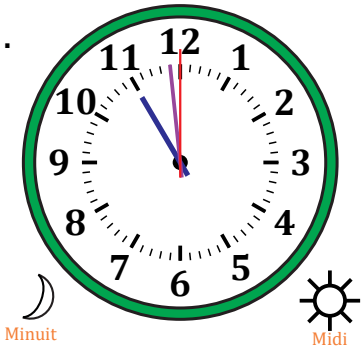

_____

3.
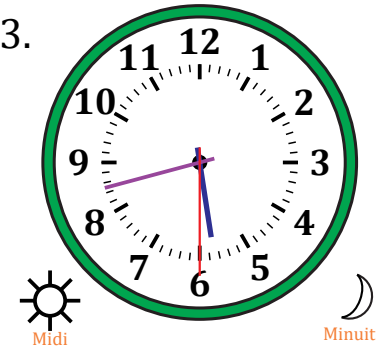

_____

4.
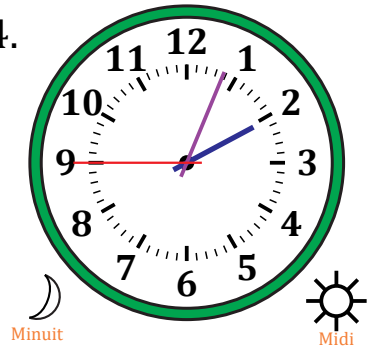

_____

5.
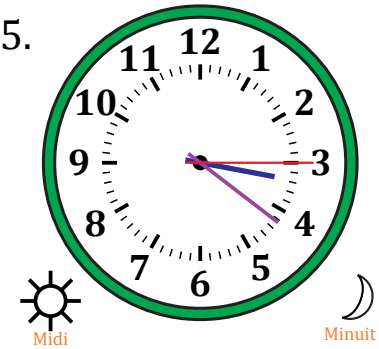

_____

6.
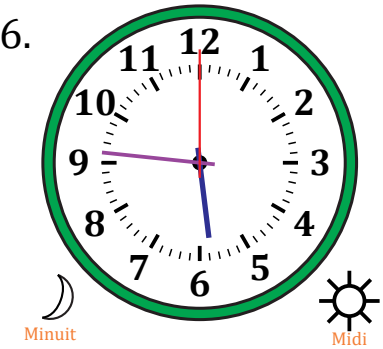

_____

7.
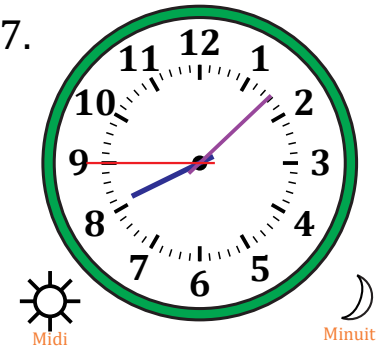

_____

8.
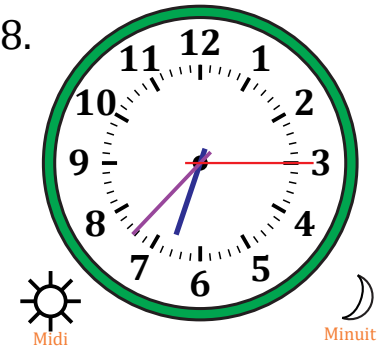

_____

9.
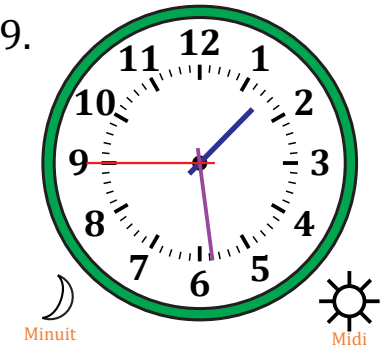

_____

10.
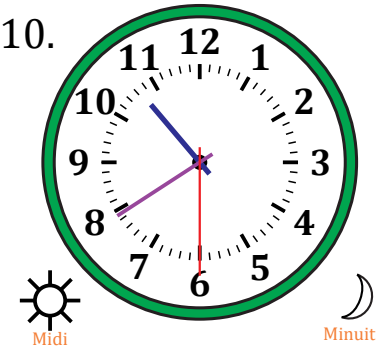

_____

11.
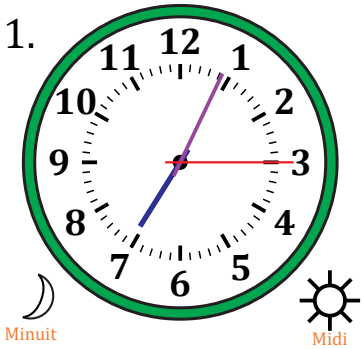

_____

12.
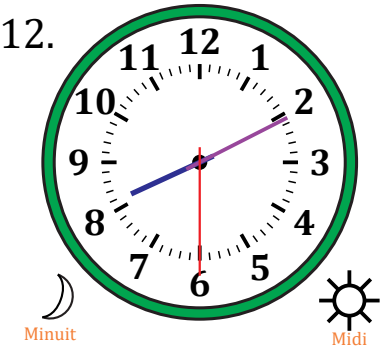

_____

Lecture d'une Horloge Analogique (C) Solutions

Nom: _____ Date: _____

Lisez chaque heure et écrivez-la dans l'espace sous l'horloge.

1. 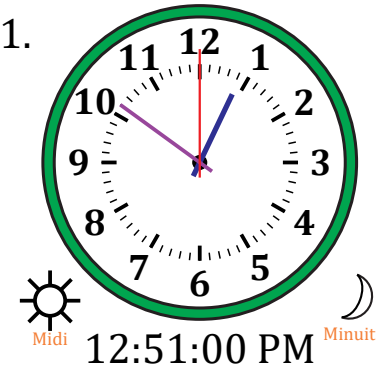

12:51:00 PM

2. 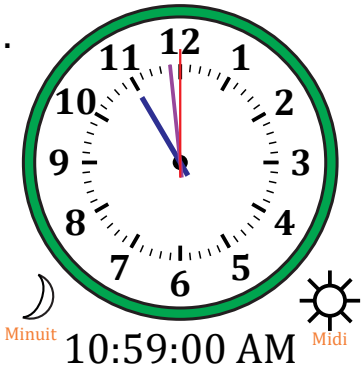

10:59:00 AM

3. 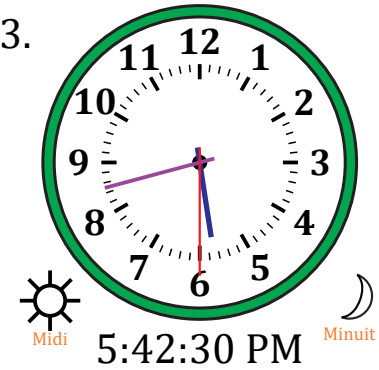

5:42:30 PM

4. 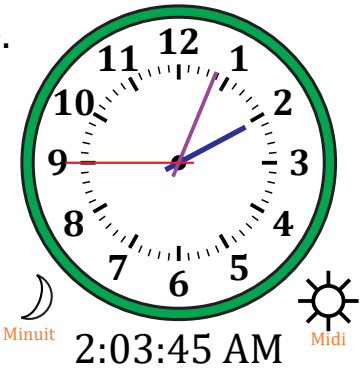

2:03:45 AM

5. 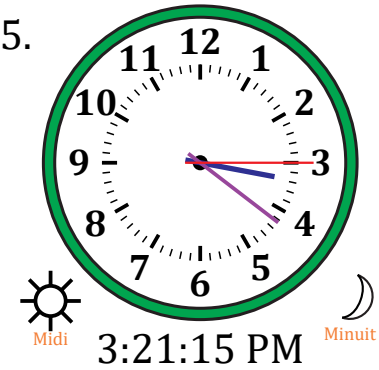

3:21:15 PM

6. 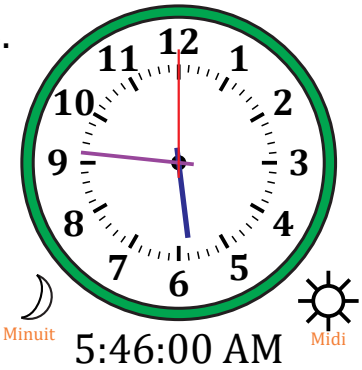

5:46:00 AM

7. 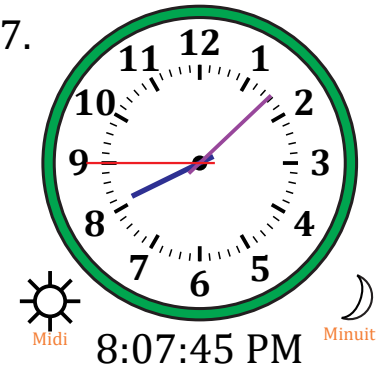

8:07:45 PM

8. 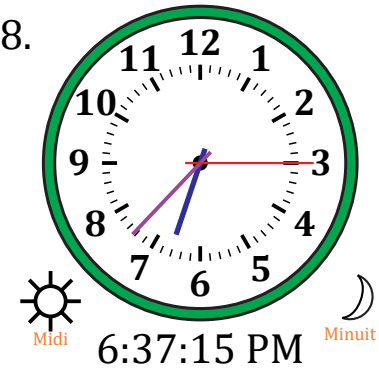

6:37:15 PM

9. 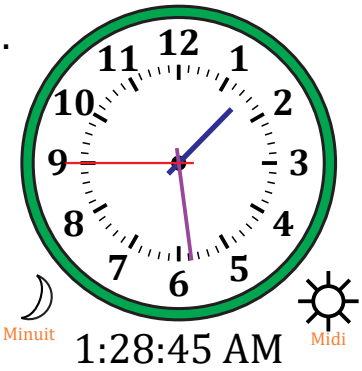

1:28:45 AM

10. 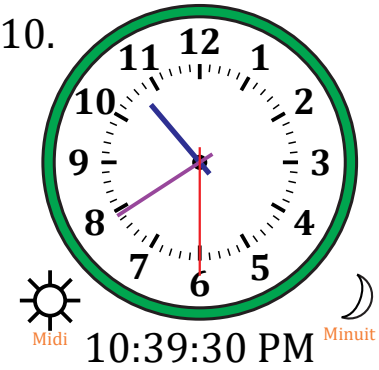

10:39:30 PM

11. 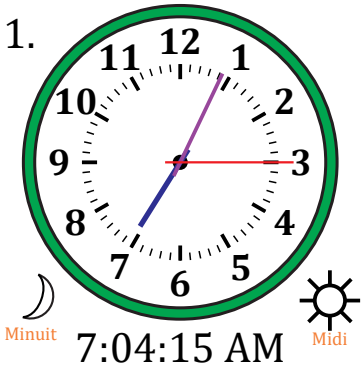

7:04:15 AM

12. 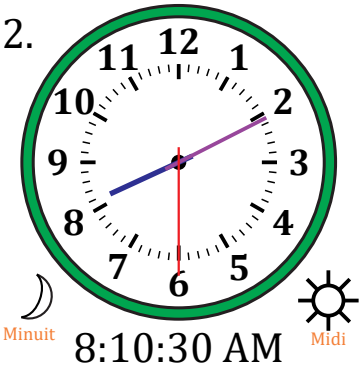

8:10:30 AM