Lecture d'une Horloge Analogique (B)

Nom: _____ Date: _____

Lisez chaque heure et écrivez-la dans l'espace sous l'horloge.

1.
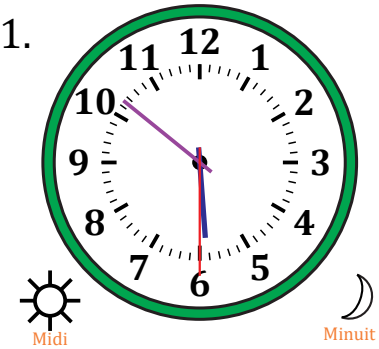

_____

2.
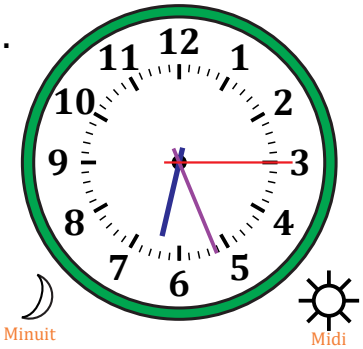

_____

3.
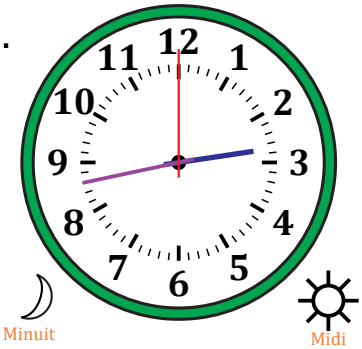

_____

4.
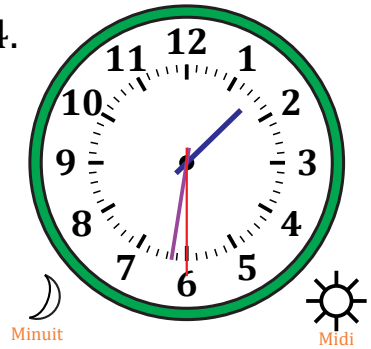

_____

5.
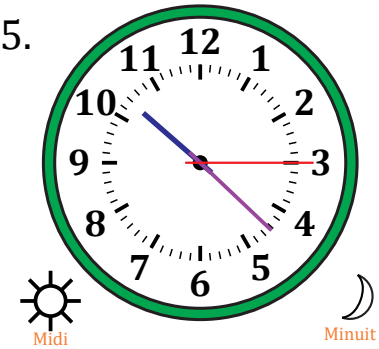

_____

6.
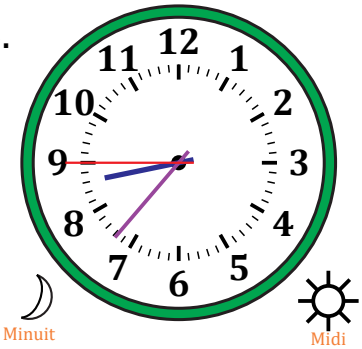

_____

7.
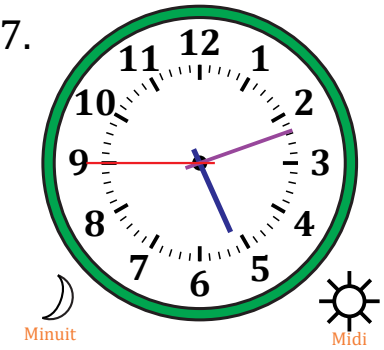

_____

8.
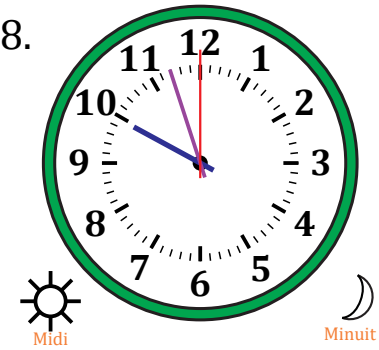

_____

9.
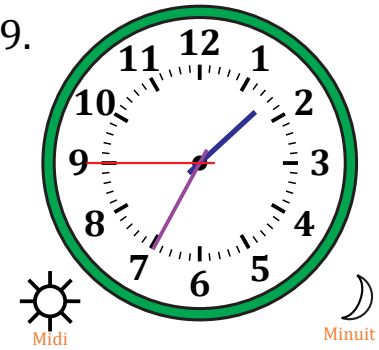

_____

10.
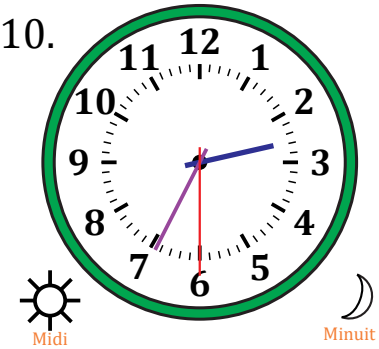

_____

11.
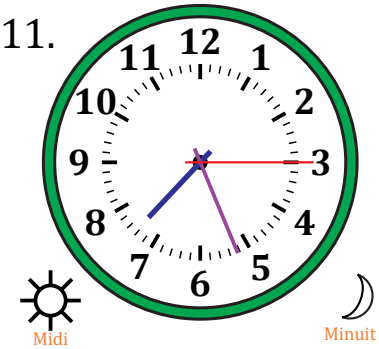

_____

12.
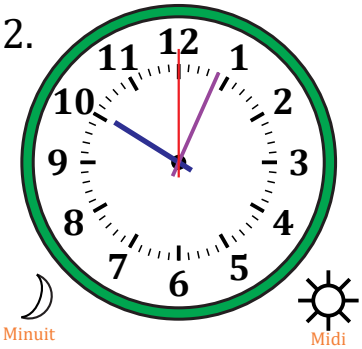

_____

Lecture d'une Horloge Analogique (B) Solutions

Nom: _____ Date: _____

Lisez chaque heure et écrivez-la dans l'espace sous l'horloge.

1. 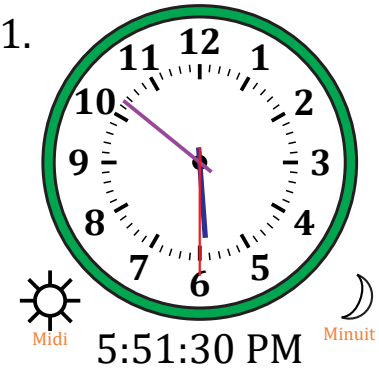

5:51:30 PM

2. 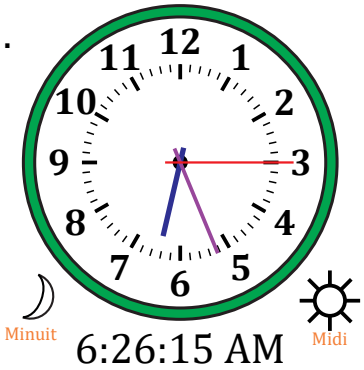

6:26:15 AM

3. 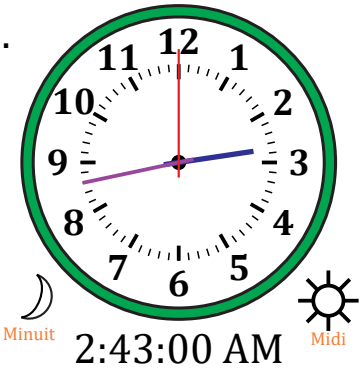

2:43:00 AM

4. 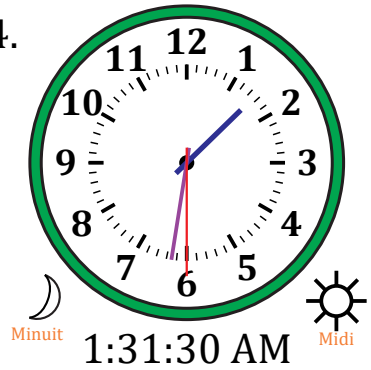

1:31:30 AM

5. 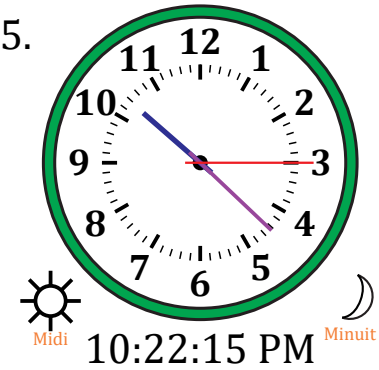

10:22:15 PM

6. 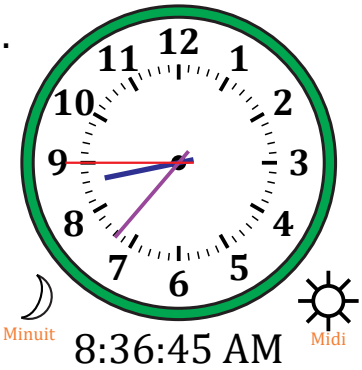

8:36:45 AM

7. 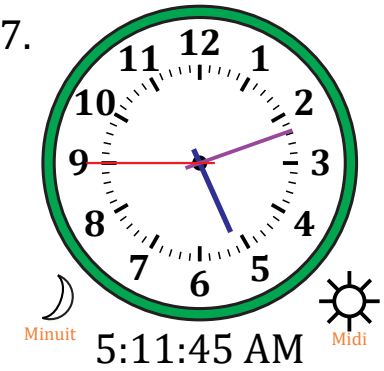

5:11:45 AM

8. 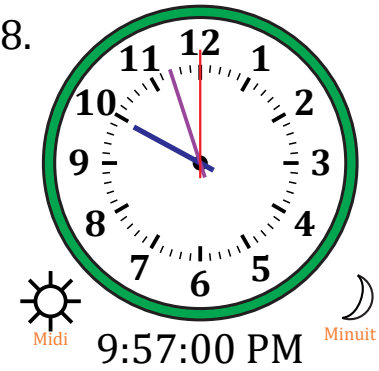

9:57:00 PM

9. 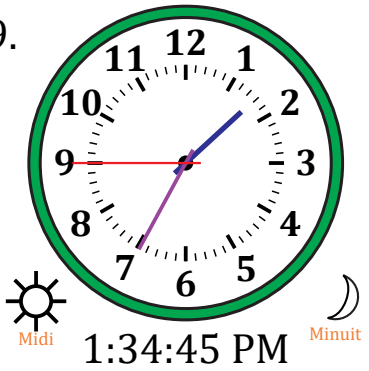

1:34:45 PM

10. 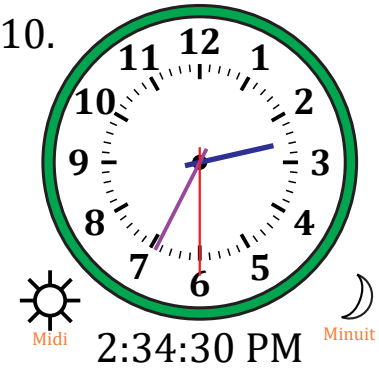

2:34:30 PM

11. 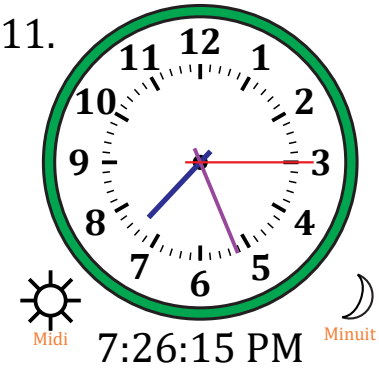

7:26:15 PM

12. 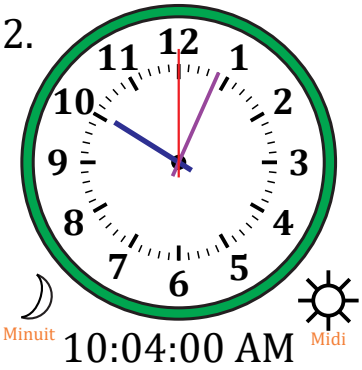

10:04:00 AM