Lecture d'une Horloge Analogique (H)

Nom: _____ Date: _____

Lisez chaque heure et écrivez-la dans l'espace sous l'horloge.

1.
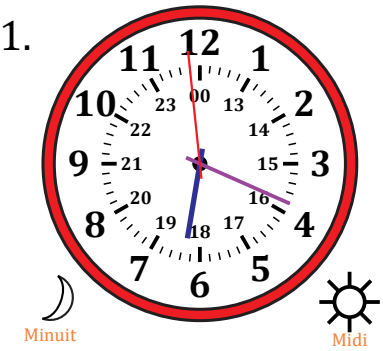

_____

2.
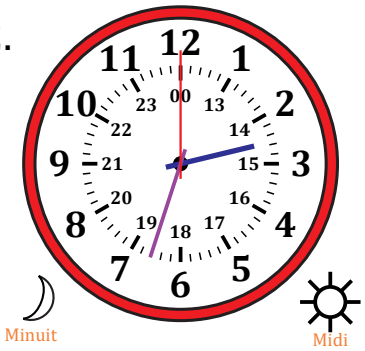

_____

3.
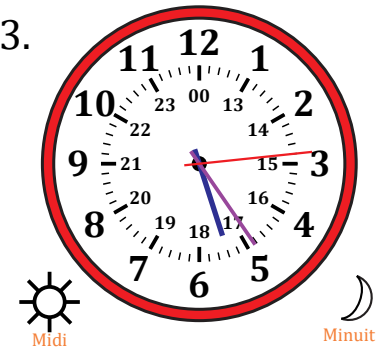

_____

4.
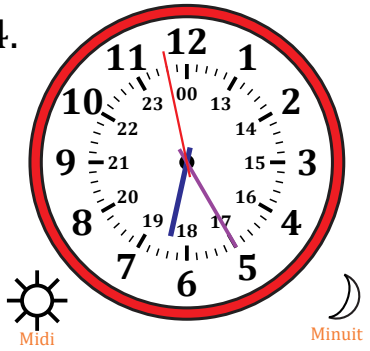

_____

5.
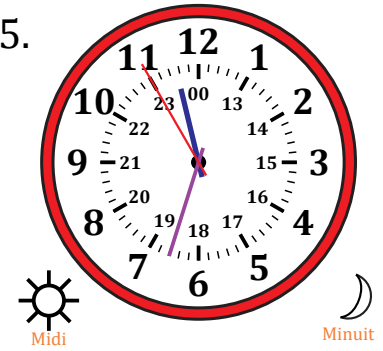

_____

6.
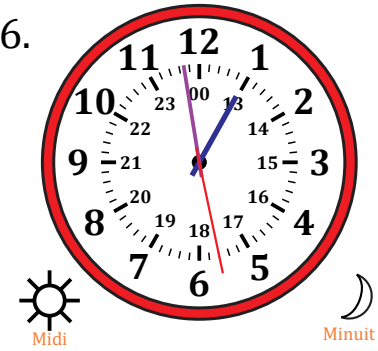

_____

7.
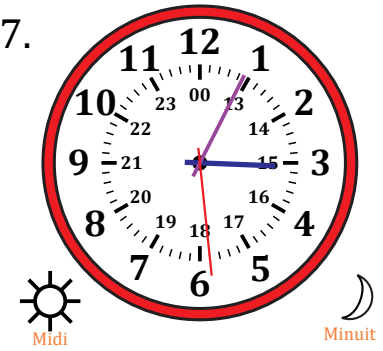

_____

8.
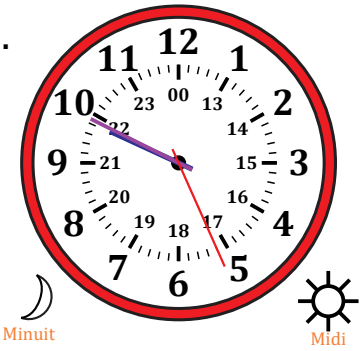

_____

9.
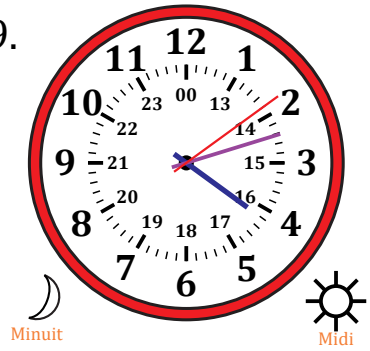

_____

10.
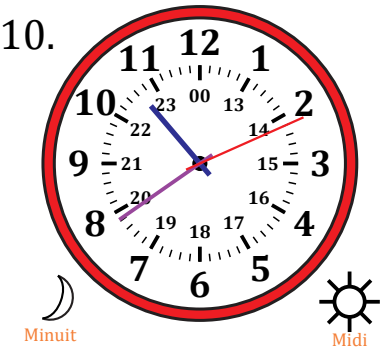

_____

11.
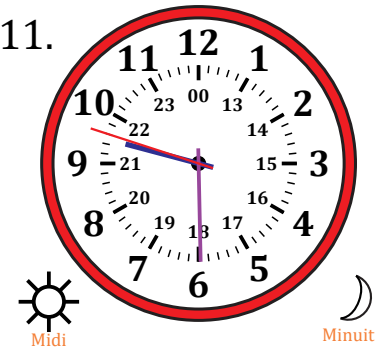

_____

12.
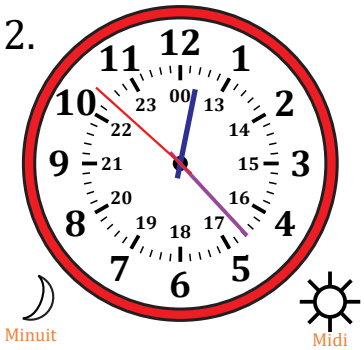

_____

Lecture d'une Horloge Analogique (H) Solutions

Nom: _____ Date: _____

Lisez chaque heure et écrivez-la dans l'espace sous l'horloge.

1. 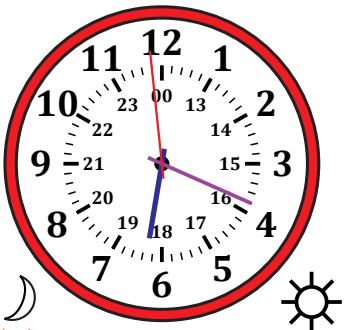

06h18m59s

2. 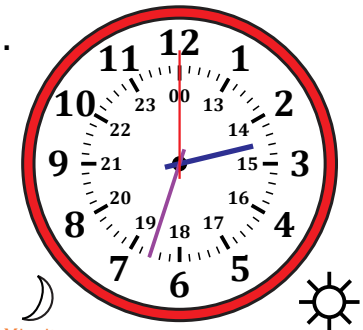

02h33m00s

3. 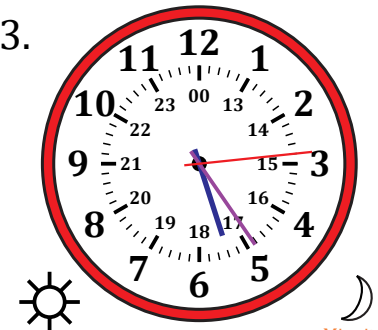

17h24m14s

4. 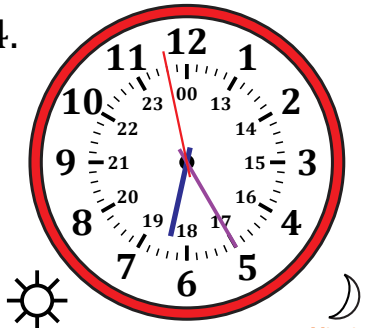

18h24m58s

5. 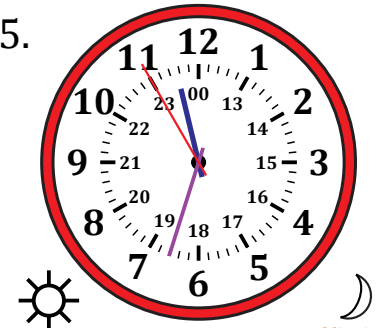

23h32m55s

6. 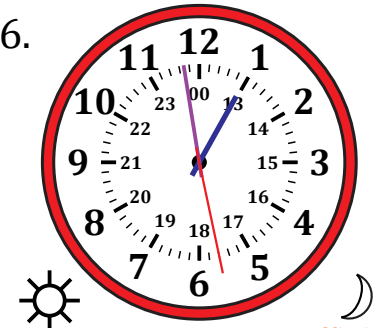

12h58m28s

7. 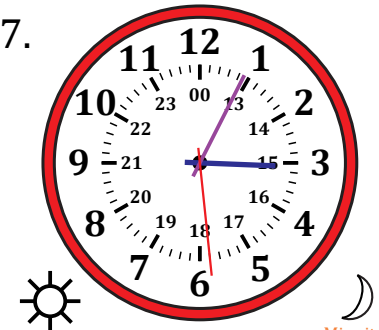

15h04m29s

8. 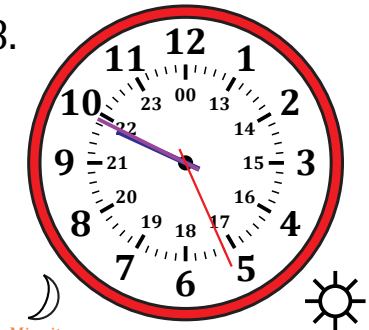

09h49m26s

9. 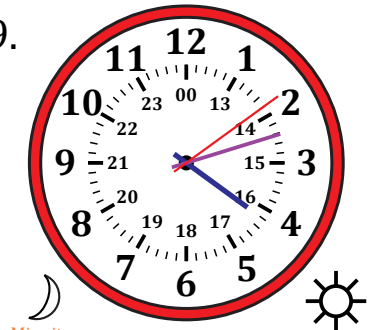

04h12m09s

10. 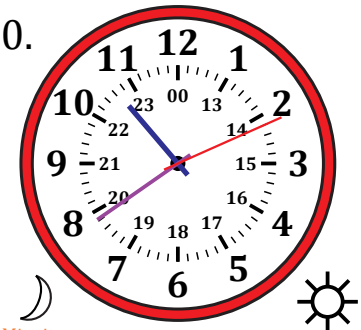

10h39m11s

11. 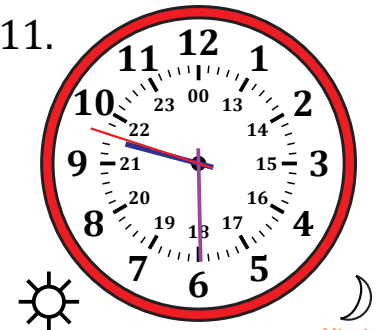

21h29m48s

12. 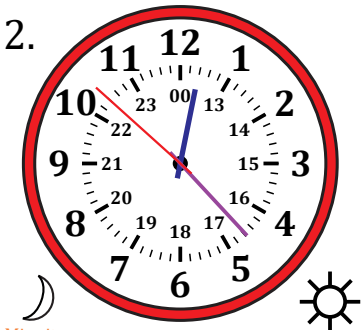

00h22m52s