# Lecture d'une Horloge Analogique (D)

Nom: _____ Date: _____

Lisez chaque heure et écrivez-la dans l'espace sous l'horloge.

1.
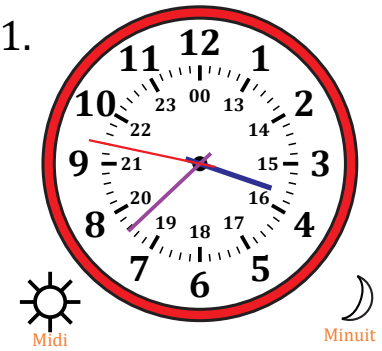

_____

2.
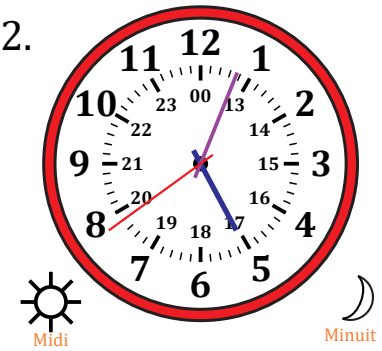

_____

3.
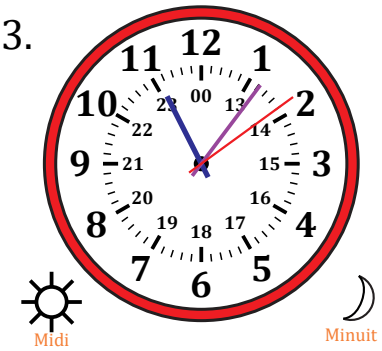

_____

4.
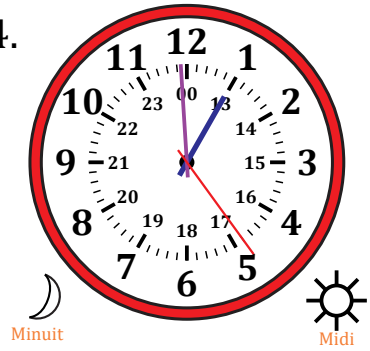

_____

5.
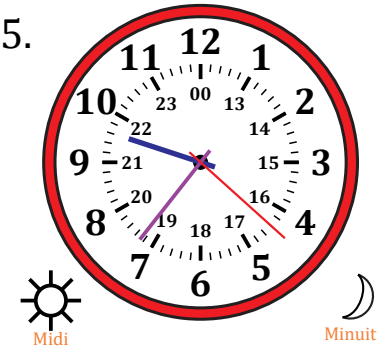

_____

6.
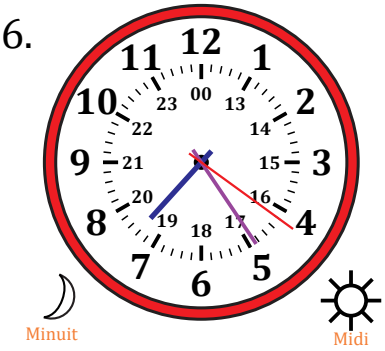

_____

7.
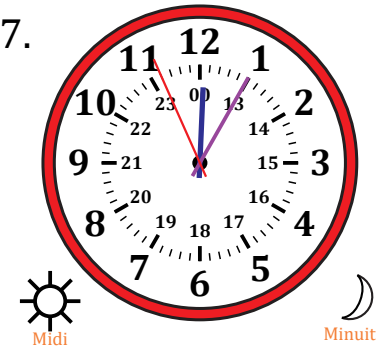

_____

8.
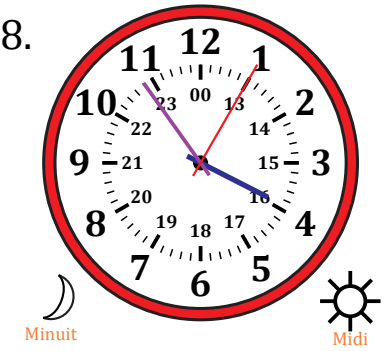

_____

9.
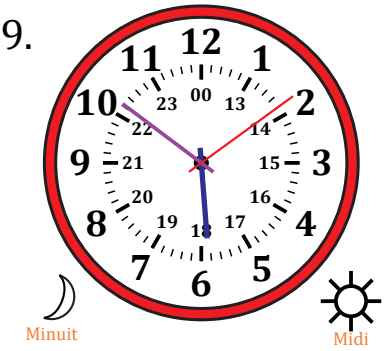

_____

10.
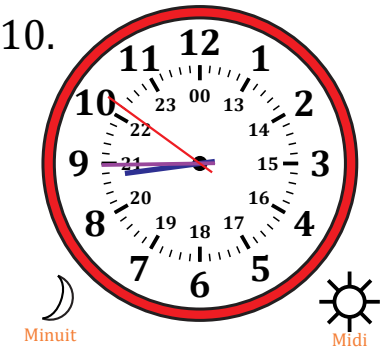

_____

11.
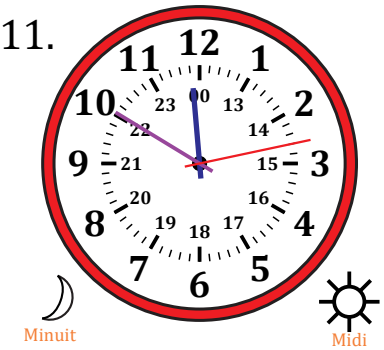

_____

12.
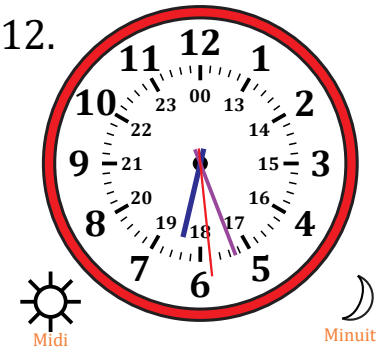

_____

# Lecture d'une Horloge Analogique (D) Solutions

Nom: _____ Date: _____

Lisez chaque heure et écrivez-la dans l'espace sous l'horloge.

1. 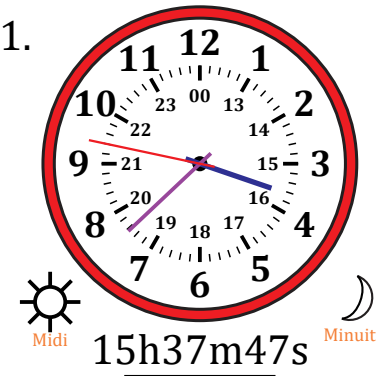

15h37m47s

2. 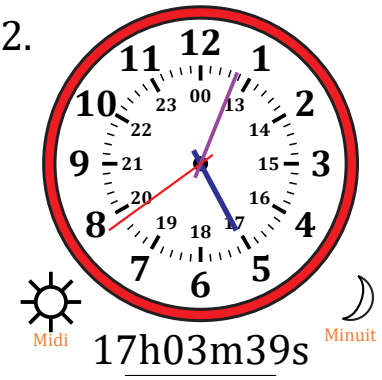

17h03m39s

3. 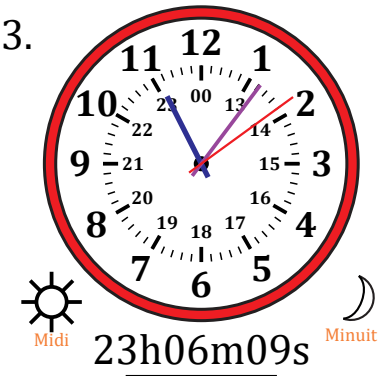

23h06m09s

4. 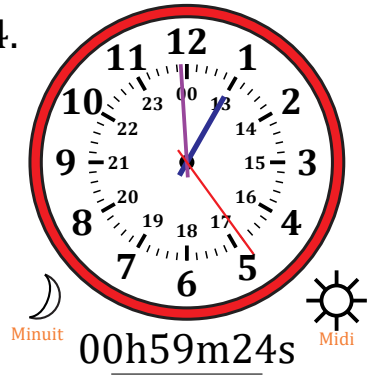

00h59m24s

5. 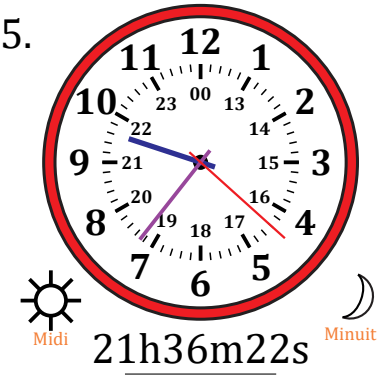

21h36m22s

6. 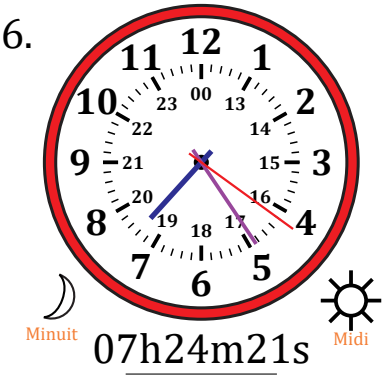

07h24m21s

7. 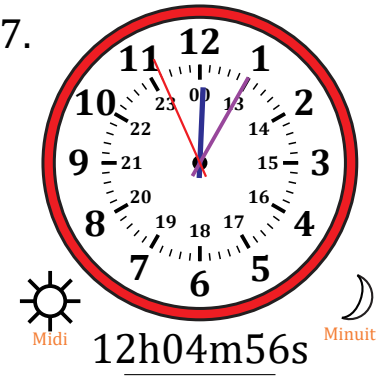

12h04m56s

8. 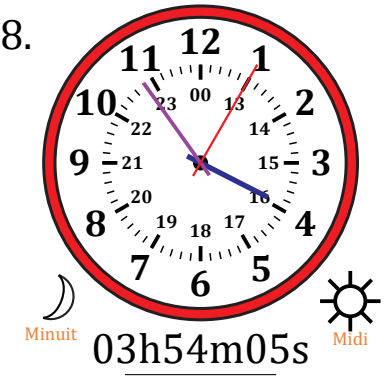

03h54m05s

9. 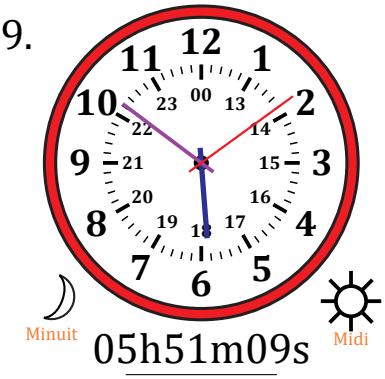

05h51m09s

10. 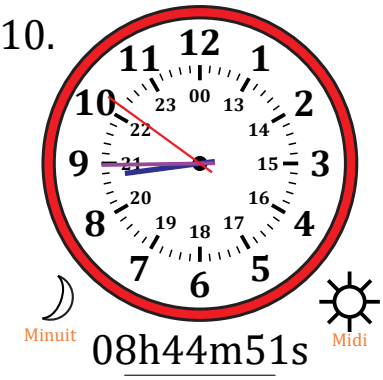

08h44m51s

11. 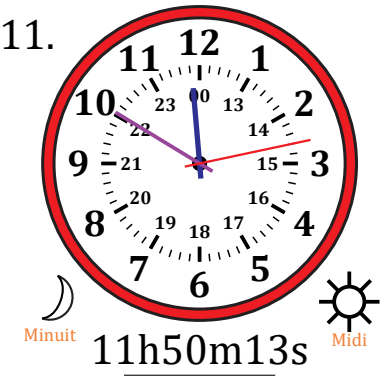

11h50m13s

12. 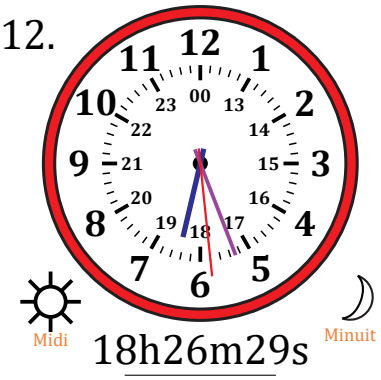

18h26m29s