Lecture d'une Horloge Analogique (B)

Nom: _____ Date: _____

Lisez chaque heure et écrivez-la dans l'espace sous l'horloge.

1.
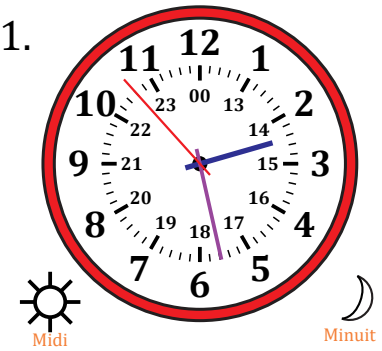

_____

2.
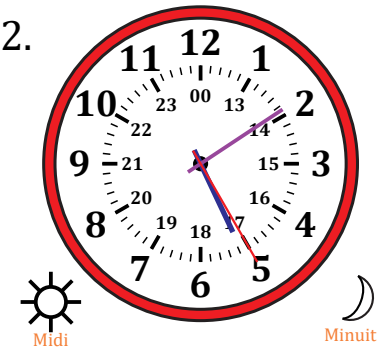

_____

3.
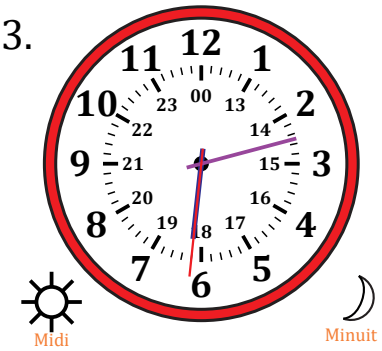

_____

4.
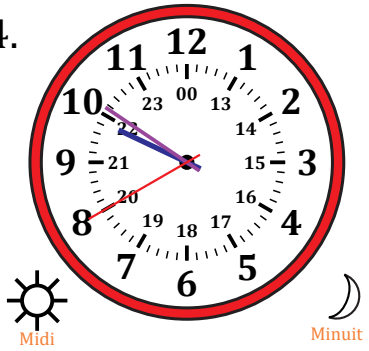

_____

5.
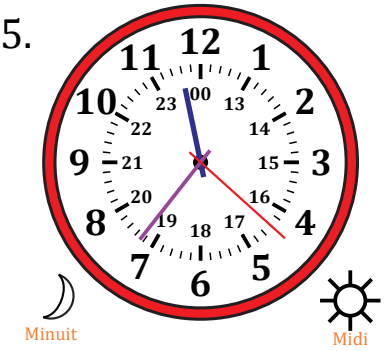

_____

6.
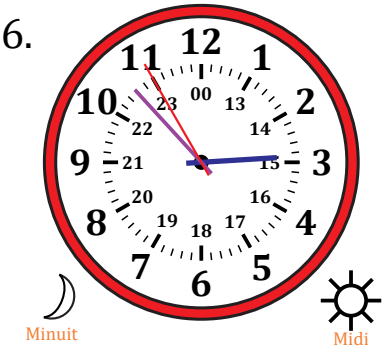

_____

7.
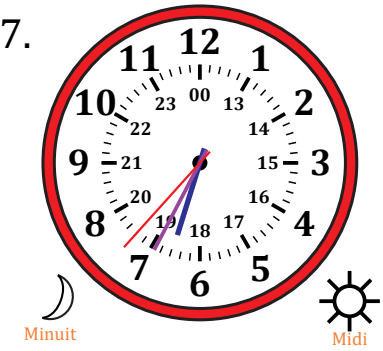

_____

8.
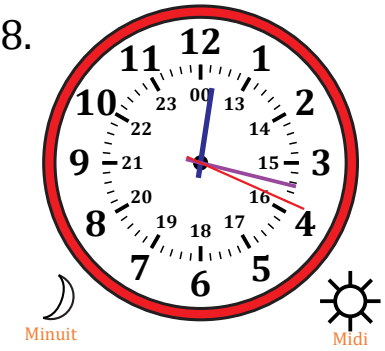

_____

9.
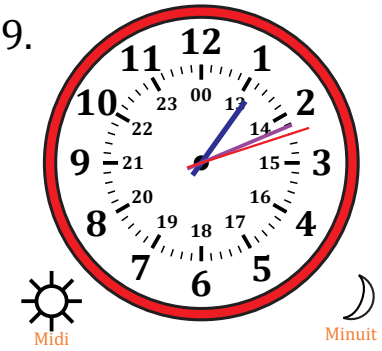

_____

10.
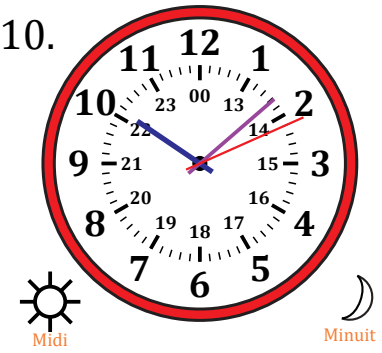

_____

11.
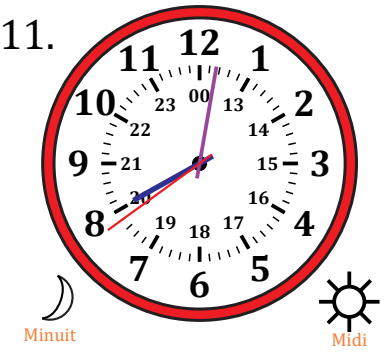

_____

12.
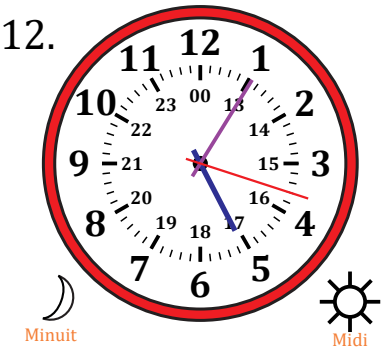

_____

Lecture d'une Horloge Analogique (B) Solutions

Nom: _____ Date: _____

Lisez chaque heure et écrivez-la dans l'espace sous l'horloge.

1. 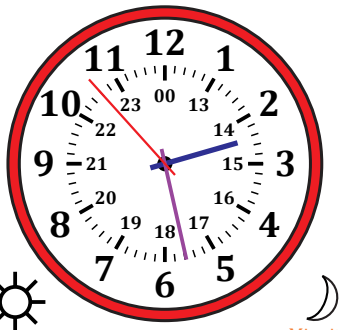

14h27m53s

2. 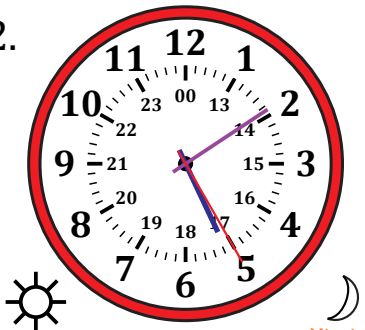

17h09m25s

3. 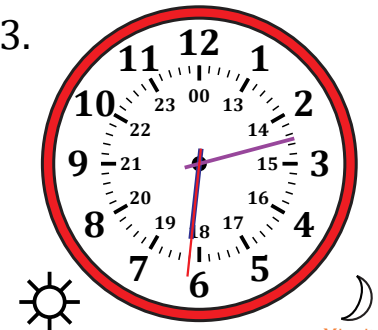

18h12m31s

4. 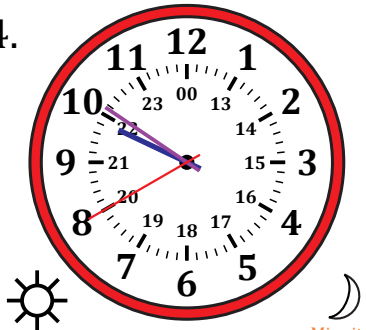

21h50m40s

5. 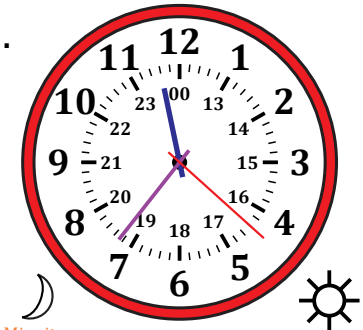

11h36m22s

6. 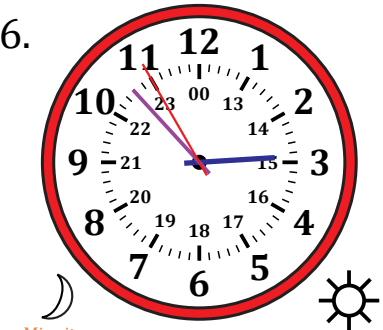

02h52m55s

7. 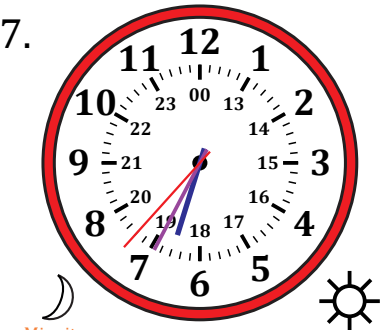

06h34m37s

8. 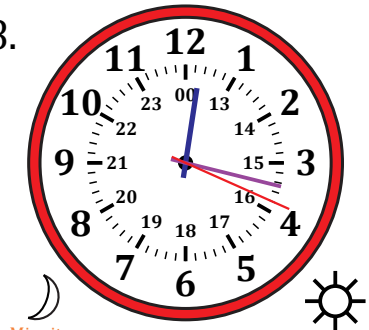

00h17m19s

9. 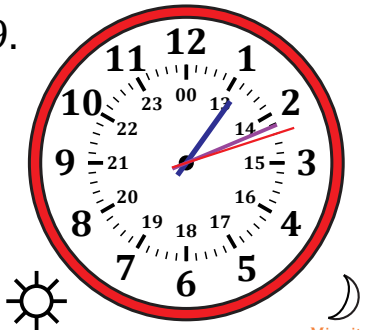

13h11m12s

10. 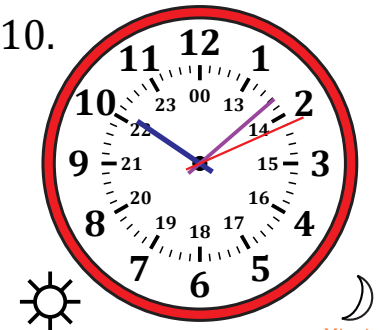

22h08m11s

11. 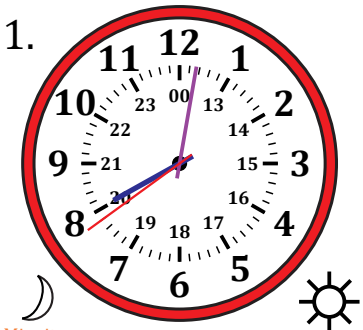

08h01m39s

12. 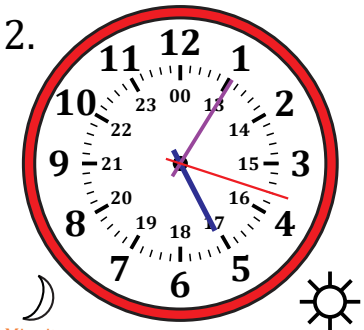

05h05m18s