# Lecture d'une Horloge Analogique (J)

Nom: _____ Date: _____

Lisez chaque heure et écrivez-la dans l'espace sous l'horloge.

1.
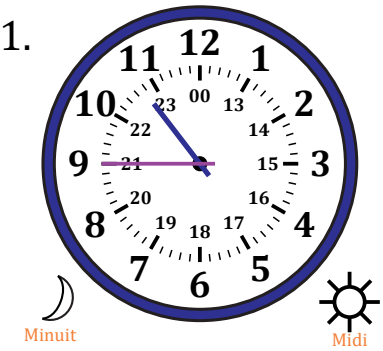

_____

2.
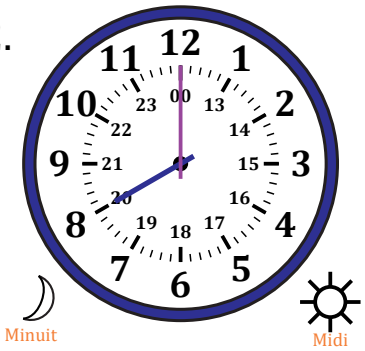

_____

3.
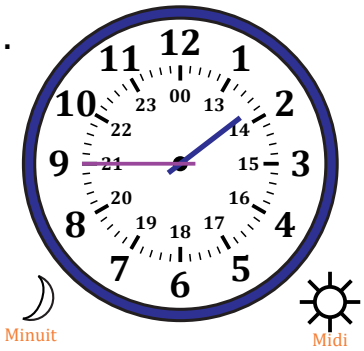

_____

4.
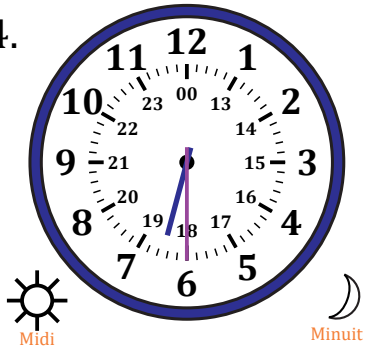

_____

5.
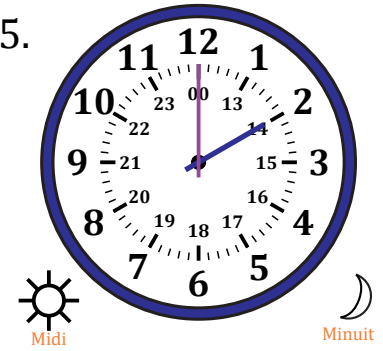

_____

6.
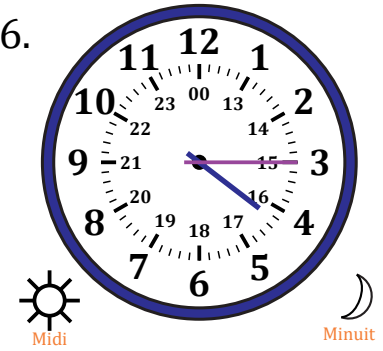

_____

7.
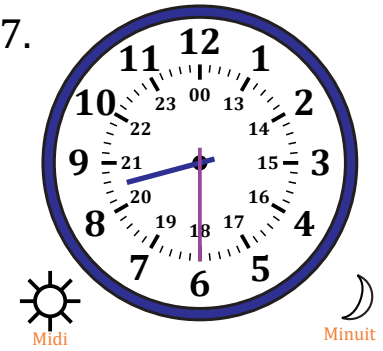

_____

8.
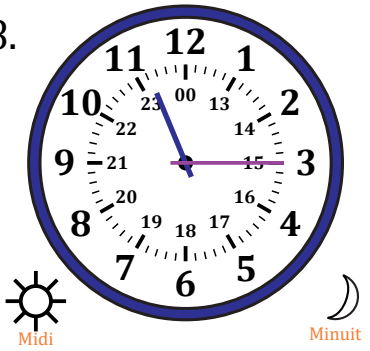

_____

9.
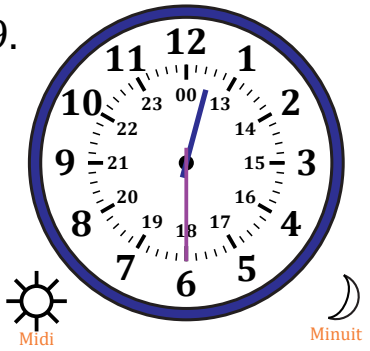

_____

10.
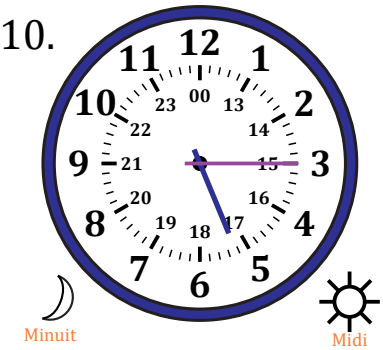

_____

11.
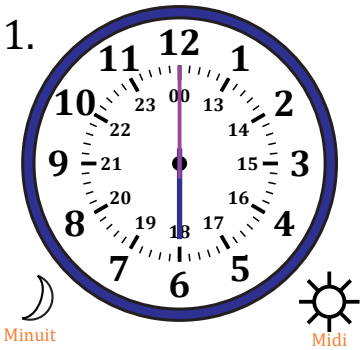

_____

12.
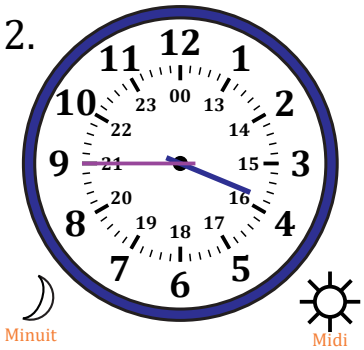

_____

# Lecture d'une Horloge Analogique (J) Solutions

Nom: _____ Date: _____

Lisez chaque heure et écrivez-la dans l'espace sous l'horloge.

1. 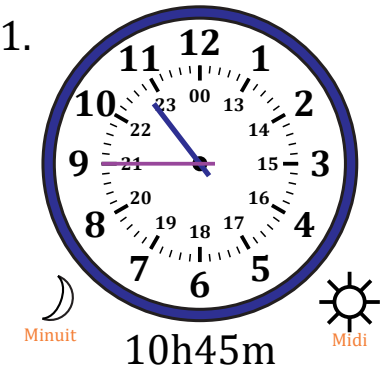

10h45m

2. 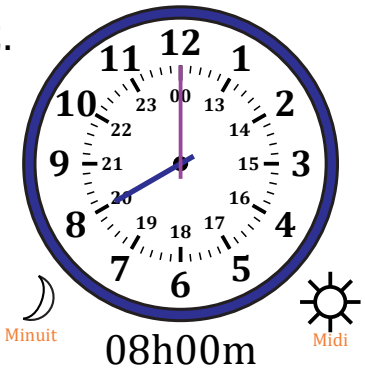

08h00m

3. 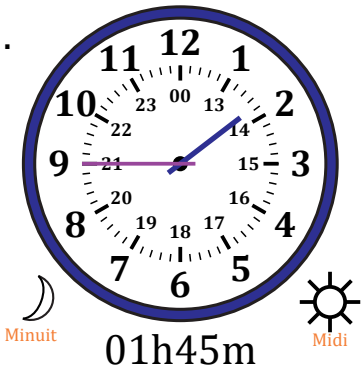

01h45m

4. 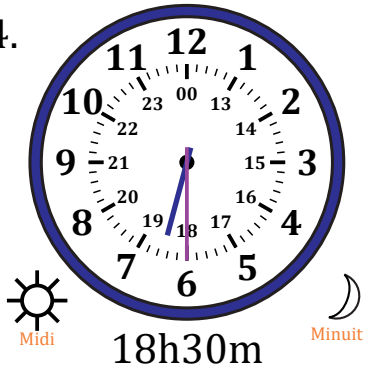

18h30m

5. 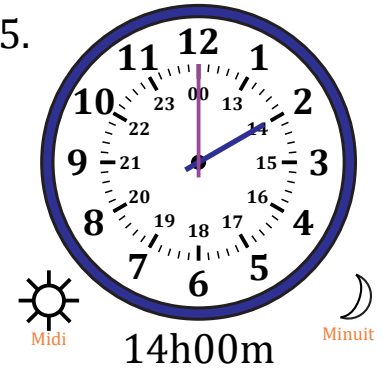

14h00m

6. 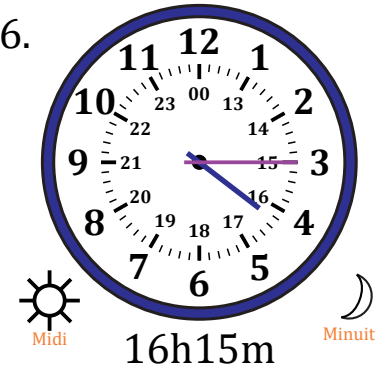

16h15m

7. 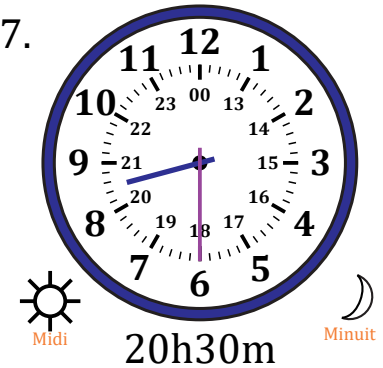

20h30m

8. 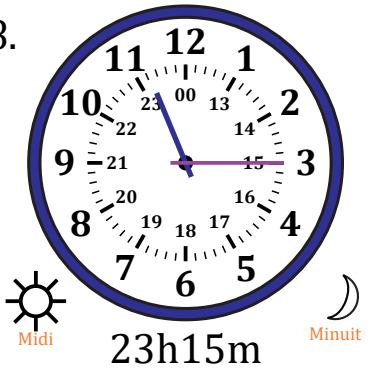

23h15m

9. 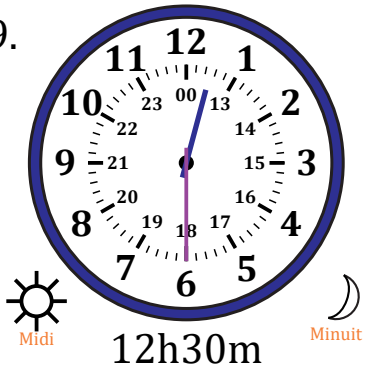

12h30m

10. 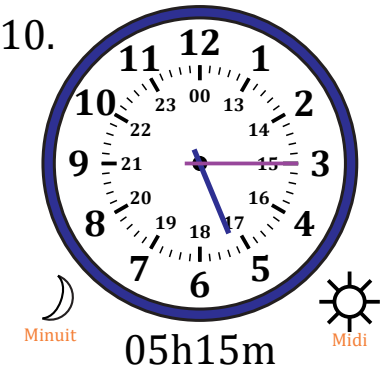

05h15m

11. 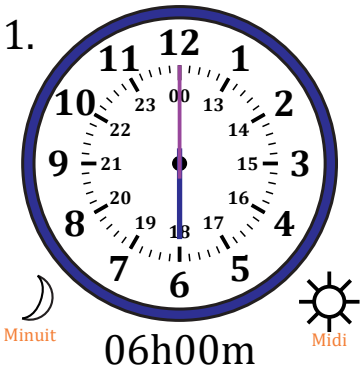

06h00m

12. 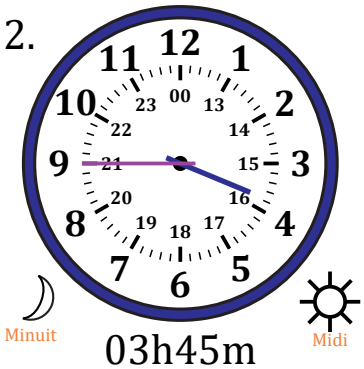

03h45m