Compte de Pièces de Monnaie (E)

Quelle est la valeur totale de chaque collection de pièces de monnaie?

1.

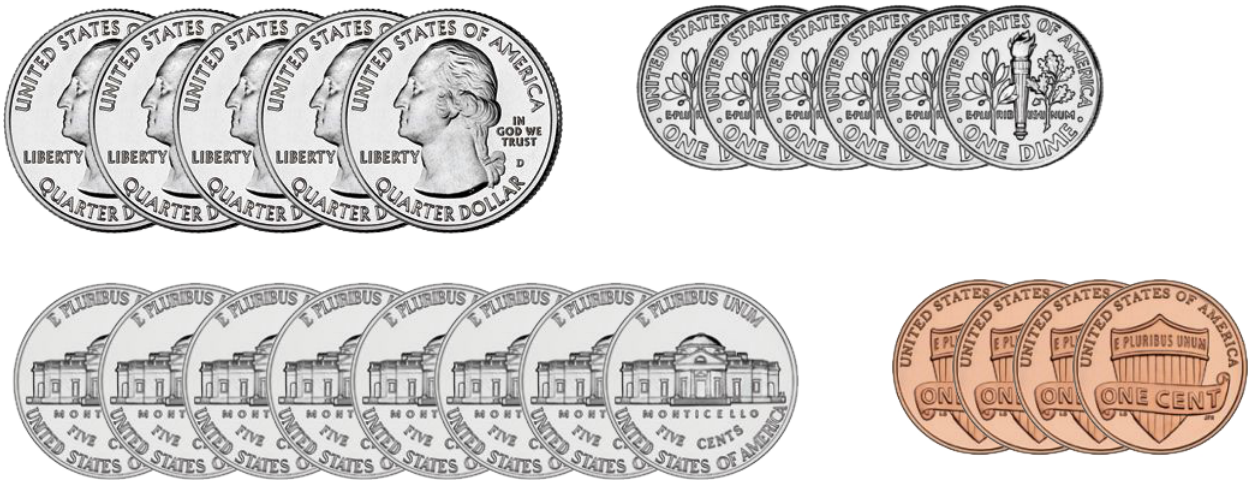

= ?

2.

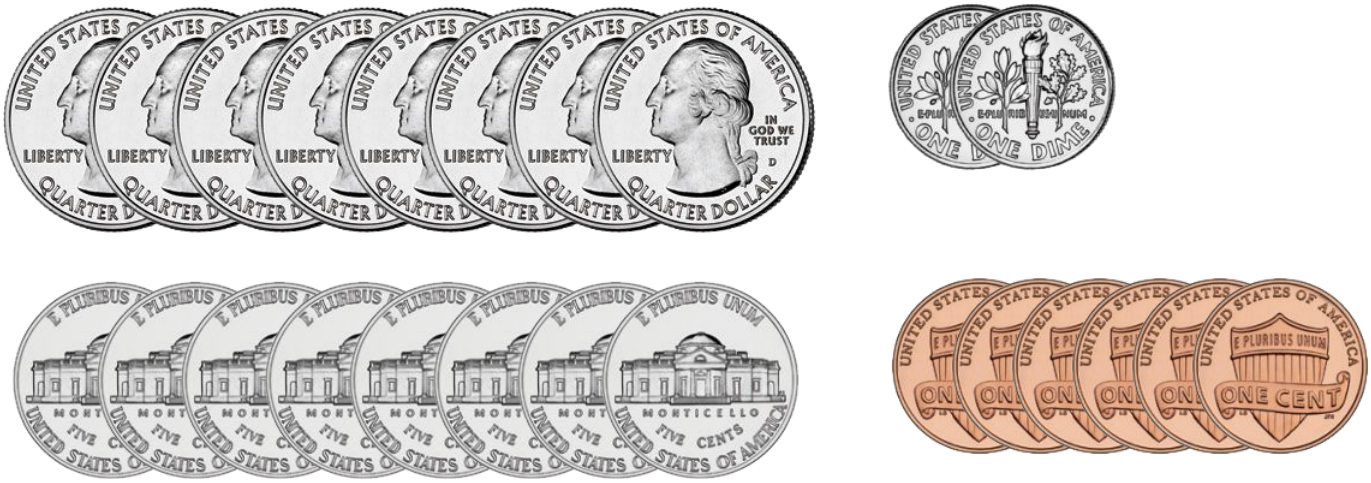

= ?

3.

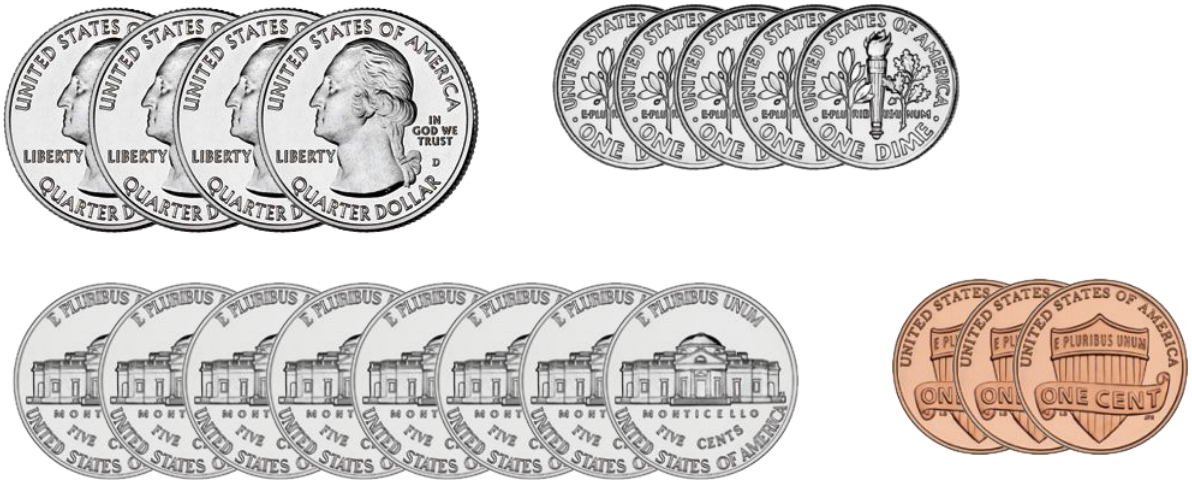

= ?

Images de pièces de monnaie provenantes de la Monnaie des États-Unis

Compte de Pièces de Monnaie (E) Solutions

Quelle est la valeur totale de chaque collection de pièces de monnaie?

1.

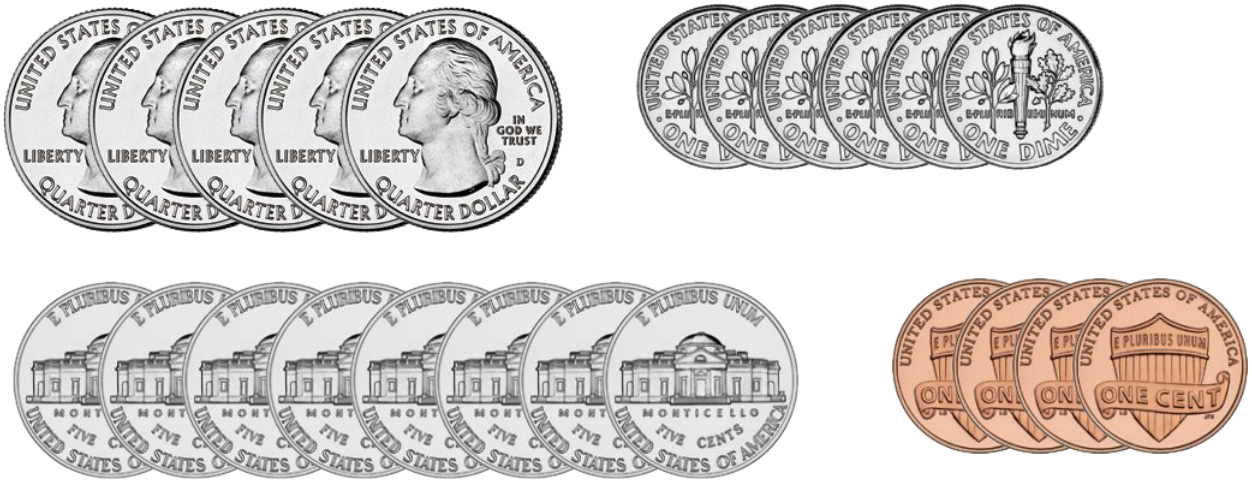

= $2.29

2.

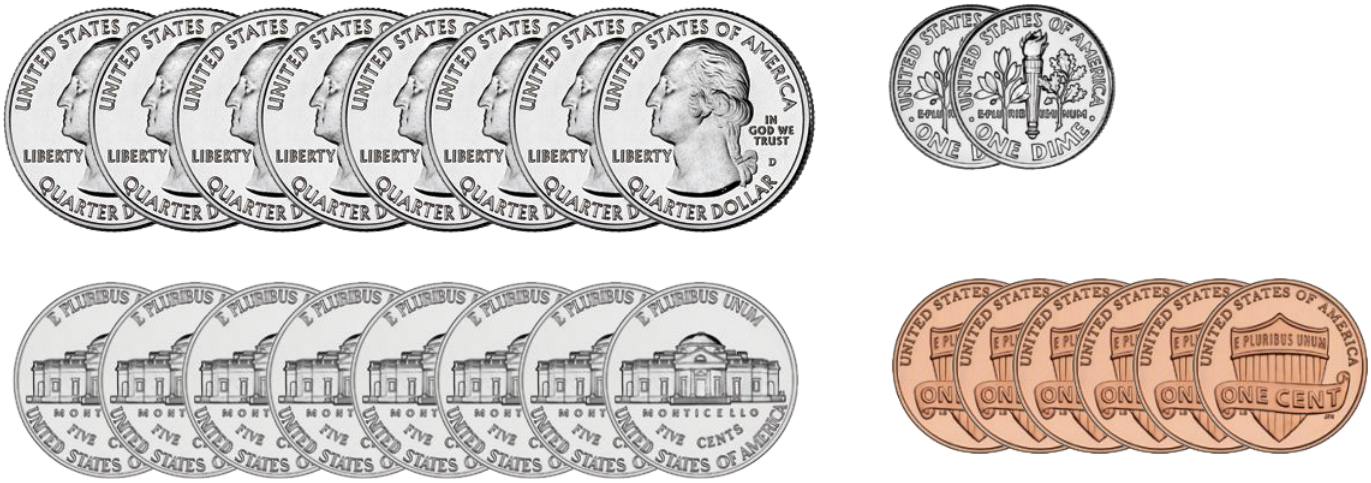

= $2.66

3.

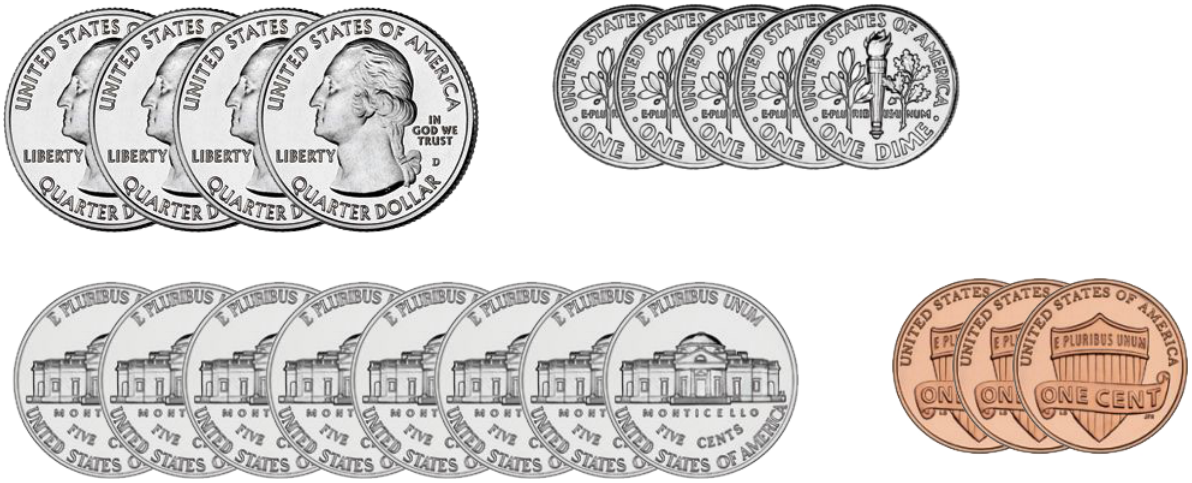

= $1.93

Images de pièces de monnaie provenantes de la Monnaie des États-Unis