Mesure d'Angles (J)

Estimez et ensuite mesurez à l'aide d'un rapporteur la valeur de chaque angle.

1.

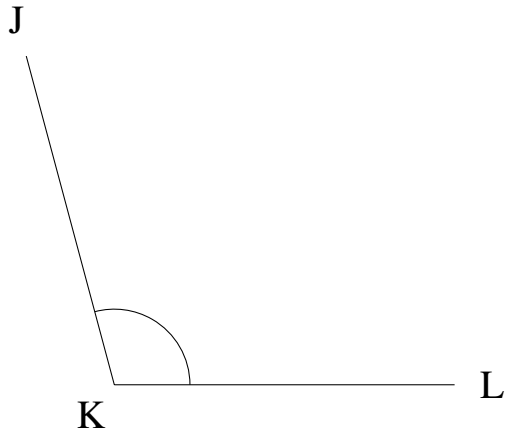

$m\angle JKL =$

2.

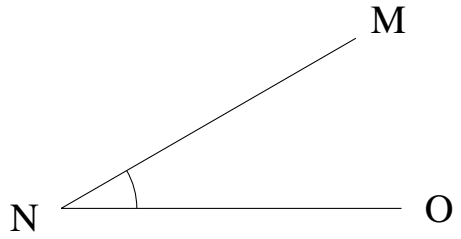

$m\angle MNO =$

3.

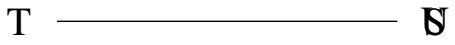

$m\angle STU =$

4.

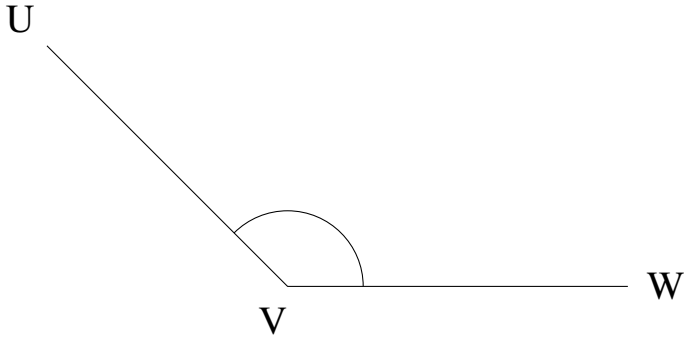

$m\angle UVW =$

5.

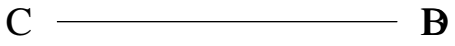

$m\angle BCD =$

6.

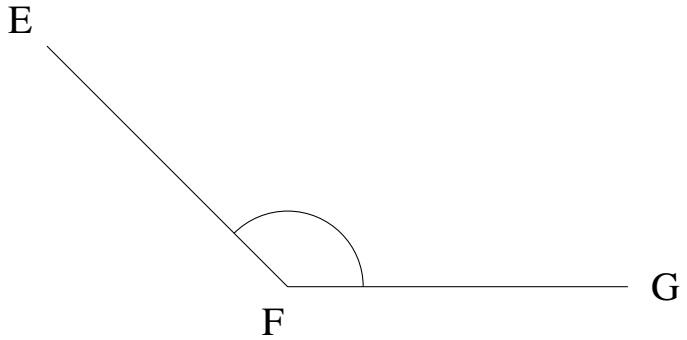

$m\angle EFG =$